The complexity of modern problems often precludes any one person from fully understanding them. Factors contributing to rising obesity levels, for example, include transportation systems and infrastructure, media, convenience foods, changing social norms, human biology and psychological factors. . . . The multidimensional or layered character of complex problems also undermines the principle of meritocracy: the idea that the 'best person' should be hired. There is no best person. When putting together an oncological research team, a biotech company such as Gilead or Genentech would not construct a multiple-choice test and hire the top scorers, or hire people whose resumes score highest according to some performance criteria. Instead, they would seek diversity. They would build a team of people who bring diverse knowledge bases, tools and analytic skills. . . .

Believers in a meritocracy might grant that teams ought to be diverse but then argue that meritocratic principles should apply within each category. Thus the team should consist of the 'best' mathematicians, the 'best' oncologists, and the 'best' biostatisticians from within the pool. That position suffers from a similar flaw. Even with a knowledge domain, no test or criteria applied to individuals will produce the best team. Each of these domains possesses such depth and breadth, that no test can exist. Consider the field of neuroscience. Upwards of 50,000 papers were published last year covering various techniques, domains of enquiry and levels of analysis, ranging from molecules and synapses up through networks of neurons. Given that complexity, any attempt to rank a collection of neuroscientists from best to worst, as if they were competitors in the 50-metre butterfly, must fail. What could be true is that given a specific task and the composition of a particular team, one scientist would be more likely to contribute than another. Optimal hiring depends on context. Optimal teams will be diverse.

Evidence for this claim can be seen in the way that papers and patents that combine diverse ideas tend to rank as high-impact. It can also be found in the structure of the so-called random decision forest, a state-of-the-art machine-learning algorithm. Random forests consist of ensembles of decision trees. If classifying pictures, each tree makes a vote: is that a picture of a fox or a dog? A weighted majority rules. Random forests can serve many ends. They can identify bank fraud and diseases, recommend ceiling fans and predict online dating behaviour. When building a forest, you do not select the best trees as they tend to make similar classifications. You want diversity. Programmers achieve that diversity by training each tree on different data, a technique

Kopykitab

known as bagging. They also boost the forest 'cognitively' by training trees on the hardest cases – those that the current forest gets wrong. This ensures even more diversity and accurate forests.

Yet the fallacy of meritocracy persists. Corporations, non-profits, governments, universities and even preschools test, score and hire the 'best'. This all but guarantees not creating the best team. Ranking people by common criteria produces homogeneity. . . . That's not likely to lead to breakthroughs.

Q 1: Which of the following conditions, if true, would invalidate the passage's main argument?

1. If top-scorers possessed multidisciplinary knowledge that enabled them to look at a problem from several perspectives.
2. If assessment tests were made more extensive and rigorous.
3. If it were proven that teams characterised by diversity end up being conflicted about problems and take a long time to arrive at a solution.
4. If a new machine-learning algorithm were developed that proved to be more effective than the random decision forest.

Q 2: The author critiques meritocracy for all the following reasons EXCEPT that:

1. an ideal team comprises of best individuals from diverse fields of knowledge.
2. modern problems are multifaceted and require varied skill-sets to be solved.
3. criteria designed to assess merit are insufficient to test expertise in any field of knowledge.
4. diversity and context-specificity are important for making major advances in any field.

Q 3: Which of the following conditions would weaken the efficacy of a random decision forest?

1. If a large number of decision trees in the ensemble were trained on data derived from easy cases.
2. If the types of decision trees in each ensemble of the forest were doubled.

Kopykitab

3. If a large number of decision trees in the ensemble were trained on data derived from easy and hard cases.
4. If the types of ensembles of decision trees in the forest were doubled.

Q 4: On the basis of the passage, which of the following teams is likely to be most effective in solving the problem of rising obesity levels?

1. A team comprised of nutritionists, psychologists, urban planners and media personnel, who have each scored a distinction in their respective subject tests.
2. A team comprised of nutritionists, psychologists, urban planners and media personnel, who have each performed well in their respective subject tests.
3. A specialised team of nutritionists from various countries, who are also trained in the machine-learning algorithm of random decision forest.
4. A specialised team of top nutritionists from various countries, who also possess some knowledge of psychology.

Q 5: Which of the following best describes the purpose of the example of neuroscience?

1. Unlike other fields of knowledge, neuroscience is an exceptionally complex field, making a meaningful assessment of neuroscientists impossible.
2. In narrow fields of knowledge, a meaningful assessment of expertise has always been possible.
3. Neuroscience is an advanced field of science because of its connections with other branches of science like oncology and biostatistics.
4. In the modern age, every field of knowledge is so vast that a meaningful assessment of merit is impossible.

Grove snails as a whole are distributed all over Europe, but a specific variety of the snail, with a distinctive white-lipped shell, is found exclusively in Ireland and in the Pyrenees mountains that lie on the border between France and Spain. The researchers sampled a total of 423 snail specimens from 36 sites distributed across Europe, with an emphasis on gathering large numbers

Kopykitab

of the white-lipped variety. When they sequenced genes from the mitochondrial DNA of each of these snails and used algorithms to analyze the genetic diversity between them, they found that. . . a distinct lineage (the snails with the white-lipped shells) was indeed endemic to the two very specific and distant places in question.

Explaining this is tricky. Previously, some had speculated that the strange distributions of creatures such as the white-lipped grove snails could be explained by convergent evolution—in which two populations evolve the same trait by coincidence—but the underlying genetic similarities between the two groups rules that out. Alternately, some scientists had suggested that the white-lipped variety had simply spread over the whole continent, then been wiped out everywhere besides Ireland and the Pyrenees, but the researchers say their sampling and subsequent DNA analysis eliminate that possibility too. “If the snails naturally colonized Ireland, you would expect to find some of the same genetic type in other areas of Europe, especially Britain. We just don’t find them,” Davidson, the lead author, said in a press statement.

Moreover, if they’d gradually spread across the continent, there would be some genetic variation within the white-lipped type, because evolution would introduce variety over the thousands of years it would have taken them to spread from the Pyrenees to Ireland. That variation doesn’t exist, at least in the genes sampled. This means that rather than the organism gradually expanding its range, large populations instead were somehow moved en mass to the other location within the space of a few dozen generations, ensuring a lack of genetic variety.

“There is a very clear pattern, which is difficult to explain except by involving humans,” Davidson said. Humans, after all, colonized Ireland roughly 9,000 years ago, and the oldest fossil evidence of grove snails in Ireland dates to roughly the same era. Additionally, there is archaeological evidence of early sea trade between the ancient peoples of Spain and Ireland via the Atlantic and even evidence that humans routinely ate these types of snails before the advent of agriculture, as their burnt shells have been found in Stone Age trash heaps.

The simplest explanation, then? Boats. These snails may have inadvertently traveled on the floor of the small, coast-hugging skiffs these early humans used for travel, or they may have been intentionally carried to Ireland by the seafarers as a food source. “The highways of the past were rivers and the ocean–as the river that flanks the Pyrenees was an ancient trade route to the

Kopykitab

Atlantic, what we're actually seeing might be the long lasting legacy of snails that hitched a ride…as humans travelled from the South of France to Ireland 8,000 years ago," Davidson said.

Q 6: All of the following evidence supports the passage's explanation of sea travel/trade EXCEPT:

1. archaeological evidence of early sea trade between the ancient peoples of Spain and Ireland via the Atlantic Ocean.
2. the oldest fossil evidence of white-lipped grove snails in Ireland dates back to roughly 9,000 years ago, the time when humans colonised Ireland.
3. absence of genetic variation within the white-lipped grove snails of Ireland and the Pyrenees, whose genes were sampled.
4. the coincidental existence of similar traits in the white-lipped grove snails of Ireland and the Pyrenees because of convergent evolution.

Q 7: In paragraph 4, the evidence that "humans routinely ate these types of snails before the advent of agriculture" can be used to conclude that:

1. 9,000 years ago, during the Stone Age, humans traveled from the South of France to Ireland via the Atlantic Ocean.
2. white-lipped grove snails may have inadvertently traveled from the Pyrenees to Ireland on the floor of the small, coast-hugging skiffs that early seafarers used for travel.
3. the seafarers who traveled from the Pyrenees to Ireland might have carried white-lipped grove snails with them as edibles.
4. rivers and oceans in the Stone Age facilitated trade in white-lipped grove snails.

Q 8: Which one of the following makes the author eliminate convergent evolution as a probable explanation for why white-lipped grove snails are found in Ireland and the Pyrenees?

Kopykitab

1. The absence of genetic similarities between white-lipped grove snails of Ireland and snails from other parts of Europe, especially Britain.
2. The distinct lineage of white-lipped grove snails found specifically in Ireland and the Pyrenees.
3. The absence of genetic variation between white-lipped grove snails of Ireland and the Pyrenees.
4. The coincidental evolution of similar traits (white-lipped shell) in the grove snails of Ireland and the Pyrenees.

Q 9: The passage outlines several hypotheses and evidence related to white-lipped grove snails to arrive at the most convincing explanation for:

1. how the white-lipped variety of grove snails independently evolved in Ireland and the Pyrenees.
2. how the white-lipped variety of grove snails might have migrated from the Pyrenees to Ireland.
3. why the white-lipped variety of grove snails are found only in Ireland and the Pyrenees.
4. why the white-lipped variety of grove snails were wiped out everywhere except in Ireland and the Pyrenees.

More and more companies, government agencies, educational institutions and philanthropic organisations are today in the grip of a new phenomenon: 'metric fixation'. The key components of metric fixation are the belief that it is possible – and desirable – to replace professional judgment (acquired through personal experience and talent) with numerical indicators of comparative performance based upon standardised data (metrics); and that the best way to motivate people within these organisations is by attaching rewards and penalties to their measured performance.

The rewards can be monetary, in the form of pay for performance, say, or reputational, in the form of college rankings, hospital ratings, surgical report cards and so on. But the most dramatic negative effect of metric fixation is its propensity to incentivise gaming: that is, encouraging professionals to maximise the metrics in ways that are at odds with the larger purpose of the

Kopykitab

organisation. If the rate of major crimes in a district becomes the metric according to which police officers are promoted, then some officers will respond by simply not recording crimes or downgrading them from major offences to misdemeanours. Or take the case of surgeons. When the metrics of success and failure are made public – affecting their reputation and income – some surgeons will improve their metric scores by refusing to operate on patients with more complex problems, whose surgical outcomes are more likely to be negative. Who suffers? The patients who don't get operated upon.

When reward is tied to measured performance, metric fixation invites just this sort of gaming. But metric fixation also leads to a variety of more subtle unintended negative consequences. These include goal displacement, which comes in many varieties: when performance is judged by a few measures, and the stakes are high (keeping one's job, getting a pay rise or raising the stock price at the time that stock options are vested), people focus on satisfying those measures – often at the expense of other, more important organisational goals that are not measured. The best-known example is 'teaching to the test', a widespread phenomenon that has distorted primary and secondary education in the United States since the adoption of the No Child Left Behind Act of 2001.

Short-termism is another negative. Measured performance encourages what the US sociologist Robert K Merton in 1936 called 'the imperious immediacy of interests … where the actor's paramount concern with the foreseen immediate consequences excludes consideration of further or other consequences'. In short, advancing short-term goals at the expense of long-range considerations. This problem is endemic to publicly traded corporations that sacrifice long-term research and development, and the development of their staff, to the perceived imperatives of the quarterly report.

To the debit side of the ledger must also be added the transactional costs of metrics: the expenditure of employee time by those tasked with compiling and processing the metrics in the first place – not to mention the time required to actually read them. . . .

Q 10: What main point does the author want to convey through the examples of the police officer and the surgeon?

Kopykitab

1. Some professionals are likely to be significantly influenced by the design of performance measurement systems.
2. Metrics-linked rewards may encourage unethical behaviour among some professionals.
3. The actions of police officers and surgeons have a significantly impact on society.
4. Critical public roles should not be evaluated on metrics-based performance measures.

Q 11: Which of the following is NOT a consequence of the 'metric fixation' phenomenon mentioned in the passage?

1. Improving cooperation among employees leading to increased organisational effectiveness in the long run.
2. Short-term orientation induced by frequent measurement of performance.
3. Finding a way to show better results without actually improving performance.
4. Deviating from organisationally important objectives to measurable yet less important objectives.

Q 12: Of the following, which would have added the least depth to the author's argument?

1. An analysis of the reasons why metrics fixation is becoming popular despite its drawbacks.
2. More real-life illustrations of the consequences of employees and professionals gaming metrics-based performance measurement systems.
3. A comparative case study of metrics- and non-metrics-based evaluation, and its impact on the main goals of an organisation.
4. Assessment of the pros and cons of a professional judgment-based evaluation system.

Q 13: All of the following can be a possible feature of the No Child Left Behind Act of 2001, EXCEPT:

1. standardised test scores can be critical in determining a student's educational future.

Kopykitab

2. the focus is more on test-taking skills than on higher order thinking and problem-solving.
3. school funding and sanctions are tied to yearly improvement shown on tests.
4. assessment is dependent on the teacher's subjective evaluation of students' class participation.

Q 14: What is the main idea that the author is trying to highlight in the passage?

1. All kinds of organisations are now relying on metrics to measure performance and to give rewards and punishments.
2. Long-term organisational goals should not be ignored for short-term measures of organisational success.
3. Performance measurement needs to be precise and cost-effective to be useful for evaluating organisational performance.
4. Evaluating performance by using measurable performance metrics may misguide organisational goal achievement.

NOT everything looks lovelier the longer and closer its inspection. But Saturn does. It is gorgeous through Earthly telescopes. However, the 13 years of close observation provided by Cassini, an American spacecraft, showed the planet, its moons and its remarkable rings off better and better, revealing finer structures, striking novelties and greater drama. . . .

By and large the big things in the solar system—planets and moons—are thought of as having been around since the beginning. The suggestion that rings and moons are new is, though, made even more interesting by the fact that one of those moons, Enceladus, is widely considered the most promising site in the solar system on which to look for alien life. If Enceladus is both young and bears life, that life must have come into being quickly. This is also believed to have been the case on Earth. Were it true on Enceladus, that would encourage the idea that life evolves easily when conditions are right.

One reason for thinking Saturn's rings are young is that they are bright. The solar system is suffused with comet dust, and comet dust is dark. Leaving Saturn's ring system (which Cassini has shown to be more than 90% water ice) out in such a mist is like leaving laundry hanging on a

line downwind from a smokestack: it will get dirty. The lighter the rings are, the faster this will happen, for the less mass they contain, the less celestial pollution they can absorb before they start to discolour. . . . Jeff Cuzzi, a scientist at America's space agency, NASA, who helped run Cassini, told the Lunar and Planetary Science Conference in Houston that combining the mass estimates with Cassini's measurements of the density of comet-dust near Saturn suggests the rings are no older than the first dinosaurs, nor younger than the last of them—that is, they are somewhere between 200m and 70m years old.

That timing fits well with a theory put forward in 2016, by Matija Cuk of the SETI Institute, in California and his colleagues. They suggest that at around the same time as the rings came into being an old set of moons orbiting Saturn destroyed themselves, and from their remains emerged not only the rings but also the planet's current suite of inner moons—Rhea, Dione, Tethys, Enceladus and Mimas. . . .

Dr Cuk and his colleagues used computer simulations of Saturn's moons' orbits as a sort of time machine. Looking at the rate at which tidal friction is causing these orbits to lengthen they extrapolated backwards to find out what those orbits would have looked like in the past. They discovered that about 100m years ago the orbits of two of them, Tethys and Dione, would have interacted in a way that left the planes in which they orbit markedly tilted. But their orbits are untilted. The obvious, if unsettling, conclusion was that this interaction never happened—and thus that at the time when it should have happened, Dione and Tethys were simply not there. They must have come into being later. . . .

Q 15: Data provided by Cassini challenged the assumption that:

1. Saturn's ring system is composed mostly of water ice.
2. there was life on earth when Saturn's rings were being formed.
3. new celestial bodies can form from the destruction of old celestial bodies.
4. all big things in the solar system have been around since the beginning.

Q 16: The main objective of the passage is to:

Kopykitab

1. establish that Saturn's rings and inner moons have been around since the beginning of time.
2. demonstrate how the orbital patterns of Saturn's rings and moons change over time.
3. highlight the beauty, finer structures and celestial drama of Saturn's rings and moons.
4. provide evidence that Saturn's rings and moons are recent creations.

Q 17: Based on information provided in the passage, we can infer that, in addition to water ice, Saturn's rings might also have small amounts of:

1. methane and rock particles.
2. helium and methane.
3. helium and comet dust.
4. rock particles and comet dust.

Q 18: The phrase "leaving laundry hanging on a line downwind from a smokestack" is used to explain how the ringed planet's:

1. atmosphere absorbs comet dust.
2. rings discolour and darken over time.
3. rings lose mass over time.
4. moons create a gap between the rings.

Q 19: Based on information provided in the passage, we can conclude all of the following EXCEPT:

1. Saturn's lighter rings discolour faster than rings with greater mass.
2. Saturn's rings were created from the remains of older moons.
3. none of Saturn's moons ever had suitable conditions for life to evolve.
4. Thethys and Dione are less than 100 million years old.

Kopykitab

Will a day come when India's poor can access government services as easily as drawing cash from an ATM? . . . [N]o country in the world has made accessing education or health or policing or dispute resolution as easy as an ATM, because the nature of these activities requires individuals to use their discretion in a positive way. Technology can certainly facilitate this in a variety of ways if it is seen as one part of an overall approach, but the evidence so far in education, for instance, is that just adding computers alone doesn't make education any better. . . .

The dangerous illusion of technology is that it can create stronger, top down accountability of service providers in implementation-intensive services within existing public sector organisations. One notion is that electronic management information systems (EMIS) keep better track of inputs and those aspects of personnel that are 'EMIS visible' can lead to better services. A recent study examined attempts to increase attendance of Auxiliary Nurse Midwife (ANMs) at clinics in Rajasthan, which involved high-tech time clocks to monitor attendance. The study's title says it all: Band-Aids on a Corpse . . . e-governance can be just as bad as any other governance when the real issue is people and their motivation.

For services to improve, the people providing the services have to want to do a better job with the skills they have. A study of medical care in Delhi found that even though providers, in the public sector had much better skills than private sector providers their provision of care in actual practice was much worse.

In implementation-intensive services the key to success is face-to-face interactions between a teacher, a nurse, a policeman, an extension agent and a citizen. This relationship is about power. Amartya Sen's . . . report on education in West Bengal had a supremely telling anecdote in which the villagers forced the teacher to attend school, but then, when the parents went off to work, the teacher did not teach, but forced the children to massage his feet. . . . As long as the system empowers providers over citizens, technology is irrelevant.

The answer to successfully providing basic services is to create systems that provide both autonomy and accountability. In basic education for instance, the answer to poor teaching is not controlling teachers more . . . The key . . . is to hire teachers who want to teach and let them teach, expressing their professionalism and vocation as a teacher through autonomy in the

Kopykitab

classroom. This autonomy has to be matched with accountability for results—not just narrowly measured through test scores, but broadly for the quality of the education they provide.

A recent study in Uttar Pradesh showed that if, somehow, all civil service teachers could be replaced with contract teachers, the state could save a billion dollars a year in revenue and double student learning. Just the additional autonomy and accountability of contracts through local groups—even without complementary system changes in information and empowerment—led to that much improvement. The first step to being part of the solution is to create performance information accessible to those outside of the government. . . .

Q 20: The main purpose of the passage is to:

1. argue that some types of services can be improved by providing independence and requiring accountability.
2. find a solution to the problem of poor service delivery in education by examining different strategies.
3. analyse the shortcomings of government-appointed nurses and their management through technology.
4. critique the government's involvement in educational activities and other implementation-intensive services.

Q 21: In the context of the passage, we can infer that the title "Band Aids on a Corpse" (in paragraph 2) suggests that:

1. the nurses who attended the clinics were too poorly trained to provide appropriate medical care.
2. the electronic monitoring system was a superficial solution to a serious problem.
3. the clinics were better funded, but performance monitoring did not result in any improvement.
4. the nurses attended the clinics, but the clinics were ill-equipped.

Kopykitab

Q 22: The author questions the use of monitoring systems in services that involve face-to-face interaction between service providers and clients because such systems:

1. are ineffective because they are managed by the government.
2. are not as effective in the public sector as they are in the private sector.
3. do not improve services that need committed service providers.
4. improve the skills but do not increase the motivation of service providers.

Q 23: According to the author, service delivery in Indian education can be improved in all of the following ways EXCEPT through:

1. use of technology.
2. access to information on the quality of teaching.
3. recruitment of motivated teachers.
4. elimination of government involvement.

Q 24: Which of the following, IF TRUE, would undermine the passage's main argument?

1. Empowerment of service providers leads to increased complacency and rigged performance results.
2. If absolute instead of moderate technological surveillance is exercised over the performance of service providers.
3. If it were proven that service providers in the private sector have better skills than those in the public sector.
4. If it were proven that increase in autonomy of service providers leads to an exponential increase in their work ethic and sense of responsibility.

Q 25: Five sentences related to a topic are given below. Four of them can be put together to form a meaningful and coherent short paragraph. Identify the odd one out.

Kopykitab

1. Much has been recently discovered about the development of songs in birds.
2. Some species are restricted to a single song learned by all individuals, others have a range of songs.
3. The most important auditory stimuli for the birds are the sounds of other birds.
4. For all bird species there is a prescribed path to development of the final song,
5. A bird begins with the subsong, passes through plastic song, until it achieves the species song.

Q 26: The four sentences (labelled 1, 2, 3, and 4) given in this question, when properly sequenced, form a coherent paragraph. Decide on the proper order for the sentences and key in this sequence of four numbers as your answer.

1. It was his taxpayers who had to shell out as much as $1.6bn over 10 years to employees of failed companies.
2. Companies in many countries routinely engage in such activities which means that the employees are left with unpaid entitlements
3. Deliberate and systematic liquidation of a company to avoid liabilities and then restarting the business is called phoenixing.
4. The Australian Minister for Revenue and Services discovered in an audit that phoenixing had cost the Australian economy between 2.9bnand2.9bnand5.1bn last year.
5.

Q 27: The passage given below is followed by four summaries. Choose the option that best captures the author's position.

The early optimism about sport's deterrent effects on delinquency was premature as researchers failed to find any consistent relationships between sports participation and deviance. As the initial studies were based upon cross-sectional data and the effects captured were short-term, it was problematic to test and verify the temporal sequencing of events suggested by the deterrence theory. The correlation between sport and delinquency could not be disentangled from class and cultural variables known. Choosing individuals to play sports in the first place was problematic, which became more acute in the subsequent decades as researchers began to document just how closely sports participation was linked to social class indicators.

Kopykitab

1. Sports participation is linked to class and cultural variables such as education, income, and social capital.
2. Contradicting the previous optimism, latter researchers have proved that there is no consistent relationship between sports participation and deviance.
3. Statistical and empirical weaknesses stand in the way of inferring any relationship between sports participation and deviance.
4. There is a direct relationship between sport participation and delinquency but it needs more empirical evidence.
5.

Q 28: The four sentences (labelled 1,2,3,4) given in this question, when properly sequenced, form a coherent paragraph. Each sentence is labelled with a number. Decide on the proper sequence of order of the sentences and key in this sequence of four numbers as your answer:

1. They would rather do virtuous side projects assiduously as long as these would not compel them into doing their day jobs more honourably or reduce the profit margins.
2. They would fund a million of the buzzwordy programs rather than fundamentally question the rules of their game or alter their own behavior to reduce the harm of the existing distorted, inefficient and unfair rules.
3. Like the dieter who would rather do anything to lose weight than actually eat less, the business elite would save the world through social-impact-investing and philanthro-capitalism.
4. Doing the right thing — and moving away from their win-win mentality — would involve real sacrifice; instead, it's easier to focus on their pet projects and initiatives.
5.

Q 29: Five sentences related to a topic are given below. Four of them can be put together to form a meaningful and coherent short paragraph. Identify the odd one out.

1. As India looks to increase the number of cities, our urban planning must factor in potential natural disasters and work out contingencies in advance.

Kopykitab

2. Authorities must revise data and upgrade infrastructure and mitigation plans even if their local area hasn't been visited by a natural calamity yet.
3. Extreme temperatures, droughts, and forest fires have more than doubled since 1980.
4. There is no denying the fact that our baseline normal weather is changing.
5. It is no longer a question of whether we will be hit by nature's fury but rather when.

Q 30: The four sentences (labelled 1, 2, 3, and 4) given in this question, when properly sequenced, form a coherent paragraph. Decide on the proper order for the sentences and key in this sequence of four numbers as your answer.

1. Self-management is thus defined as the 'individual's ability to manage the symptoms, treatment, physical and psychosocial consequences and lifestyle changes inherent in living with a chronic condition'.
2. Most people with progressive diseases like dementia prefer to have control over their own lives and health-care for as long as possible.
3. Having control means, among other things, that patients themselves perform self-management activities.
4. Supporting people in decisions and actions that promote self-management is called self-management support requiring a cooperative relationship between the patient, the family, and the professionals.
5.

Q 31: The passage given below is followed by four summaries. Choose the option that best captures the author's position:

A Japanese government panel announced that it recommends regulating only genetically modified organisms that have had foreign genes permanently introduced into their genomes and not those whose endogenous genes have been edited. The only stipulation is that researchers and businesses will have to register their modifications to plants or animals with the government, with the exception of microbes cultured in contained environments. Reactions to the decision are mixed. While lauding the potential benefits of genome editing, an editorial opposes across-the-board permission. Unforeseen risks in gene editing cannot be ruled out. All genetically modified products must go through the same safety and labeling processes regardless of method.

Kopykitab

1. A government panel in Japan says transgenic modification and genome editing are not the same.
2. Excepting microbes cultured in contained environments from the regulations of genome editing is premature.
3. Exempting from regulations the editing of endogenous genes is not desirable as this procedure might be risk-prone.
4. Creating categories within genetically modified products in terms of transgenic modification and genome editing advances science but defies laws.
5.

Q 32: The four sentences (labelled 1,2,3,4) given in this question, when properly sequenced, form a coherent paragraph. Each sentence is labelled with a number. Decide on the proper sequence of order of the sentences and key in this sequence of four numbers as your answer:

1. In the era of smart world, however, 'Universal Basic Income' is an ineffective instrument which cannot address the potential breakdown of the social contract when large swathes of the population would effectively be unemployed.
2. In the era of industrial revolution, the abolition of child labour, poor laws and the growth of trade unions helped families cope with the pressures of mechanised work.
3. Growing inequality could be matched by a creeping authoritarianism that is bolstered by technology that is increasingly able to peer into the deepest vestiges of our lives.
4. New institutions emerge which recognise ways in which workers could contribute to and benefit by economic growth when, rather than if, their jobs are automated.
5.

Q 33: Five sentences related to a topic are given below. Four of them can be put together to form a meaningful and coherent short paragraph. Identify the odd one out. Choose its number as your answer and key the number in:

1. Our smartphones can now track our diets, our biological cycles, even our digestive systems and sleep-patterns.

Kopykitab

2. Researchers have even coined a new term, “orthosomnia”, to describe the insomnia brought on by paying too much attention to smartphones and sleep-tracking apps.
3. Sleep, nature’s soft nurse, is a blissful, untroubled state all too easily disturbed by earthly worries or a guilty conscience.
4. The existence of a market for such apps is unsurprising: shift work, a long-hours culture and blue light from screens have conspired to rob many of us of sufficient rest.
5. A new threat to a good night’s rest has emerged – smart-phones, with sleep-tracking apps.

Q 34: The passage given below is followed by four summaries. Choose the option that best captures the author’s position.

Should the moral obligation to rescue and aid persons in grave peril, felt by a few, be enforced by the criminal law? Should we follow the lead of a number of European countries and enact bad Samaritan laws? Proponents of bad Samaritan laws must overcome at least three different sorts of obstacles. First, they must show the laws are morally legitimate in principle, that is, that the duty to aid others is a proper candidate for legal enforcement. Second, they must show that this duty to aid can be defined in a way that can be fairly enforced by the courts. Third, they must show that the benefits of the laws are worth their problems, risks and costs.

1. A number of European countries that have successfully enacted bad Samaritan laws may serve as model statutes.
2. Everyone agrees that people ought to aid others, the only debate is whether to have a law on it.
3. If bad Samaritan laws are found to be legally sound and enforceable they must be enacted.
4. Bad Samaritan laws may be desirable but they need to be tested for legal soundness.

Kopykitab

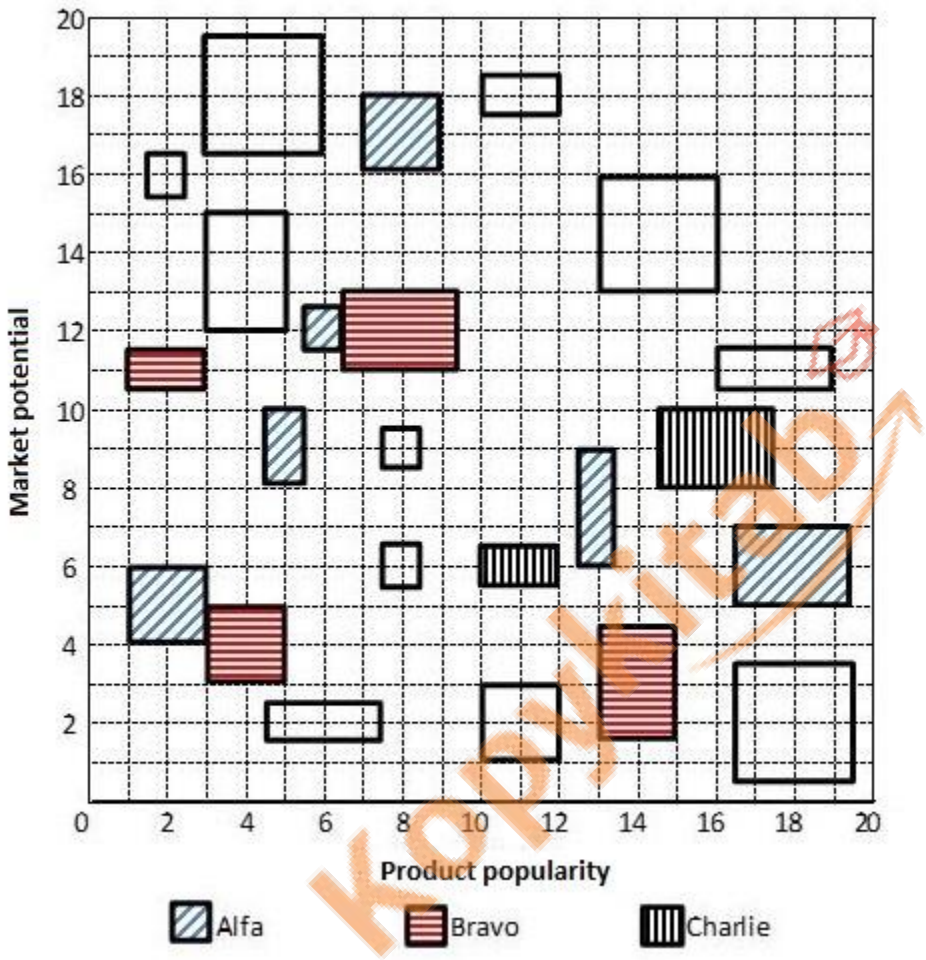

Each of the 23 boxes in the picture below represents a product manufactured by one of the following three companies: Alfa, Bravo and Charlie. The area of a box is proportional to the revenue from the corresponding product, while its centre represents the Product popularity and Market potential scores of the product (out of 20). The shadings of some of the boxes have got erased.

The companies classified their products into four categories based on a combination of scores (out of 20) on the two parameters – Product popularity and Market potential as given below:

	Promising	Blockbuster	Doubtful	No-hope
Product popularity score	>10	>10	≤10	≤10
Market potential score	>10	≤10	>10	≤10

The following facts are known:

1. Alfa and Bravo had the same number of products in the Blockbuster category.

2. Charlie had more products than Bravo but fewer products than Alfa in the No-hope category.

3. Each company had an equal number of products in the Promising category.

4. Charlie did not have any product in the Doubtful category, while Alfa had one product more than Bravo in this category.

5. Bravo had a higher revenue than Alfa from products in the Doubtful category.

6. Charlie had a higher revenue than Bravo from products in the Blockbuster category.

7. Bravo and Charlie had the same revenue from products in the No-hope category.

8. Alfa and Charlie had the same total revenue considering all products.

Q 35: Considering all companies' products, which product category had the highest revenue?

1. Doubtful
2. Promising
3. No-hope
4. Blockbuster

Q 36: Which of the following is the correct sequence of numbers of products Bravo had in No-hope, Doubtful, Promising and Blockbuster categories respectively?

1. 1,3,1,3
2. 1,3,1,2
3. 2,3,1,2
4. 3,3,1,2

Q 37: Which of the following statements is NOT correct?

Kopykitab

1. Bravo's revenue from Blockbuster products was greater than Alfa's revenue from Doubtful products
2. The total revenue from No-hope products was less than the total revenue from Doubtful products
3. Bravo and Charlie had the same revenues from No-hope products
4. Alfa's revenue from Blockbuster products was the same as Charlie's revenue from Promising products

Q 38: If the smallest box on the grid is equivalent to revenue of Rs.1 crore, then what approximately was the total revenue of Bravo in Rs. crore?

1. 40
2. 24
3. 30
4. 34

There are only four brands of entry level smartphones called Azra, Bysi, Cxqi, and Dipq in a country.

Details about their market share, unit selling price, and profitability (defined as the profit as a percentage of the revenue) for the year 2016 are given in the table below:

Brand	Market Share (%)	Unit Selling Price (Rs.)	Profitability (%)
Azra	40	15,000	10
Bysi	25	20,000	30
Cxqi	15	30,000	40
Dipq	20	25,000	30

In 2017, sales volume of entry level smartphones grew by 40% as compared to that in 2016. Cxqi offered a 40% discount on its unit selling price in 2017, which resulted in a 15% increase in its market share. Each of the other three brands lost 5% market share. However, the profitability of Cxqi came down to half of its value in 2016. The unit selling prices of the other three brands and their profitability values remained the same in 2017 as they were in 2016.

Q 39: The brand that had the highest revenue in 2016 is:

1. Dipq
2. Bysi
3. Cxqi
4. Azra

Q 40: The brand that had the highest profit in 2016 is:

1. Azra
2. Bysi
3. Cxqi
4. Dipq

Q 41: The brand that had the highest profit in 2017 is:

1. Dipq
2. Bysi
3. Cxqi
4. Azra

Kopykitab

Q 42: The complete list of brands whose profits went up in 2017 from 2016 is:

1. Azra, Bysi, Cxqi
2. Bysi, Cxqi, Dipq
3. Cxqi, Azra, Dipq
4. Azra, Bysi, Dipq

Seven candidates, Akil, Balaram, Chitra, Divya, Erina, Fatima, and Ganeshan, were invited to interview for a position. Candidates were required to reach the venue before 8 am. Immediately

upon arrival, they were sent to one of three interview rooms: 101, 102, and 103. The following venue log shows the arrival times for these candidates. Some of the names have not been recorded in the log and have been marked as '?'.

Time	7:10 am	7:15 am	7:25 am	7:30 am	7:40 am	7:45 am
Person	Akil, ?	?	?	Chitra	Fatima	?

Additionally here are some statements from the candidates:

Balaram: I was the third person to enter Room 101.

Chitra: I was the last person to enter the room I was allotted to.

Erina: I was the only person in the room I was allotted to.

Fatima: Three people including Akil were already in the room that I was allotted to when I entered it.

Ganeshan: I was one among the two candidates allotted to Room 102.

Q 43: What best can be said about the room to which Divya was allotted?

1. Definitely Room 102
2. Definitely Room 103
3. Definitely Room 101
4. Either Room 101 or Room 102

Q 44: Who else was in Room 102 when Ganeshan entered?

1. No one
2. Divya
3. Chitra
4. Akil

Kopykitab

Q 45: When did Erina reach the venue?

1. 7:25 am
2. 7:45 am
3. 7:10 am
4. 7:15 am

Q 46: If Ganeshan entered the venue before Divya, when did Balaram enter the venue?

1. 7:45 am
2. 7:25 am
3. 7:15 am
4. 7:10 am

The base exchange rate of a currency X with respect to a currency Y is the number of units of currency Y which is equivalent in value to one unit of currency X. Currency exchange outlets buy currency at buying exchange rates that are lower than base exchange rates, and sell currency at selling exchange rates that are higher than base exchange rates.

A currency exchange outlet uses the local currency L to buy and sell three international currencies A, B, and C, but does not exchange one international currency directly with another. The base exchange rates of A, B and C with respect to L are in the ratio 100:120:1. The buying exchange rates of each of A, B, and C with respect to L are 5% below the corresponding base exchange rates, and their selling exchange rates are 10% above their corresponding base exchange rates.

The following facts are known about the outlet on a particular day:

1. The amount of L used by the outlet to buy C equals the amount of L it received by selling C.

2. The amounts of L used by the outlet to buy A and B are in the ratio 5:3.

3. The amounts of L the outlet received from the sales of A and B are in the ratio 5:9.

Kopykitab

4. The outlet received 88000 units of L by selling A during the day.

5. The outlet started the day with some amount of L, 2500 units of A, 4800 units of B, and 48000 units of C.

6. The outlet ended the day with some amount of L, 3300 units of A, 4800 units of B, and 51000 units of C.

Q 47: How many units of currency A did the outlet buy on that day?

Q 48: How many units of currency C did the outlet sell on that day?

1. 19000
2. 3000
3. 6000
4. 22000

Q 49: What was the base exchange rate of currency B with respect to currency L on that day?

Q 50: What was the buying exchange rate of currency C with respect to currency L on that day?

1. 0.95
2. 1.10
3. 1.90
4. 2.20

Fun Sports (FS) provides training in three sports – Gilli-danda (G), Kho-Kho (K), and Ludo (L). Currently it has an enrollment of 39 students each of whom is enrolled in at least one of the three sports. The following details are known:

1. The number of students enrolled only in L is double the number of students enrolled in all the three sports.

2. There are a total of 17 students enrolled in G.

Kopykitab

3. The number of students enrolled only in G is one less than the number of students enrolled only in L.

4. The number of students enrolled only in K is equal to the number of students who are enrolled in both K and L.

5. The maximum student enrollment is in L.

6. Ten students enrolled in G are also enrolled in at least one more sport.

Q 51: What is the minimum number of students enrolled in both G and L but not in K?

Q 52: If the numbers of students enrolled in K and L are in the ratio 19:22, then what is the number of students enrolled in L?

1. 18
2. 19
3. 17
4. 22

Q 53: Due to academic pressure, students who were enrolled in all three sports were asked to withdraw from one of the three sports. After the withdrawal, the number of students enrolled in G was six less than the number of students enrolled in L, while the number of students enrolled in K went down by one. After the withdrawal, how many students were enrolled in both G and K?

Q 54: Due to academic pressure, students who were enrolled in all three sports were asked to withdraw from one of the three sports. After the withdrawal, the number of students enrolled in G was six less than the number of students enrolled in L, while the number of students enrolled in K went down by one. After the withdrawal, how many students were enrolled in both G and L?

1. 6

Kopykitab

2. 7
3. 5
4. 8

An agency entrusted to accredit colleges looks at four parameters: faculty quality (F), reputation (R), placement quality (P), and infrastructure (I). The four parameters are used to arrive at an overall score, which the agency uses to give an accreditation to the colleges. In each parameter, there are five possible letter grades given, each carrying certain points: A (50 points), B (40 points), C (30 points), D (20 points), and F (0 points). The overall score for a college is the weighted sum of the points scored in the four parameters. The weights of the parameters are 0.1, 0.2, 0.3 and 0.4 in some order, but the order is not disclosed. Accreditation is awarded based on the following scheme:

Range	Accreditation
Overall score ≥ 45	AAA
$35 \leq$ Overall score < 45	BAA
$25 \leq$ Overall score < 35	BBA
$15 \leq$ Overall score < 25	BBB
Overall score < 15	Junk

Eight colleges apply for accreditation, and receive the following grades in the four parameters (F, R, P, and I):

	F	R	P	I
A-one	A	A	A	B
Best Ed	B	C	D	D
Cosmopolitan	B	D	D	C
Dominance	D	D	B	C
Education Aid	A	A	B	A

Kopykitab

Fancy	A	A	B	B
Global	C	F	D	D
High Q	C	D	D	B

It is further known that in terms of overall scores:

1. High Q is better than Best Ed;

2. Best Ed is better than Cosmopolitan; and

3. Education Aid is better than A-one.

Q 55: What is the weight of the faculty quality parameter?

1. 0.3
2. 0.2
3. 0.4
4. 0.1

Q 56: How many colleges receive the accreditation of AAA?

Q 57: What is the highest overall score among the eight colleges?

Q 58: How many colleges have overall scores between 31 and 40, both inclusive?

1. 1
2. 3
3. 0
4. 2

According to a coding scheme the sentence

Peacock is designated as the national bird of India

Kopykitab

is coded as

5688999 35 1135556678 56 458 13666689 1334 79 13366

This coding scheme has the following rules:

1. The scheme is case-insensitive (does not distinguish between upper case and lower case letters).

2. Each letter has a unique code which is a single digit from among 1,2,3, …, 9.

3. The digit 9 codes two letters, and every other digit codes three letters.

4. The code for a word is constructed by arranging the digits corresponding to its letters in a non-decreasing sequence.

Answer these questions on the basis of this information.

Q 59: What best can be concluded about the code for the letter L?

1. 1
2. 1 or 8
3. 6
4. 8

Q 60: What best can be concluded about the code for the letter B?

1. 1 or 3 or 4
2. 3
3. 1
4. 3 or 4

Q 61: For how many digits can the complete list of letters associated with that digit be identified?

Kopykitab

1. 3
2. 0
3. 1
4. 2

Q 62: Which set of letters CANNOT be coded with the same digit?

1. S,U,V
2. I,B,M
3. X,Y,Z
4. S,E,Z

Each visitor to an amusement park needs to buy a ticket. Tickets can be Platinum, Gold, or Economy. Visitors are classified as Old, Middle-aged, or Young. The following facts are known about visitors and ticket sales on a particular day:

1. 140 tickets were sold.

2. The number of Middle-aged visitors was twice the number of Old visitors, while the number of Young visitors was twice the number of Middle-aged visitors.

3. Young visitors bought 38 of the 55 Economy tickets that were sold, and they bought half the total number of Platinum tickets that were sold.

4. The number of Gold tickets bought by Old visitors was equal to the number of Economy tickets bought by Old visitors.

Q 63: If the number of Old visitors buying Platinum tickets was equal to the number of Middle-aged visitors buying Platinum tickets, then which among the following could be the total number of Platinum tickets sold?

1. 34
2. 38
3. 32

Kopykitab

4. 36

Q 64: If the number of Old visitors buying Platinum tickets was equal to the number of Middle-aged visitors buying Economy tickets, then the number of Old visitors buying Gold tickets was

Q 65: If the number of Old visitors buying Gold tickets was strictly greater than the number of Young visitors buying Gold tickets, then the number of Middle-aged visitors buying Gold tickets was

Q 66: Which of the following statements MUST be FALSE?

1. The numbers of Old and Middle-aged visitors buying Economy tickets were equal
2. The numbers of Old and Middle-aged visitors buying Platinum tickets were equal
3. The numbers of Middle-aged and Young visitors buying Gold tickets were equal
4. The numbers of Gold and Platinum tickets bought by Young visitors were equal

Kopykitab

Q 67: The value of the sum 7 x 11 + 11 x 15 + 15 x 19 + ...+ 95 x 99 is

1. 80707
2. 80773
3. 80730
4. 80751

Q 68: How many two-digit numbers, with a non-zero digit in the units place, are there which are more than thrice the number formed by interchanging the positions of its digits?

1. 5
2. 6
3. 8
4. 7

Q 69: The smallest integer n such that $n^3 - 11n^2 + 32n - 28 > 0$ is

Q 70: Gopal borrows Rs. X from Ankit at 8% annual interest. He then adds Rs. Y of his own money and lends Rs. X+Y to Ishan at 10% annual interest. At the end of the year, after returning Ankit's dues, the net interest retained by Gopal is the same as that accrued to Ankit. On the other hand, had Gopal lent Rs. X+2Y to Ishan at 10%, then the net interest retained by him would have increased by Rs. 150. If all interests are compounded annually, then find the value of X + Y.

Q 71: On a long stretch of east-west road, A and B are two points such that B is 350 km west of A. One car starts from A and another from B at the same time. If they move towards each other, then they meet after 1 hour. If they both move towards east, then they meet in 7 hrs. The difference between their speeds, in km per hour, is

Q 72: On a triangle ABC, a circle with diameter BC is drawn, intersecting AB and AC at points P and Q, respectively. If the lengths of AB, AC, and CP are 30 cm, 25 cm, and 20 cm respectively, then the length of BQ, in cm, is

Q 73: A chord of length 5 cm subtends an angle of 60° at the centre of a circle. The length, in cm, of a chord that subtends an angle of 120° at the centre of the same circle is

1. 8
2. $6\sqrt{2}$

Kopykitab

3. $5\sqrt{3}$
4. 2π

Q 74: Let $f(x)=\max\{5x, 52-2x^2\}$, where x is any positive real number. Then the minimum possible value of f(x) is

Q 75: A 20% ethanol solution is mixed with another ethanol solution, say, S of unknown concentration in the proportion 1:3 by volume. This mixture is then mixed with an equal volume of 20% ethanol solution. If the resultant mixture is a 31.25% ethanol solution, then the unknown concentration of S is

1. 52%
2. 50%
3. 55%
4. 48%

Q 76: A tank is emptied everyday at a fixed time point. Immediately thereafter, either pump A or pump B or both start working until the tank is full. On Monday, A alone completed ?lling the tank at 8 pm. On Tuesday, B alone completed filling the tank at 6 pm. On Wednesday, A alone worked till 5 pm, and then B worked alone from 5 pm to 7 pm, to fill the tank. At what time was the tank ?lled on Thursday if both pumps were used simultaneously all along?

1. 4:36 pm
2. 4:12 pm
3. 4:24 pm
4. 4:48 pm

Q 77: If a and b are integers such that $2x^2 - ax + 2 > 0$ and $x^2 - bx + 8 \geq 0$ for all real numbers x, then the largest possible value of $2a-6b$ is

Q 78: A water tank has inlets of two types A and B. All inlets of type A when open, bring in water at the same rate. All inlets of type B, when open, bring in water at the same rate. The empty tank is completely filled in 30 minutes if 10 inlets of type A and 45 inlets of type B are open, and in 1 hour if 8 inlets of type A and 18 inlets of type B are open. In how many minutes will the empty tank get completely filled if 7 inlets of type A and 27 inlets of type B are open?

Kopykitab

Q 79: If N and x are positive integers such that $N^N = 2^{160}$ and $N^2 + 2^N$ is an integral multiple of 2^x, then the largest possible x is

Q 80: Let $t_1, t_2, \ldots$ be real numbers such that $t_1+t_2+\ldots+t_n = 2n^2+9n+13$, for every positive integer $n \geq 2$. If $t_k=103$, then k equals

Q 81: If $p^3 = q^4 = r^5 = s^6$, then the value of $\log_s(pqr)$ is equal to

1. 16/5
2. 1
3. 24/5
4. 47/10

Q 82: Ramesh and Ganesh can together complete a work in 16 days. After seven days of working together, Ramesh got sick and his efficiency fell by 30%. As a result, they completed the work in 17 days instead of 16 days. If Ganesh had worked alone after Ramesh got sick, in how many days would he have completed the remaining work?

1. 13.5
2. 11
3. 12
4. 14.5

Q 83: A jar contains a mixture of 175 ml water and 700 ml alcohol. Gopal takes out 10% of the mixture and substitutes it by water of the same amount. The process is repeated once again. The percentage of water in the mixture is now

1. 35.2
2. 30.3
3. 20.5
4. 25.4

Q 84: In a tournament, there are 43 junior level and 51 senior level participants. Each pair of juniors play one match. Each pair of seniors play one match. There is no junior versus senior match. The number of girl versus girl matches in junior level is 153, while the number of boy

Kopykitab

versus boy matches in senior level is 276. The number of matches a boy plays against a girl is

Q 85: If A = {6^{2n} -35n -1: n = 1,2,3,...} and B = {35(n-1) : n = 1,2,3,...} then which of the following is true?

1. Neither every member of A is in B nor every member of B is in A
2. Every member of A is in B and at least one member of B is not in A
3. Every member of B is in A.
4. At least one member of A is not in B

Q 86: A parallelogram ABCD has area 48 sqcm. If the length of CD is 8 cm and that of AD is s cm, then which one of the following is necessarily true?

1. $s \geq 6$
2. $s \neq 6$
3. $s \leq 6$
4. $5 \leq s \leq 7$

Q 87: Let $a_1, a_2, \ldots, a_{52}$ be positive integers such that $a_1 < a_2 < \ldots < a_{52}$. Suppose, their arithmetic mean is one less than the arithmetic mean of $a_2, a_3, \ldots, a_{52}$. If $a_{52} = 100$, then the largest possible value of a_1 is

1. 20
2. 23
3. 48
4. 45

Q 88: Points A and B are 150 km apart. Cars 1 and 2 travel from A to B, but car 2 starts from A when car 1 is already 20 km away from A. Each car travels at a speed of 100 kmph for the first 50 km, at 50 kmph for the next 50 km, and at 25 kmph for the last 50 km. The distance, in km, between car 2 and B when car 1 reaches B is

Q 89: The arithmetic mean of x, y and z is 80, and that of x, y, z, u and v is 75, where u=(x+y)/2 and v=(y+z)/2. If $x \geq z$, then the minimum possible value of x is

Kopykitab

Q 90: If the sum of squares of two numbers is 97, then which one of the following cannot be their product?

1. −32
2. 48
3. 64
4. 16

Q 91: For two sets A and B, let AΔB denote the set of elements which belong to A or B but not both. If P = {1,2,3,4}, Q = {2,3,5,6,}, R = {1,3,7,8,9}, S = {2,4,9,10}, then the number of elements in (PΔQ)Δ(RΔS) is

1. 9
2. 7
3. 6
4. 8

Q 92: The smallest integer n for which $4^n > 17^{19}$ holds, is closest to

1. 33
2. 37
3. 39
4. 35

Q 93: The strength of a salt solution is p% if 100 ml of the solution contains p grams of salt. If three salt solutions A, B, C are mixed in the proportion 1 : 2 : 3, then the resulting solution has strength 20%. If instead the proportion is 3 : 2 : 1, then the resulting solution has strength 30%. A fourth solution, D, is produced by mixing B and C in the ratio 2 : 7. The ratio of the strength of D to that of A is

1. 2 : 5
2. 1 : 3
3. 1 : 4

Kopykitab

4. 3 : 10

Q 94: The area of a rectangle and the square of its perimeter are in the ratio 1 : 25. Then the lengths of the shorter and longer sides of the rectangle are in the ratio

1. 1:4
2. 2:9
3. 1:3
4. 3:8

Q 95: The scores of Amal and Bimal in an examination are in the ratio 11 : 14. After an appeal, their scores increase by the same amount and their new scores are in the ratio 47 : 56. The ratio of Bimal's new score to that of his original score is

1. 5 : 4
2. 8 : 5
3. 4 : 3
4. 3 : 2

Q 96: From a rectangle ABCD of area 768 sq cm, a semicircular part with diameter AB and area 72π sq cm is removed. The perimeter of the leftover portion, in cm, is

1. $80 + 16\pi$
2. $86 + 8\pi$
3. $82 + 24\pi$
4. $88 + 12\pi$

Q 97: A triangle ABC has area 32 sq units and its side BC, of length 8 units, lies on the line x = 4. Then the shortest possible distance between A and the point (0,0) is

1. 4 units
2. 8 units
3. $4\sqrt{2}$ units
4. $2\sqrt{2}$ units

Kopykitab

Q 98: There are two drums, each containing a mixture of paints A and B. In drum 1, A and B are in the ratio 18 : 7. The mixtures from drums 1 and 2 are mixed in the ratio 3 : 4 and in this final mixture, A and B are in the ratio 13 : 7. In drum 2, then A and B were in the ratio

1. 229 : 141
2. 220 : 149
3. 239 : 161
4. 251 : 163

Q 99: Points A, P, Q and B lie on the same line such that P, Q and B are, respectively, 100 km, 200 km and 300 km away from A. Cars 1 and 2 leave A at the same time and move towards B. Simultaneously, car 3 leaves B and moves towards A. Car 3 meets car 1 at Q, and car 2 at P. If each car is moving in uniform speed then the ratio of the speed of car 2 to that of car 1 is

1. 1 : 2
2. 2 : 9
3. 1 : 4
4. 2 : 7

Q 100: $\frac{1}{\log_2 100}-\frac{1}{\log_4 100}+\frac{1}{\log_5 100}-\frac{1}{\log_{10} 100}+\frac{1}{\log_{20} 100}-\frac{1}{\log_{25} 100}+\frac{1}{\log_{50} 100}=?$

1. 1/2
2. 0
3. 10
4. −4

Kopykitab

Solution 1

This is one of the most difficult questions of slot 2. The clue to the right answer lies in finding the key argument of the author. From the above given options, we can shortlist two choices: 1 and 3. Though 3 seems tempting, it is not invalidating the author's main argument because the author's main argument is not about the time taken to arrive at the solution, and about whether there are conflicts in teams characterized by diversity. The author's argument could be valid even if these two points are true. After all option 3 is in a way supporting the author by suggesting that solutions can be arrived at, even though there might a few conflicts and additional time taken by the teams. The author's main concern is diversity and he says that diversity is important. He is against homogeneity throughout the passage, but if it were found that top-scorers possessed multidisciplinary knowledge that enabled them to look at a problem from several perspectives, then his argument on diversity would be totally weakened. Thus option 1 is the right choice.

Solution 2

The author in the passage discusses meritocracy from all the above perspectives except choice 1. Choice 1 speaks of what an ideal team comprises of, but the idea of 'ideal team' has not even come in the passage. To critique something means to evaluate that thing. The author evaluates meritocracy from different perspectives. Choice 2 can be seen in the first para of the passage where the author says: The multidimensional or layered character of complex problems also undermines the principle of meritocracy. Choice 3 is substantiated from the sentences that come in the second para where the author says: Even with a knowledge domain, no test or criteria applied to individuals will produce the best team. In other words, there cannot be a test to assess merit in any field of knowledge. Choice 4 can be found in the first sentence of the second paragraph: Believers in a meritocracy might grant that teams ought to be diverse but then argue that meritocratic principles should apply within each category.

Thus we see that meritocracy has been discussed from all of the above perspectives except 1. The composition of an ideal team has not been discussed anywhere in the passage.

Kopykitab

Solution 3

The last sentence of the second last para says: Programmers also boost the forest 'cognitively' by training trees on the hardest cases – those that the current forest gets wrong. This ensures even more diversity and accurate forests. Thus, if we want to weaken the efficacy of a random decision forest, we should train a large number of decision trees on data derived from easy cases. Thus option 1 directly weakens the argument. There is no need to test the other choices.

Solution 4

To mark the correct answer, we must keep in mind the author's criteria. The author is very much focused on diversity, but at the same time, he says that there cannot any test to judge the best expert. He says such a test is not possible. So the idea of distinction in choice 1 is not at all possible. You can do well in your respective subject test, but the idea of scoring a distinction implies a test, which is just not possible to design. Thus though option 1 has the diversity, it misses the test angle the author discusses. Option 2 has the diversity at the same time implies that an expert can perform well in his area of expertise, but that area of expertise cannot be tested.

Option 3 and 4 are missing on the diversity angle that the author argues in favor of.

Solution 5

To answer the question correctly, we must read the sentence that comes immediately before the sentence in which the idea of neuroscience is introduced. The sentence says: Each of these domains possesses such depth and breadth, that no test can exist. Consider the field of neuroscience

By reading these two sentences, we can say that the author gives neuroscience just as an example to illustrate the idea of depth and breadth of any field. The earlier sentence says 'each of these domains possess…'. Thus it is not neuroscience alone that has immense depth and breadth but almost any other field.

Solution 6

Kopykitab

The idea of convergent evolution would weaken the author's argument of sea travel or trade. The author's argument is that convergent evolution can be ruled out on the basis of the underlying genetic similarities between the two groups. If the author has ruled out convergent evolution, then it cannot be used as an evidence of the snails' sea travel. The sea travel has been used as an evidence in support of the purported snails' migration by sea from Spain to Ireland.

Solution 7

To answer this question, we must carefully understand the main idea of the passage. The passage is about white-lipped grove snails which are found only in Spain and Ireland. The passage focuses on why they are found only in these two places. The author seems to have ruled out a no of possibilities and has zeroed down on the migration theory, through which he suggests that the snails might have migrated on the ships or boats of seafarers who might have carried them as eatables. If humans routinely ate these types of snails before the advent of agriculture, then we can conclude statement 3 which says that seafarers might have carried white-lipped grove snails with them as edibles.

Solution 8

This point has come in the passage. The idea of convergent evolution has been eliminated by the author because there are genetic similarities between the two groups found in two different countries. Presence of genetic similarities means absence of genetic variation. Thus option 3 is the best choice. Option 1 is just the opposite. Absence of genetic similarities would support convergent evolution.

Solution 9

We have to understand the question to arrive at the right answer. The question speaks about several hypotheses. On the basis of 'several hypotheses' and 'the central idea of the passage', we can shortlist two choices. The central idea is about why the white-lipped grove snails are found only in two places. The wiped out idea in option 4 is nowhere mentioned in the passage. So we can eliminate choice 4. Since there is no independent evolution of the two, we cannot choose

Kopykitab

option 1. We must not forget that convergent evolution and independent evolution are one and the same thing.

We are left with two choices only. The first is why the white-lipped grove snails are found only in these two places, and the second is how they might have migrated. The migration theory is a tempting choice, but there are not several hypotheses for this. There is only one hypothesis for the migration theory: the snails might have travelled on boats of seafarers, who might have carried them as eatables.

But there are several hypotheses, some rejected while some improbable, why the snails are found only in these two places. In fact, the whole passage seems to be discussing this idea only. Thus, choice 3 is the best answer.

Solution 10

The author has cited examples of the police officer and the surgeon to highlight the undesirable practices that might result from metric fixation. Option 1 goes out because it has a positive tone to it. To significantly influence something means to have a positive impact on something. Option 1 goes out.

Option 2 makes sense as metrics-linked rewards may result in unethical behavior in undesirable practices. Option 3, like option 1, talks about significant impact, which is not the reason for discussing the actions of these two professions. Choice 4 takes the focus away from 'any role' to 'critical public roles'. The author does not have only critical public roles in mind. He is talking about roles in general.

Solution 11

This is a very simple question. The author talks about the flaws of metric-based rewards. One of the major flaws that the author discusses in the passage is loss of long-term objectives, and focus on short-term gains. Option 2 is one of the consequences that the author discusses in the passage. By discussing the example of a doctor and a policeman, the author points out at the ways people might improve metrics without actually improving their performance. Option 4 too, like option 2, suggests moving away from the more important long-term goals of the organization. The long-

Kopykitab

term improvement in choice 1 is opposite to what the author says in the passage. This is an exception and the right choice.

Solution 12

This is a difficult question. We have to understand the question, what is already given in the passage, and what, when added, would give more substance to the author's argument.

The question wants to pick a choice that would add 'least' depth to the author's argument. So the options that are likely to add depth will go out.

The reason why option 2 becomes the right choice right away is because the author has already discussed the negative consequences of gaming metrics-based performance by taking real-life illustrations of a doctor and a policeman. It would be superfluous for the author to discuss more examples. Option 1 is not discussed in the passage, and is likely to shed more light on why metric fixation is becoming popular despite its drawbacks. The comparative study mentioned in option 3 too is not discussed in the passage and will add some more substance to the author's argument. Option 4 also has not been discussed in the passage. The author has said that a professional judgement-based evaluation is good, but why is not discussed. So the pros and cons will indeed shed more light on this.

Solution 13

This too is a little tricky question, as it focuses on the 'except' part of the right choice. We have to pick an option that cannot be a feature of the No Child Left Behind Act of 2001. Since the No Child Left Behind Act of 2001 is an example of how metric based performance might take the organization's focus away from the more important organizational goals, the act will have features that are in tune with metric based performance criteria.

Option 1: test score is a metric based criterion. Since the option says that it is critical, it is likely to be a possible feature (ignore the choices that are pro metric based performance)

Option 2: the focus is more on test-taking skills (again we have metric based criteria)

Option 3: funding is based on improvement shown in tests (again we have metric based criteria)

Kopykitab

Option 4: subjective evaluation is non-metric based criteria. Thus option 4 is the best choice.

Solution 14

To answer this question, we will take one option at a time

Option 1: all kinds of organization is not the focus. The drawbacks of metric fixation is the main idea of the passage

Option 2: This option completely ignores the drawbacks of metric-based performance evaluation. It rather compares the long term organizational goals vis a vis short-term measures of organizational success.

Option 3: The idea of cost-effectiveness is not there in the passage

Option 4: Precisely what the author is discussing in the passage. It has the keyword metric based performance with its negative outcome, which is what the author is primarily concerned with in the passage.

Solution 15

The first sentence of the second paragraph says that the things in the solar system are believed to have been around since the beginning. Cassini, however, comes up with evidence that challenges this assumption. Throughout the second and third paragraph we have evidence gathered by Cassini pointing at those things in the solar system that must have come into being later. Dione and Tethys are the two such examples discussed in the last paragraph. Thus choice 4 is the best choice.

Solution 16

This question can be answered on the basis of the evidence used to answer the first question. The author discusses Saturn's rings and Saturn's moons to attack the assumption that the things in the solar system have been there since a long long time. Thus the main objective of the passage is to provide evidence that Saturn's rings and moons are recent creations.

Option 1 is the exact opposite of what the author is trying to convey

Kopykitab

Option 2 is not the main objective of the passage. The orbits have been discussed only in the last paragraph where the author says that the orbits of the two of Saturn's moons are not tilted.

Option 3 there is not much mention of Saturn's beauty and its celestial drama.

Solution 17

Support for comet dust can be seen in the last two sentences of the third paragraph. Now we are left with two choices: helium or rock particles. Helium is a gas, while rock particles is matter. The fourth para says that Saturn's rings were created from the old set of moons that destroyed themselves. Thus the rings must have had substance that the moon was made up of. The moon can be made of rock particles, not helium. Thus option 4 is the best choice.S

Solution 18

the fact that the rings haven't discolored and darkened as much as they should have had, if they have been out there since a long time, suggests that they are recent creations. The laundry example is used to explain that. Thus choice 2 is the best answer

Solution 19

We can find evidence for 1 in the second half of the first paragraph. Option 2 can be found in the second last paragraph. Option 4 can be found in the last paragraph. Thus 3 is the best choice as we don't have any evidence in the paragraph for 3.

Solution 20

The author seems to be focusing on service improvement by empowerment. Option 1 captures the main idea aptly. Firstly, it speaks of service improvement of some type of services, secondly it speaks of how that service can be improved: by providing independence and requiring accountability. Thus option 1 is the best choice.

Option 2 goes out because the author has not examined different strategies in the passage; Moreover, education sector is just an example through which the author seems to be communicating his key idea of empowerment and accountability

Kopykitab

Option 3 goes out because it misses the focus of the passage. The focus is not the shortcomings of nurses, but how service delivery can be improved.

Option 4, though close, misses the main idea. The author is not critiquing the government's involvement. Rather, his focus is on what can be done to improve the services.

Solution 21

These types of questions have become quite common in CAT RC. The question wants the answer 'in the context of the passage'. Though the phrase has been used as a title of a book, in the context of the passage it suggests that it was a superficial solution to a more serious problem. The other choices are focusing too much on the nurses and the clinics, but that is not the main idea of the passage. In the context of the passage, the example of nurses is just a small suggestion of a superficial solution to a bigger problem. We should not forget that the question asks us to answer in the context of the passage.

Solution 22

The author in the second last para says that the solution to services that need face-to-face interaction is to hire people who want to teach. In other words, he suggests that we should hire people who are motivated to carry out the job.

Solution 23

this is a slightly confusing question. To answer such questions correctly, we must read them carefully. The question says that service delivery can be improved in all of the following ways except, so we have to pick a choice in which service delivery cannot be improved. Both options 2 and 3 are evident in the passage and are likely to improve service delivery. Now we have two choices: use of technology and elimination of government involvement. We can see that the author has said in the first para that technology can certainly facilitate service delivery in a variety of ways. So the author suggests that technology is helpful but up to some extent.

Elimination of government involvement has not been implied or stated anywhere in the passage. Thus 4 is the best choice

Kopykitab

Solution 24

This is an easy question. The author right across the passage talks of autonomy and empowerment, but if it turned that empowerment leads to increased complacency and rigged performance results, then the author's position would be considerably weakened. Thus 1 is the best choice.

Solution 25

Statement should start the paragraph as it opens the idea by talking about the development of songs in birds. Statement 4 and 5 form a pair because statement 4 speaks of a prescribed path, and statement 5 describes that path (beginning, passing and achieving). So the odd sentence has to be either 3 or 2. Statement 2 is more likely to be a part of the paragraph because it talks about the bird species having a single song or a range of songs.

The right sequence could be 1245. 3 does not fit into the sequence, and is the odd one out.

Solution 26

This is a relatively easy question. There are a few clues that we must notice in order to get the sequence correct in shorter time.

The pronoun 'such activities' in statement 2 must refer to some activities. The only noun it could refer to is phoenixing, which has been introduced in sentence 3. Since statement 3 opens the idea of phoenixing, it should start the paragraph. After statement 3 we can have either 4 or 2. 2 makes more sense because it further adds more information about the idea of phoenixing. Thus 3 and 2 form a pair, and 4 and 1 form another pair because 'his taxpayers' in statement 1 should refer to a noun, which can be found in statement 4 in the Australian minister for Revenue and Services.

Thus 3241 form a logical sequence.

Solution 27

This is an easy question and the right answer should be 3. We can arrive at the right quickly by way of elimination. The passage focuses on delinquency and sports participation, suggesting that

Kopykitab

deviation from delinquency and sports participation is not yet confirmed, as there are many hindrances to arriving at the right conclusion.

Option 1 goes out because it says that there is a link, but the link is not yet established

Option 2 is close but the later researches haven't proved anything yet. They have gathered enough evidence that doubts the earlier optimism, without proving that there is no relationship

Option 3 aptly sums up the main position of the paragraph, which is statistical data not being enough to infer anything about relationship between sports participation and deviance.

Option 4 the direct relationship idea is being doubted in the paragraph, while the option states exactly the opposite.

Solution 28

Statements 1 and 2 have the pronoun 'they', which is likely to refer to a noun. That noun is 'business elite' in statement 3. Thus statement 3 would come before statement 1 and 2.

Statement 3 opens the paragraph by comparing a dieter with the business elite. The idea of social-impact-investing and philanthro-capitalism in statement 3 connects with 'they would fund a million of the buzzwordy programs…' in statement 2. Thus 32 form a pair.

4 and 1 form a pair because in statement 4 'doing the right thing would demand real sacrifice' and 'they would rather do virtuous side project assiduously'. The ideas connect. Thus 3241 form a coherent paragraph.

Solution 29

This question too is a little dubious because all the statements seem to go together. 1 and 2 form a pair. They speak of the same thing- things we must do to avoid disaster. Option 4 will start the paragraph because it introduces the idea. So the right answer boils down to 3 and 5. Either could be the right choice. The official answer, however, is 3

Solution 30

Kopykitab

There is no doubt that statements 2 and 3 form a pair because they both speak of 'having control'. Statement 2 says 'most people … prefer to have control…', while statement 3 says 'having control means…'. Thus 2 and 3 form a pair. The idea of self-management is further elaborated on by 'self-management support', which has been introduced in statement 4. Now we come to the placement of statement 1. As we see, statement 1 is not about self-management support, but about self-management. Thus 1 must come before 4 because in 4 we have shifted our discussion from self-management to self-management support. Thus 2314 is the right sequence. Statement 1 is the intermediate conclusion for statements 2 and 3.

Solution 31

The paragraph speaks about the Japanese government's recommendation. The recommendation is the key idea of the passage. The recommendation is about regulating only genetically modified organisms, and leaving the rest. The reactions are mixed, however the author cautions about the unforeseen risks. Option 3 is the best choice.

Option 1 goes out because the Japanese recommendation is about regulating only genetically modified organisms. This is the main idea, but option 1 does not cover this idea. The right word is exempting, not excepting. Also, the prematurity part of it is nowhere found in the passage. Option 4 says "creating categories within genetically modified products…defies law". The defying of the legal aspect of it is not there in the passage. Option 3 is the best choice.

Solution 32

By reading the statements, we get to know that 213 form a pair. Statement 2 and statement 3 are the two contrasting ideas. 2 and 1 will form a pair. The idea of growing inequality in statement 3 is a consequence of 'large swathes of population getting unemployed', as indicated in statement 1. Thus we see that 2, 1 and 3 form a coherent paragraph. The difficult thing is the placement of statement 4. It could come at the start or at the end.

For this we have to understand the contents of statement 4. It says that 'new institutions emerge…'. Both statements 2 and 1 have those new institutions. In statement 2 it is trade unions, while in statement 1 it is universal basic income. Thus the idea stated in 4 finds further substantiation in statements 2 and 1. 4 will come at the start. 4213 form a coherent paragraph.

Kopykitab

Solution 33

This question is slightly dubious. Though the official answer is 3, it is statement 1 that should be the right answer. We can start with statement 3, and continue the idea with statement 5. Statement 2 takes over from 5, with statement 4 coming at the end. Thus 3524 form a coherent paragraph, leaving 1 as the odd one out.

Statement 3 speaks of the things that are likely to disturb sleep. Statement 5 adds one more threat- smartphones. Statement 2 gives a name to that threat, while 4 adds some more information as to why such apps have found a market.

Statement 1 should be the odd one out. However, surprisingly, the official answer given by CAT is 3.

Solution 34

The passage starts with a few questions. The answer is nowhere given by the author. After the questions, the author says that proponents of bad Samaritan laws must overcome three obstacles, and further goes on to elaborate what those obstacles are. These obstacles are the test which must be overcome as per the author. Thus choice 4 is the best choice.

Option 3 goes out because nowhere has the author suggested or implied that the laws must be enacted. The idea of 'everyone agrees', in option 2, is again nowhere found in the message and nor is it the main idea of the passage. Though what is given in option 1 is correct in the context of the passage, it is not the key focus on the paragraph. In summary questions we must capture the key idea of the passage. Any option that ignores the key idea cannot be the right choice.

Kopykitab

Solution 35 to 38

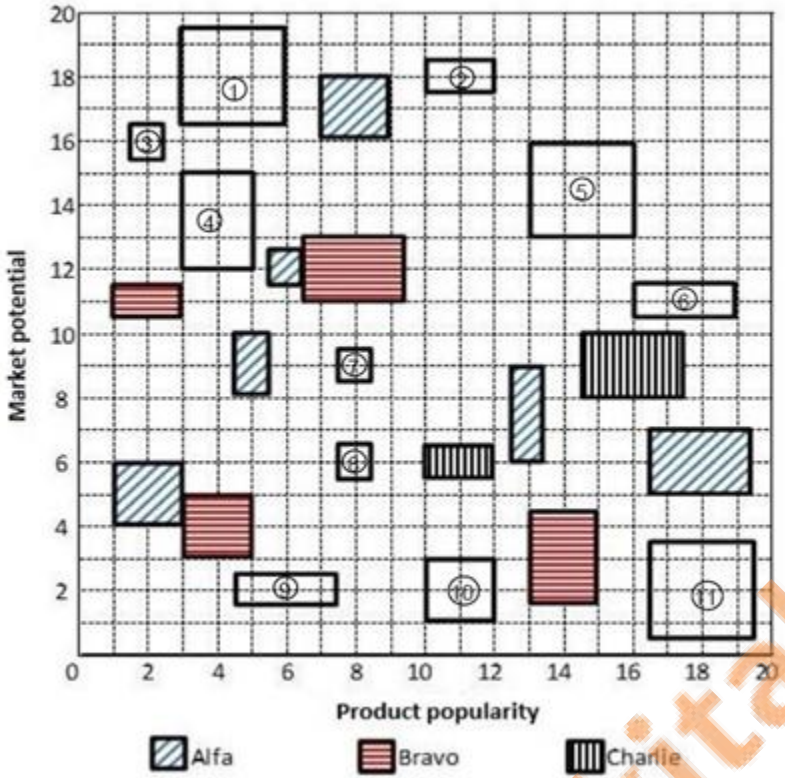

From the given information we can find which product belong to which company. In the given figure the products (number) would belong to the following companies

Alfa	Bravo	Charlie
2, 3, 4, 7/8	1, 6, 10	5, 8/7, 9, 11

So also the entire graph can be divided into four equal parts with the bottom left part having products in the No hope category, the bottom right part with products in the Blockbuster category, the top left part with products in the Doubtful category and the top right part with products in the promising category.

Question 35:

The areas of all the products in the different categories are

No-hope – 4 + 4 + 3 + 2 + 1 + 1 = 15

Blockbuster – 2 + 4 + 3 + 6 + 6 +6 + 9 = 36

Doubtful – 2 + 1+ 6 + 6 + 1 + 9 + 4 = 29

Promising – 2 + 9 + 3 = 14

As the areas is proportional to the revenue the corresponding product, products under Blockbuster category had the highest revenue.

Ans : Blockbuster

Question 36:

The number of products of Bravo in the different categories are

No-hope (bottom left) – 1

Doubtful (top left) – 3

Promising (top right) – 1

Blockbuster (bottom right) – 2

The correct sequence is 1, 3, 1, 2

Ans : 1, 3, 1, 2

Question 37:

Revenue of Bravo from No-hope products – 4

Revenue of Charlie from No-hope products – 4.

The statements is true.

Alfa's revenue from Blockbuster products

Charlie revenue from Promising products – 9

The statement is true

Total revenue from No-hope products – 15

Total revenue from Doubtful products – 29

Kopykitab

The statement is true

Bravo's revenue from Blockbuster products – 6 + 4 = 10

Alfa's revenue from Doubtful products – 6 + 4 + 1 + 1= 12

The statement is not true

Ans : Bravo's revenue from Blockbuster products was

greater than Alfa's revenue from Doubtful products

Question 38:

The total revenue of Bravo is 4 (No. hope) + 10 (Blockbuster) + 17 (Doubtful) + 3 (Promising) = 34

crore. **Ans : 34 .**

Solution 39 to 42

Question 39:

Let the total market size be 100 units. The sales of Azra, Bysi, Cxqi and dipq would be 40, 25, 15 and 20 units respectively.

The revenue would be as follows

Azra = 40 x 15,000 = 6.0 lac

Bysi = 25 x 20,000 = 5.0 lac

Cxgi = 15 x 30,000 = 4.5 lac

Dipq = 20 x 25,000 = 5.0 lac

The brand with the highest revenue is Azra.

Ans : Azra

Question 40:

The profits for the different brands, assuming revenue as in the previous question would be

Kopykitab

Azra $-6.0 \text{ lac} \times \frac{10}{100} = 60,000$

Bysi $-5.0 \text{ lac} \times \frac{30}{100} = 1,50,000$

Cxgi $-4.5 \text{ lac} \times \frac{40}{100} = 1,80,000$

Dipq $-5.0 \text{ lac} \times \frac{30}{100} = 1,50,000$

The profit is the highest for Cxqi

Ans : Cxqi

Question 41:

The new market share, selling prices and profitability for the different brands are

Brand	Market share	Selling price	Profitability
Azra	35	15,000	10
Bysi	20	20,000	30
Cxqi	30	18,000	20
Dipq	15	25,000	30

Now the total sales is 140 units.(Increase of 40%) The profits are as follows

Azra $-49 \times 15,000 \times \frac{10}{100} = 73,500$

Bysi $-28 \times 20,000 \times \frac{30}{100} = 1,68,000$

Cxgi $-42 \times 18,000 \times \frac{20}{100} = 1,51,200$

Dipq $-21 \times 25,000 \times \frac{30}{100} = 1,57,500$

The profit is the highest for Bysi

Kopykitab

Ans : Bysi

Question 42:

The profits increased for Azra (60,000 – 73,500) for

Bysi (1,50,000 – 1, 68,000) and Dipq (1,50,000 –

1,57,500)

Ans : Azra, Bysi, Dipq

Solution 43 to 46

From the given information,

Balaram is the third person to enter room 101.

Erina was allotted either room 102 or 103.

Three persons entered the room before Fatima. It means Fatima and Akil entered into room 101.

Ganeshan entered room 102 with only one other person. Thus, only Erina entered room 103.

Chitra was the last person to enter the room. Thus, Chitra entered room 102 with Ganeshan.

Divya, who was the second person to enter room 101 From the above information we get the arrangement as follows.

101	102	103
Akil	Ganeshan	Erina
Divya	Chitra	
Balaram		
Fatima		

Question 43:

Divya entered room 101.

Ans : Definitely room 101

Kopykitab

Question 44:

No one entered into the room 102 before Ganeshan.

Ans : No one

Question 45:

Erina entered room at 07:45am as in room 101- Divya and Balaram entered before Fatima and Ganeshan entered the room before Chitra, thus Divya, Balaram and Ganeshan entered room before Chitra and Fatima in any order.

Ans : 7:45 am

Question 46:

From the information, Ganeshan entered room at 7:10 am, Divya entered room at 7:15 am and Balaram

entered room at 7:25 am.

Ans : 7:25 am

Solution 47 to 50

The base exchange rates of currencies A, B and C with respect to L is in the ratio 100 : 120 : 1.

The given information can be tabulated as follows

101	102	103
Akil	Ganeshan	Erina
Divya	Chitra	
Balaram		
Fatima		

The outlet received 88,000 units of L by selling A and the ratio of amounts of L used to by A and B are in the ratio 5 : 3 and from the sales of A and B are in the ratio 5 : 9.

Kopykitab

This set is best solved by looking at the choices for the question which asked for the base exchange rate of currency C. From that we have only two possible value for the base exchange rates for A, B and C 100,120 and 1 or 200, 240 and 2.

Assuming L to be100 for A.

Units sold of $A = \frac{88,000}{110} = 800$

As the net addition is 800, the units of A bought is 1600 Amount of L used in buying 1600 units is 1600 x 0.95

x 100 = 152000 As the amount used to buy A and B are in the ratio 5 : 3, the amount used to buy B is $\frac{152000}{5} \times 3 = 91,200$

Number of units of B bought = $\frac{91,200}{114} = 800$

As the net addition of B is zero, number of units of B sold = 800.

The amount received = 800 x 132 = 105600

The amount received form selling A = 88,000

As 88,000 : 105600 is not in the ratio 5 : 9 as given in the data the base exchange rate for A is not 100 and has to be 200.

Units sold for $A = \frac{88000}{220} = 400$

As net addition is 800, the units of A bought is 1200.

Amount of L used in buying 1200 units of A = 1200 x 0.95 x 2000 = 228000.

As the amount used to buy A and B are in the ratio 5 :3, quantity of L used to buy B is $\frac{228000}{5} \times 3 = 136800$

Number of units of B bought $= \frac{136800}{228} = 600$

Kopykitab

As the net addition in B is zero, the number of units of B sold = 600.

The amount received from selling B = 600 x 264= 158400

The amount received from selling A = 88,000

The required ratio $\frac{88,000}{158400} = \frac{5}{9}$

Question 47:

Number of units of currency A bought 400 + 800 = 1200

Question 48:

As the net addition in the number of units of C is 3,000 and the buying and selling rates are in the ratio 0.95 and 1.1, assuming x units are sold 0.95 (x + 3000) = 1.1 (x)

0.15x = 2850

X= 19000

Question 49:

The base exchange rate of currency B with respect to L is 240.

Question 50:

The buying exchange rate of currency C with respect to L on that day was 1.90.

Solution 51 to 54

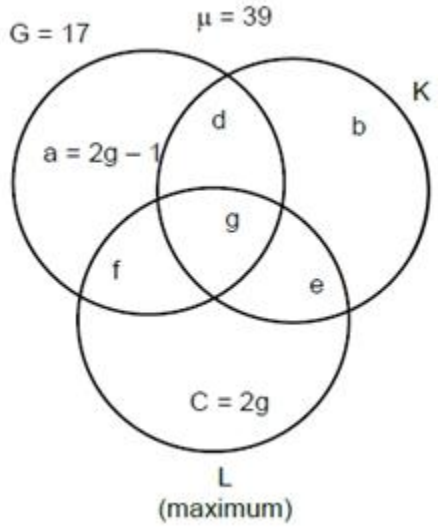

The given data can be represented as follows.

Kopykitab

f + g + d =10 (given)

g + e = b (given)

Since f + g + d = 10, g = 7 = 2g – 1

Therefore, 2g = 8 ∴ f = 4

Thus, g = 4, c = 8, a = 7 and f + d = 6

b + e = 39 – (G + c) = 14

therefore g + 2e = 14 Hence, e = 5 and b = 9

Since, L is maximum we get the following cases.

Case (i)

G = 17 K = 20 L = 21 d = 2 f = 4

Case (ii)

G = 17 K = 19 L = 22 d = 1 f = 5

Case (iii)

G = 17 K = 18 L = 23 d = 0 f = 6

Question 51:

Kopykitab

G and L but not K = f = 4. Ans : 4

Question 52:

The given condition is possible in case (ii). Hence, the number of students enrolled in L = 22. Ans : 22

question 53:

From g = 4, one person moves to f, one person to d and two persons to e. Then the value of G and K = d + g = 2. Ans : 2

Question 54:

From the above G and L = f = 6. Ans : 6

Solution 55 to 58

Let a, b, c and d be the weights of parameters F, R, P and I respectively.

Given,

(i) $30a + 20b + 20c + 40d > 40a + 30b + 20c + 20d$

(ii) $40a + 30b + 20c + 20d > 40a + 20b + 20c + 30d$

(iii) $50a + 50b + 40c + 50d > 50a + 50b + 50c + 40d$

From (i), $2d > a + b$

From (ii), $b > d$

From (iii), $d > c$

$\Rightarrow b > d > c$

a, b, c and d are 0.1, 0.2, 0.3 and 0.4 in any order.

d cannot be 0.1 or 0.2. ($\because$ 2d cannot be greater than a + b)

d can be 0.3 or 0.4, but given $b > d$.

$\Rightarrow b = 0.4, d = 0.3$

Kopykitab

$2(0.3) > 0.4 + a$

$a < 0.2$

$a = 0.1, c = 0.2$

	F(0.1)	R(0.3)	P(0.2)	I(0.4)	
A - One	5	15	10	16	46
Best Ed	4	6	4	8	22
Cosmopolitan	4	6	4	12	26
Dominance	2	6	8	12	28
Education Aid	5	15	8	20	48
Fancy	5	15	8	16	42
Global	3	0	4	8	15
High Q	3	6	4	16	29

Question 55

Weight of faculty parameter is 0.1.

Ans : 0.1

Question 56

Three colleges received AAA rating.

Ans : 3

Question 57

Height overall score among the eight colleges is 48.

Ans : 48

Question 58

No college has score between 31 and 40 (both inclusive).

Ans : 0

Solution 59 to 62

Kopykitab

Given 'peacock is designated as the national bird of India' is coded as ' 5688999 35 1135556678 56 458 13666689 1334 79 13366'

9 is the code for o and c from the words peacock and of.

F is coded as 7 from the word of.

I is coded as either 3 or 6 from the word India, but from the word 'is' and 'designated' code for 'I' is 3.

S is coded as 5 from the word is.

A is coded as 6 from the word 'as'.

N is coded as 6 from the word national.

Thus D is coded as 1 from the word India.

E is coded as 5 from the word designated.

T is coded as 8 from the word 'the' and 'National'.

Thus H is coded as 4 from the word 'the'. G is coded as 7. L is coded as 1 from the word 'National'.

P and K are coded as 8 from the word 'peacock'. B and R are coded as 3 and 4 many order from the word 'bird'.

We get the codes as follows

Kopykitab

Code	Letter
1	D, L
2	
3	I
4	H
5	S, E
6	A, N
7	F, G
8	T, P, K
9	O, C

.

B and R is coded as 3 or 4.

Question 59

L is coded as '1'. Ans : 1

Question 60

Either 3 or 4 is the code for B. Ans : 3 or 4

Question 61

The code for 8 and 9 is identified. Ans : 2

Question 62

S, U, V cannot be coded with same digit.

Ans : S, U, V

Solution 63 to 66

Number of young visitors = 2 x number of middle age visitors

Number of middle age visitors = 2 x number of old visitors

Kopykitab

Total number of tickets sold = total number of visitors = 140

Hence, the number of young visitors = 80, the number of middle age visitors = 40 and the number of old visitors = 20

The given data can be tabulated as follows.

	Old = 20	Middle Age = 40	Young = 80	Total = 140
Platinum			Platinum/2	
Gold	a			
Economy	a		38	55
Total				

Question 63

Since half of the platinum tickets were purchased by young visitors, the remaining half were purchased by old and middle age visitors. Since these two are equal, half of total number of platinum tickets should be an even number. Among the given values, this is possible only for 32 and 36.

In case of 36, Old- Platinum = 9. In that case 2a = 11. But this is not possible. Hence, the total number of platinum tickets sold can only be 32.

Ans : 32

Question 64

Let Old – platinum = Middle aged – Economy = x

We get x + 2a = 20 and a + x + 38 = 55

By solving these two equations we get x = 3.

Ans : 3

Question 65

If the number of Old visitors buying Gold tickets was strictly greater than the number of Young visitors buying Gold tickets, then the number of Middle-aged visitors buying Gold tickets was

The maximum possible value of Young - gold = x – 1

Kopykitab

Then young – platinum = 80 – (38 + x – 1) = 43 – x

Hence, Old – platinum + Middle age – Platinum = 43 – x

Total old + Middle age = 60

(Old – platinum + Middle age – platinum) + (Old – gold + Middle age – gold) + (Old – economy + Middle age – economy) = 60

Hence, Old – gold + Middle age – gold = x

Thus, Middle age – gold = 0

Ans : Zero

Question 66

Since Old – Economy + Middle age – economy = 17, these two can never be equal. Hence, the statement that "The numbers of Old and Middle-aged visitors buying Economy tickets were equal" is false.

Ans : "The numbers of Old and Middle-aged visitors buying Economy tickets were equal"

Solution 67

N^{th} term of the series can be written as

$$tn = (4n+3)(4n+7)$$

$$= 16n^2 + 40n + 21$$

$$\Sigma tn = 16\Sigma n^2 + 40\Sigma n + 21\Sigma 1$$

$$= 16\frac{n(n+1)(2n+1)}{6} + 40\frac{n(n+1)}{2} + 21n$$

here n = 23 (7, 11, 15….. 95 is an AP with common different 4 with 23 terms)

$$\sum t_n = \frac{16\times 23\times 24\times 47}{6} + 20\times 23\times 24 + 21\times 23$$

= 80707

Solution 68

Let 'ab' be the two digit number. Where b $\neq$ 0.

On interchanging the digits, the new number will be 'ba'

As per the condition 10a+b > 3×(10b + a)

7a > 29b

For b = 1, a = {5, 6, 7, 8, 9}

For b = 2, a = {9}

For b = 3, no value of 'a' is possible.

Hence, there are a total of 6 such numbers

Solution 69

Given, $n^3 - 11n^2 + 32n - 28 > 0$

When $n = 2, n^3 - 11n^2 + 32n - 28 = 0$

$\Rightarrow (n-2)\left(n^2 - 9n + 14\right) > 28$

$\Rightarrow (n-2)(n-7)(n-2) > 28$

For n < 2, (n – 2)(n – 7)(n – 2) is negative.

For 2 < n < 7, (n – 2)(n – 7)(n – 2) is negative.

For n > 7, (n – 2)(n – 7)(n – 2) is positive.

When n = 8, (n – 2)(n – 7)(n – 2) = 36, which is greater than 28. Least integral value of n which satisfies the inequation is 8.

Solution 70

Interest to be repaid to Ankit at the end of the year = 0.08X

Interest that Gopal would receive from Ishan in two cases are as given.

Case I: if he lends X + Y

Interest received = (X + Y) × 0.1 = 0.1X + 0.1Y

Interest retained by Gopal after paying to Ankit

= (0.1X + 0.1Y) – (0.08X) = 0.02X + 0.1Y

Given that Interest retained by Gopal is same as that accrued by Ankit

=> (0.02X + 0.1Y) = 0.08X

Kopykitab

=> Y = 0.6X

Case II: if he lends X + 2Y

Interest received = (X + 2Y) × 0.1 = 0.1X + 0.2Y

Interest retained by Gopal after paying to Ankit

= (0.1X + 0.2Y) – (0.08X) = 0.02X + 0.2Y

Given that interest retained by Gopal would increase by 150

=> (0.02X + 0.2Y) – (0.02X + 0.1Y) = 150

0.1Y = 150

=> Y = 1500 and X = 1500×0.6= 2500

Hence X + Y = 2500 + 1500 = 4000

Solution 71

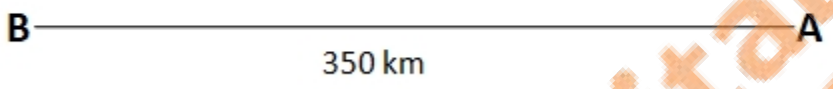

Let 'x' and 'y' be the speed (in km/hr) of cars starting from both A and B respectively.

If they both move in east direction, then B will overtake A only if y > x.

Also, relative speed of both the cars when they move in east direction = (y - x) km/hr

It is mentioned that they take 7 hours to meet. i.e. they travel 350 km in 7 hours with a relative speed of (y-x) km/hr.

Hence, (y - x) = 350/7 = 50 km/hr.

Solution 72

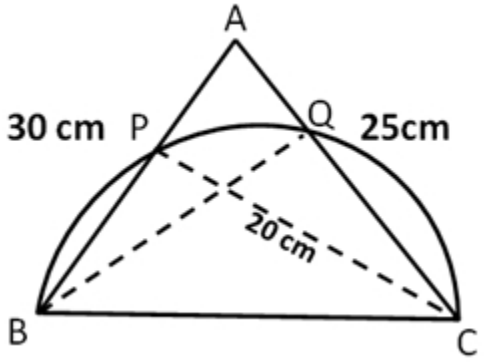

Refer to the below diagram

Observe that triangle BPC and BQC are inscribed inside a semicircle. Hence,

$\angle$ BPC = $\angle$ BQC = 90°

Therefore, we can say that BQ $\perp$ AC and CP $\perp$ AB.

Also, In triangle ABC,

Area of triangle = (1/2)×Base×Height = (1/2) ×AB×CP = (1/2) ×AC×BQ

$$\Rightarrow \text{BQ} = \frac{AB \times CP}{AC} = \frac{30 \times 20}{25} = 24 \text{ cm.}$$

Solution 73

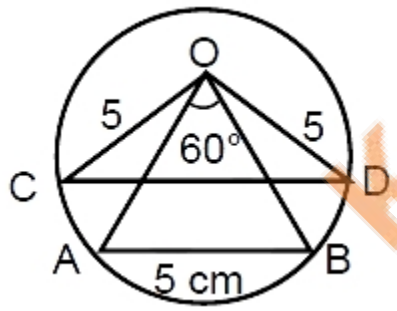

Since ΔOAB is equilateral,

radius of the circle is 5 cm .

In ΔOCD, by sine rule,

$$\frac{5}{\sin 30^\circ} = \frac{\text{CD}}{\sin 120^\circ}$$

$$\Rightarrow \text{CD} = 5\frac{\sqrt{3}}{2} \times 2$$

$= 5\sqrt{3}$

Solution 74

Given x is positive real number. The minimum value of the maximum $\{5x, 52-2x^2\}$ will occur when both the graphs intersect. i.e., when $5x = 52 - 2x^2$

$2x^2 + 5x - 52 = 0$

$2x^2 + 13x - 8x - 52 = 0$

$x(2x+13) - 4(2x+13) = 0$

$(x-4)(2x+13) = 0$

$x = 4$ or $\frac{-13}{2}$

When $x = 4, f(x) = 20$

Solution 75

Let the volume of the first and the second Solution be 100 and 300.

When they are mixed, quantity of ethanol in the mixture

= (20 + 300S)

Let this Solution be mixed with equal volume i.e. 400 of third Solution in which the strength of ethanol is 20%.

So, the quantity of ethanol in the final Solution

= (20 + 300S + 80) = (300S + 100)

It is given that, 31.25% of 800 = (300S + 100)

or, 300S + 100 = 250

or S = $\frac{1}{2}$ = 50%

Hence, 50 is the correct answer.

Kopykitab

Solution 76

Let x be the time, on a 24 hours clock, at which the tank is empty.

Time taken by pipe A alone to fill the tank is (20 – x) hrs.

Time taken by pipe B alone to fill the tank is (18 – x) hrs.

On the other day, A fill the tank for (15 – x) hrs and B for 2 hrs.

Let A and B be the rate of works of pipe A and B respectively.

$\Rightarrow (20-x)A = (18-x)B = (17-x)A + 2B$

$\Rightarrow \frac{A}{B} = \frac{2}{3}$

$\Rightarrow (20-x)2 = (18-x)3$

$\Rightarrow (20-x)A = 1$

Let $(20-x)A = 1$

$A = \frac{1}{6}$

$B = \frac{1}{4}$

When both work simultaneously, time taken

$= \frac{1}{\frac{1}{6}+\frac{1}{4}} = 2.4\text{hrs} = 2\text{hrs}24\text{min}$

The tank will be filled by $16:24$ i.e. $4:24$ pm

Solution 77

$2x^2 - ax + 2 > 0 \forall x \in R$

$\Rightarrow \Delta < 0$

$\Rightarrow \ a^2 - 4\times 2\times 2 < 0$

$\Rightarrow a^2 < 16$

$\Rightarrow -4 < a \ \ x^2 - bx + 8 \geq 0 \forall x \in R$

$\Rightarrow b^2 - 4(8) \leq 0$

$\Rightarrow -4\sqrt{2} \leq b \leq 4\sqrt{2}$

As b is integer $-5 \leq b \leq 5$

Therefore, maximum possible value of 2a – 6b is 2(3) – 6(–5) = 36

Solution 78

Let the rate of filling of Type A and Type B pipes be a and b respectively.

Given 30×(10a + 45b) = 1 and 60×(8a + 18b) = 1

=> 30 × (10a + 45b) = 60 × (8a + 18b)

=> 10a + 45b = 16a + 36b

=> 3b = 2a or a = 1.5b

The total work = 30 × (10a + 45b) = 30 × (15b + 45b)

= 1800b

Required answer $= \frac{1800b}{7a+27b} = \frac{1800b}{10.5b+27b} = 48$

Solution 79

Given $N^N = 2^{160} = 2^{5\times32}$

$= \left(2^5\right)^{32} \Rightarrow N^N = 32^{32}$

$\Rightarrow N = 32$

$N^2 + 2^N = 32^2 + 2^{32}$

$\Rightarrow \left(2^5\right)^2 + 2^{32}$

$\Rightarrow 2^{10} + 2^{32}$

$= 2^{10}\left(1+2^{22}\right)$

Or x is 10

Solution 80

$t_1 + t_2 + \ldots + t_n = 2n^2 + 9n + 13 \rightarrow (1)$

$t_1 + t_2 + \ldots + tn - 1 = 2(n-1)^2 + 9(n-1) + 13 \rightarrow (2)$

From $(2)-(1)$, we get $t_n = \left(2n^2 + 9n + 13\right) - \left(2(n-1)^2\right.$

$\left.+9(n-1)+13\right) = 4n+7$

Given $t_k = 103 => 4k + 7 = 103 \Rightarrow k = 24$

Solution 81

Let $p^3 = q^4 = r^5 = s^6 = k$

Kopykitab

$p = k^{1/3}, q = k^{1/4}, r = k^{1/5}, s = k^{1/6}$

$$\text{pqr} = \text{k}^{\left(\frac{20+15+12}{60}\right)} = \text{k}^{\frac{47}{60}}$$

$$\log_s(\text{pqr}) = \log_{\text{k}^{\frac{1}{6}}} \text{k}^{\frac{47}{60}}$$

$$= \left(\frac{47}{60} \times 6\right) \log_{\text{k}} \text{k}$$

$$= \frac{47}{10}$$

Solution 82

Let r and g be the rates of work of Ramesh and Ganesh respectively.

Let $(\text{r}+\text{g})16 = 1$

$$\Rightarrow (r+g) = \frac{1}{16}$$

$$(r+g)7 = \frac{7}{16}$$

Remaining work to be done $= \frac{9}{16}$

Given, $(0.7r+g)10 = \frac{9}{16}$

$$7r + 10g = 9r + 9g$$

$$g = 2r$$

$$r = \frac{1}{48}$$

$$g = \frac{1}{24}$$

Time taken by g alone to complete the work $= \frac{\frac{9}{16}}{\frac{1}{24}} = 13.5$

Solution 83

Final quantity of alcohol in the mixture = $\frac{700}{700+175}\times(\frac{90}{100})^2\times[700+175]$ = 567 ml

Therefore, final quantity of water in the mixture = 875 - 567 = 308 ml

Hence, the percentage of water in the mixture = $\frac{308}{875}\times 100$ = 35.2 %

Solution 84

Among a group of n persons, number of matches played = n(n – 1)/2

Among the Junior participants, let the number of girls be n.

The number of matches played among girls

= n(n – 1)/2 = 153

=> n(n – 1) = 306 = 18 × 17 => n = 18

Number of boys = 43 – 18 = 25

The number of matches played between a boy and a girl = 25×18 = 450

Among the Senior level participants, let the number of boys be n.

The number of matches played between two boys

= n(n – 1)/2 = 276

=> n(n – 1) = 552 = 24 × 23 => n = 24

The number of girls = 51 – 24 = 27

The number of matches played between a boy and a girl = 27 × 24 = 648

Required answer = 450 + 648 = 1098

Solution 85

$A = 36^n - 35n - 1 = 36^n - 1^n - 35n$

Since $a^n - b^n$ is divisible by a $-b$ for all positive integral values of n, A is a multiple of 35 for any integral value of n and B is a set containing all the multiple of 35 including 0.

Hence, every member of A is in B but not every element of B is in A.

Solution 86

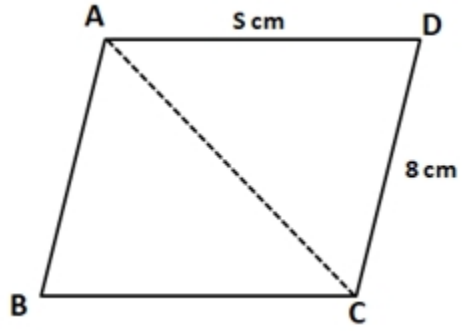

>

We can see that area of parallelogram ABCD = 2×Area of triangle ACD

48 = 2×Area of triangle ACD

Area of triangle ACD = 24

$(1/2)\times CD\times DA\times sinADC = 24$

$AD\times sinADC = 6$

We know that $sin\theta \leq 1$, Hence, we can say that AD $\geq$ 6

$\Rightarrow$ s $\geq$ 6

Solution 87

We want to maximize the value of a1, subject to the condition that a1 is the least of the 52 numbers and that the average of 51 numbers (excluding a1) is 1 less than the average of all the 52 numbers. Since a_{52} is 100 and all the numbers are positive integers, maximizing a1 entails maximizing a_2, a_3, ….a_{51}.

The only way to do this is to assume that a_2, a_3…. a_{52} are in an AP with a common difference of 1.

Let the average of a_2, a_3…. a_{52} i.e. a_{27} be A.

(Note: The average of an odd number of terms in an Arithmetic Progression is equal to the value of the middle-most term)

Since $a_{52} = a_{27} + 25$ and $a_{52} = 100$

=> A = 100 – 25 = 75

$a_2 + a_3 + \ldots + a_{52} = 75 \times 51 = 3825$

Given $a_1 + a_2 + \ldots + a_{52} = 52(A - 1) = 3848$

Hence $a_1 = 3848 - 3825 = 23$

Solution 88

Time taken to cover first 50 km at 100 km/hr = $\frac{1}{2}$ hr.

Time taken to cover second 50 km at 50 km/hr = 1 hr.

Time taken to cover last 50 km at 25 km/hr = 2 hr.

When car 2 starts, car 1 has already covered 20 km.

So, time taken by car 1 to reach B after car 1 starts = total time - time required to travel first 20 km

= 3 hr 30 min - 12 min = 3 hr 18 min

Distance travelled by car 1 = (50 + 50 + 45) = 145 km

Distance from B = (150 - 145) km = 5 km

Hence, 5 is the correct answer.

Solution 89

Given $\frac{x+y+z}{3} = 80$

$\Rightarrow x + y + z = 240$ …. (1)

also $\frac{x+y+z+u+v}{5} = 75$

$x + y + z + u + v = 375$ …. (2)

From (1) and (2), $u + v = 135$ …. (3)

$\frac{x+y}{2} + \frac{y+z}{2} = 135$

$x+2y+z=270$ …. (4)

From (1) & (4), y=30

$\Rightarrow x+z=210$

Since x ≥ z, x takes the minimum possible value at

x = 105

Solution 90

Let a and b be the two numbers.

We know that for any two numbers $AM \geq GM$

$$\Rightarrow \frac{a^2+b^2}{2} \geq ab$$

$$ab \leq \frac{97}{2}$$

$$ab \leq 48.5$$

Among the options, only 64 is greater than 48.5

Solution 91

P = {1,2,3,4} and Q = {2,3,5,6,}

PΔQ = {1, 4, 5, 6}

R = {1,3,7,8,9} and S = {2,4,9,10}

RΔS = {1, 2, 3, 4, 7, 8, 10}

(PΔQ)Δ(RΔS) = {2, 3, 5, 6, 7, 8, 10}

Thus, there are 7 elements in (PΔQ)Δ(RΔS) .

hence, 7 is the correct answer.

Solution 92

$4^n > 17^{19}$

$\Rightarrow 16^{n/2} > 17^{19}$

Therefore, we can say that n/2 > 19

n > 38

Solution 93

Let 'a', 'b' and 'c' be the concentration of salt in Solutions A, B and C respectively.

It is given that three salt solutions A, B, C are mixed in the proportion 1 : 2 : 3, then the resulting Solution has strength 20%.

$$\Rightarrow \frac{a+2b+3c}{1+2+3}=20$$

$$\Rightarrow a+2b+3c=120 \ \ldots (1)$$

Also, if the proportion is 3 : 2 : 1, then the resulting Solution has strength 30%.

$$\Rightarrow \frac{3a+2b+c}{1+2+3}=30$$

$$\Rightarrow 3a+2b+c=180 \ \ldots (2)$$

From equation (1) and (2), we get

$$\Rightarrow b+2c=45$$

By observation, we find that b = c = 15 and a = 45.

So if we mix Solution B and C in any ratio we get the mixture with 15% concentration whereas A's strength = 45%.

Hence, the required ratio = $\frac{15}{45}$ = 1 : 3

Solution 94

Let the length and the breadth of the rectangle be L and B respectively.

Given that $\frac{\text{Area of rectangle}}{\text{Perimeter}^2}=\frac{1}{25}\Rightarrow\frac{L\times B}{(2(L+B))^2}=\frac{1}{25}$

$$\Rightarrow 25LB=4L^2+4B^2+8LB$$

$= L^2 + B^2 = (17/4)LB$

(Note: Alternatively, we can also solve the quadratic equation in terms of L/B and we'd get the same result, i.e. 4 or ¼)

Since B < L, the ratio B : L = 1 : 4

Solution 95

Given, ratio of the scores of Amal and Bimal is 11 : 14.

Let 11x and 14x be the scores of Amal and Bimal.

Let a be the score which is increased.

$$\Rightarrow \frac{11x+a}{14x+a} = \frac{47}{56}$$

$$616x + 56a = 658x + 47a$$

$$9a = 42x$$

$$a = \frac{42x}{9}$$

Required ratio $= \left(14x + \frac{42x}{9}\right) : 14x$

$$= \left(1 + \frac{1}{3}\right) : 1$$

$$= 4:3$$

Solution 96

Area of the semicircle with AB as a diameter = $\frac{1}{2} \times \pi \times (\frac{AB^2}{4})$

$$\Rightarrow \frac{1}{2} \times \pi \times (\frac{AB^2}{4}) = 72 \times \pi$$

$$\Rightarrow AB = 24cm$$

It is also know that the area of the rectangle ABCD = 768 sq.cm

$\Rightarrow$ AB×BC = 768

$\Rightarrow$ BC = 32 cm

Kopykitab

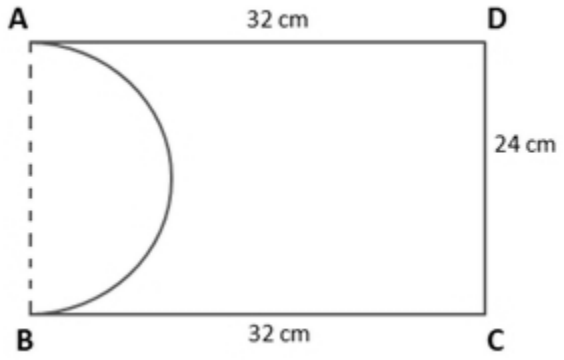

Observe that the perimeter of the remaining shape = AD + DC + BC + Arc(AB)

$\Rightarrow$ $32+24+32+\pi \times 24/2$

$\Rightarrow$ $88+12\pi$

Solution 97

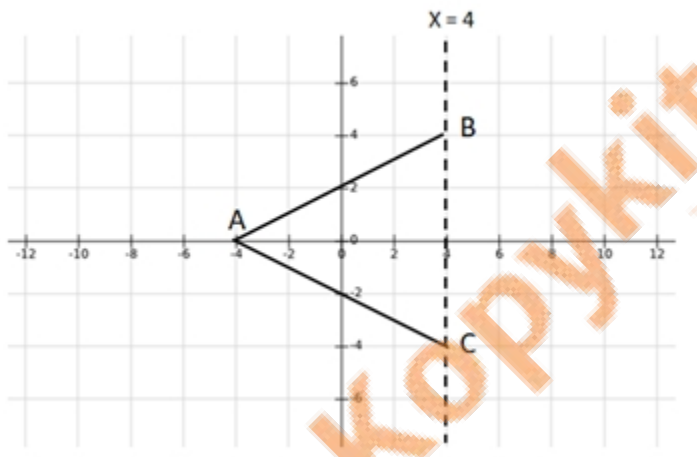

Since we want point A to be as close to the origin as possible, let point A lie on the x axis and its coordinates be (a, 0).

The distance of A from side BC (lying on the line x = 4) is the height of the triangle

=> The height of the triangle ABC = |a – 4|

Given the area of the triangle = 32

=> (1/2) × 8 × |a – 4| = 32 => |a – 4| = 8

=> a = 12 or –4

Required answer is the shortest distance from (0, 0) i.e. 4 when a = –4.

Solution 98

Let the ratio of A and B in drum 2 be x : 1

Applying alligation,

$$\frac{13}{20}-\frac{x}{x+1}=\frac{3}{4} => \frac{13}{20}-\frac{x}{x+1}=\frac{3}{4}\times\frac{72-65}{100}=\frac{21}{400}$$

$$=> \frac{x}{25}-\frac{13}{20}=\frac{13}{20}-\frac{21}{400}=\frac{239}{400}$$

$$=> 400x=239x+239$$

$$x=239/161$$

Required ratio is 239 : 161.

Solution 99

Car 3 meets car 1 at Q, which is 200 km from A.

Therefore, at the time of their meeting car 1 must have travelled 200 km and car 3 must have travelled 100 km.

As the time is same, ratio of speed of car 1 to speed of car 3 = 2 : 1.

Car 3 meets car 2 at P, which is 100 km from A.

Therefore, at the time of their meeting car 2 must have travelled 100 km and car 3 must have travelled 200 km.

As the time is same, ratio of speed of car 2 to speed of car 3 = 1 : 2.

Speed of car 1 : speed of car 3 = 2 : 1

And speed of car 2 : speed of car 3 = 1 : 2

So, speed of car 1 : speed of car 2 : speed of car 3 = 4 : 1 : 2

Solution 100

We know that $\frac{1}{\log_b a}=\log_a b$, therefore,

$$\frac{1}{\log_2 100}-\frac{1}{\log_4 100}+\frac{1}{\log_5 100}-\frac{1}{\log_{10} 100}+\frac{1}{\log_{20} 100}-\frac{1}{\log_{25} 100}+\frac{1}{\log_{50} 100}$$

$= \log_{100} 2 - \log_{100} 4 + \log_{100} 5 - \log_{100} 10 + \log_{100} 20 - \log_{100} 25 + \log_{100} 50$

$= \log_{100}\left(\frac{2}{4} \times \frac{5}{10} \times \frac{20}{25} \times 50\right)$

$= \log_{100} 10$

Using the relation $\log_{a^m} b = \frac{1}{m} \log_a b$

$\log_{100} 10 = \log_{10^2} 10 = \frac{1}{2} \log_{10} 10 = \frac{1}{2}$

Kopykitab