Exercise – 7.1

1. Calculate the mean for the following distribution:

x:	5	6	7	8	9
f:	4	8	14	11	3

Sol:

x	f	fx
5	4	20
6	8	48
7	14	98
8	11	88
9	3	27
	$N = 40$	$\sum fx = 281$

Mean $= \dfrac{\sum fx}{N}$

$= \dfrac{281}{4} = 7 \cdot 025$

2. Find the mean of the following data:

x:	19	21	23	25	27	29	31
f.	13	15	16	18	16	15	13

Sol:

x	f	fx
18	13	247
21	15	315
23	16	368
25	18	450
27	16	432
29	15	435
31	13	403
	$N = 106$	$\sum fx = 2620$

Mean $(\bar{x}) = \dfrac{\sum fx}{N} = \dfrac{2680}{106} = 25.$

Kopykitab
Same textbooks, klick away

3. If the mean of the following data is 20.6. Find the value of p.

x:	10	15	p	25	35
f:	3	10	25	7	5

Sol:

x	F	fx
10	3	30
5	10	150
P	25	25P
25	7	175
35	5	175
	$N = 90$	$\sum fx = 530 + 25P$

Given

$\Rightarrow Mean = 20 \cdot 6$

$\Rightarrow \frac{\sum Px}{N} = 20 \cdot 6$

$\Rightarrow \frac{530 + 25P}{50} = 20 \cdot 6$

$\Rightarrow 25P = 20 \cdot 6(50) - 530$

$\Rightarrow P = \frac{500}{25}$

$\Rightarrow P = 20.$

4. If the mean of the following data is 15, find p.

x:	5	10	15	20	25
f:	6	p	6	10	5

Sol:

x	F	fx
5	6	30
10	P	10P
15	6	90
20	10	200
25	5	125
	$N = P127$	$\sum fx = 10P + 445$

Given

Kopykitab
Same textbooks, klick away

$\Rightarrow Mean = 15$

$\Rightarrow \frac{\sum Px}{N} = 5$

$\Rightarrow \frac{109+445}{P+127} = 15$

$\Rightarrow 10P + 445 = 15P + 405$

$\Rightarrow 15P - 10P = 445 - 405$

$\Rightarrow 5P = 40$

$\Rightarrow P = \frac{40}{5}$

$\Rightarrow P = 8$

5. Find the value of p for the following distribution whose mean is 16.6

x:	8	12	15	p	20	25	30
f.	12	16	20	24	16	8	4

Sol:

x	f	fx
8	12	96
12	16	192
15	20	300
P	24	24P
20	16	220
25	8	200
30	4	420
	$N = 100$	$\sum fx = 24P + 1228$

Given

$\Rightarrow Mean = 16 \cdot 6$

$\Rightarrow \frac{54x}{N} = 16 \cdot 6$

$\Rightarrow \frac{24P + 1228}{100} = 16 \cdot 6$

$\Rightarrow 24P + 1228 = 1660$

$\Rightarrow 24P = 1660 - 1228$

$\Rightarrow P = \frac{432}{24}$

$\Rightarrow P = 18$

Kopykitab
Same textbooks, black away

6. Find the missing value of p for the following distribution whose mean is 12.58

x:	5	8	10	12	p	20	25
f.	2	5	8	22	7	4	2

Sol:

x	f	fx
5	2	10
8	5	40
10	8	80
12	22	264
P	7	70
20	24	480
25	2	50
	$N = 50$	$\sum fx = 524P + 7P$

Given

$\Rightarrow Mean = 12 = -8$

$\Rightarrow 5\frac{3}{N} = 12 \cdot 58$

$\Rightarrow \frac{528 + 7P}{50} = 12 \cdot 58$

$\Rightarrow 524 + 7P = 629$

$\Rightarrow 7P = 629 - 524$

$\Rightarrow 7P = 105$

$\Rightarrow P = \frac{105}{7}$

$\Rightarrow P = 15$

7. Find the missing frequency (p) for the following distribution whose mean is 7.68.

x:	3	5	7	9	11	13
f:	6	8	15	p	8	4

Sol:

x	f	fx
3	6	18
5	8	40
7	15	105
9	P	9P

Kopykitab
Same textbooks, klick away

11	8	18
13	4	52
	$N = P + 41$	$\sum fx = 9P = 303$

Given

$\Rightarrow Mean = 7 \cdot 68$

$\Rightarrow \frac{\sum fx}{N} = 68$

$\Rightarrow \frac{7P + 303}{P + 41} = 7 \cdot 68$

$\Rightarrow 9P + 303 = P(7 \cdot 68) + 314 \cdot 88$

$\Rightarrow 9P - 7 \cdot 68P = 314 \cdot 88 - 303$

$\Rightarrow 1 \cdot 32P = 11 \cdot 88$

$\Rightarrow P = \frac{11 \cdot 88}{1 \cdot 32}$

$\Rightarrow P = 9.$

8. Find the value of p, if the mean of the following distribution is 20.

x:	15	17	19	20 + p	23
f:	2	3	4	5p	6

Sol:

x	f	fx
15	2	30
17	3	51
19	4	76
20+P	5P	$100P+5P^2$
23	6	138
	$N = 5P + 15$	$\sum fx = 295 + 100P + 2P^2$

$\Rightarrow$ Given Mean $= 2n$

$\Rightarrow \frac{\sum fx}{N} = 20$

$\Rightarrow \frac{295 + 100P - 5P^2}{5 + 15} = 20$

$\Rightarrow 295 + 100P + 5P^2 = 100P + 300$

Kopykitab
Same textbooks, klick away

$\Rightarrow 5P^2 - 5 = 0$

$\Rightarrow 5\left(P^2 - 1\right) = 0$

$\Rightarrow P^2 - 1 = 0 \Rightarrow \left(P+1\right)\left(P-1\right) = 0$

$\Rightarrow p^2 = 1$

$\Rightarrow p = \pm 1$

If $P + 1 = 0$

$P = -1$ (Reject)

Or $P - 1 = 0$

$P = 1$

9. The following table gives the number of boys of a particular age in a class of 40 students. Calculate the mean age of the students

Age (in years):	15	16	17	18	19	20
No. of students:	3	8	10	10	5	4

Sol:

x	f	fx
15	3	45
16	8	128
17	10	170
18	10	180
19	5	95
20	4	80
	$\sum f = N = 40$	$\sum fx = 498$

Mean age $= \dfrac{\sum fx}{N}$

$= \dfrac{698}{40}$

$= 17 \cdot 45$ *years*

$\therefore$ Mean age $= 17 \cdot 45$ years

Kopykitab
Same textbooks, Wack away

10. Candidates of four schools appear in a mathematics test. The data were as follows:

Schools	No. of Candidates	Average Score
I	60	75
II	48	80
III	NA	55
IV	40	50

If the average score of the candidates of all the four schools is 66, find the number of candidates that appeared from school III.

Sol:

Let the number of candidates from school III = P

Schools	No of candidates N_i	Average scores (x_i)
I	60	75
II	48	80
III	P	55
IV	40	50

Given

Average score or all schools $= 66$.

$$\Rightarrow \frac{N_1\overline{x}_1 + N_2\overline{x}_2 + N_3\overline{x}_3 + N_4\overline{x}_4}{N_1 + N_2 + N_3 + N_4} = 66$$

$$\Rightarrow \frac{60\times 75 + 48\times 80 + P\times 55 + 40\times 50}{60 + 48 + P + 40} = 66$$

$$\Rightarrow \frac{4500 + 3340 + 55P + 2000}{148 + P} = 66$$

$$\Rightarrow 10340 + 55P = 66P + 9768$$

$$\Rightarrow 10340 - 9768 = 66P - 55P$$

$$\Rightarrow P = \frac{572}{11}$$

$$\Rightarrow P = 52.$$

11. Five coins were simultaneously tossed 1000 times and at each toss the number of heads were observed. The number of tosses during which 0, 1, 2, 3, 4 and 5 heads were obtained are shown in the table below. Find the mean number of heads per toss.

No. of heads per toss	No. of tosses
0	38
1	144
2	342
3	287
4	164

Kopykitab
Same textbooks, klick away

5	25
Total	1000

Sol:

No. of heads per toss	No. of tosses
0	38
1	144
2	342
3	287
4	164
5	25

No. of heads per toss	No. of tosses	fx
0	28	0
1	144	144
2	342	684
3	287	861
4	164	656
5	25	125

Mean number of heads per toss $= \frac{\Sigma fx}{N}$

$= \frac{2470}{1000}$

$= 2 \cdot 47$

Mean $= 2 \cdot 47$

12. Find the missing frequencies in the following frequency distribution if it is known that the mean of the distribution is 50.

X: 10 30 50 70 90

f: 17 f_1 32 f_2 19 Total 120.

Sol:

x	f	fx
10	17	170
30	f_1	$30 f_1$
50	32	1600
70	f_2	$70 f_2$
90	19	1710
	$N = 120$	$\sum fx = 30 f_1 + 70 f_2 + 3480.$

Given mean

Kopykitab Same textbooks, klick away

$$\frac{\Sigma fx}{N} = 50$$

$$\frac{30f_1 + 70f_2 + 3480}{120} = 50$$

$$30f_1 + 70f_2 + 3480 = 6000 \qquad \text{.....(i)}$$

Also,

$$\Sigma f = 120$$

$$17 + f_1 + 32 + f_2 + 19 = 120$$

$$f_1 + f_2 = 52$$

$$f_1 = 52 - f_2$$

Substituting value of f_1 in (i)

$$30(52 - f_2) + 70f_2 + 3480 = 6000 \Rightarrow 40f_2 = 960$$

$$\Rightarrow f_2 = 24$$

Hence $f_1 = 52 - 24 = 28 \qquad \therefore f_1 = 28; f_2 = 24$

13. The arithmetic mean of the following data is 14. Find the value of k

x_i:	5	10	15	20	25
f_i:	7	k	8	4	5.

Sol:

x	f	fx
10	17	170
30	f_1	$30f_1$
50	32	1600
70	f_2	$70f_2$
90	19	1710
	$N = 120$	$\sum fx = 30f_1 + 70f_2 + 3480.$

Given mean = 50

$$\frac{\Sigma fx}{N} = 50$$

$$\frac{30f_1 + 70f_2 + 3480}{120} = 50$$

$$30f_1 + 70f_2 + 3480 = 6000 \qquad \text{.....(i)}$$

Also,

Kopykitab
Same textbooks, klick away

$\Sigma f = 120$

$17 + f_1 + 32 + f_2 + 19 = 120$

$f_1 + f_2 = 52$

$f_1 = 52 - f_2$

Substituting value of f_1 in (i)

$30(52 - f_2) + 70 f_2 + 3480 = 6000 \Rightarrow 40 f_2 = 960$

$\Rightarrow f_2 = 24$

Hence $f_1 = 52 - 24 = 28$ $\quad \therefore f_1 = 28; f_2 = 24$

14. The arithmetic mean of the following data is 25, find the value of k.

x_i:	5	15	25	35	45
f_i:	3	k	3	6	2

Sol:

x	f	fx
5	3	15
15	K	15k
25	3	75
35	6	210
45	2	90
	$N = k + 14$	$\sum fx = 15k_1 390.$

$\Rightarrow$ Given mean $= 25$

$\Rightarrow \frac{\Sigma fx}{N} = 25$

$\Rightarrow \frac{1 + k + 390}{k + 14} = 25$

$\Rightarrow 15k + 390 = 25k + 350$

$\Rightarrow 25k - 15k = 40$

$\Rightarrow 10k = 40$

$\Rightarrow k = \frac{40}{10}$

$\Rightarrow k = 4.$

Kopykitab
Same textbooks, klick away

15. If the mean of the following data is 18.75. Find the value of p.

x_i:	10	15	p	25	30
f_i:	5	10	7	8	2

Sol:

x	f	fx
10	5	50
15	10	150
P	7	7P
25	8	200
30	2	60
	$N=32$	$\sum fx = 1P + 460.$

$\Rightarrow$ Given mean $= 18 \cdot 75$

$\Rightarrow \frac{\Sigma fx}{N} = 1 \cdot 75$

$\Rightarrow \frac{7P+460}{32} = 18 \cdot 75$

$\Rightarrow 7P + 460 = 600$

$\Rightarrow 7P = -460 + 600$

$\Rightarrow 7P = 140$

$\Rightarrow P = \frac{140}{7}$

$\Rightarrow P = 20$

Kopykitab
Same textbooks, klick away

Exercise – 7.2

1. The number of telephone calls received at an exchange per interval for 250 successive one-minute intervals are given in the following frequency table:

No. of calls(x):	0	1	2	3	4	5	6
No. of intervals (f):	15	24	29	46	54	43	39

Compute the mean number of calls per interval.

Sol:

Let be assumed mean $(A) = 3$

No. of calls (x_i)	No. of intervals (f_i)	$u_i = x; -A = x_i = 3$	$f_1 4;$
0	15	-3	-45
1	24	-2	-47

2	29	-1	-39
3	46	0	0
4	54		54
5	43	2	43(2) = 86
6	39	3	47
	$N = 250$		$\Sigma f_i u_i = 135$

Mean number of cells $= A + \frac{\Sigma f_i 4;}{N}$

$= 3 + \frac{135}{250}$

$= \frac{750 + 135}{250}$

$= \frac{885}{250}$

$= 3 \cdot 54$

2. Five coins were simultaneously tossed 1000 times, and at each toss the number of heads was observed. The number of tosses during which 0,1,2,3,4 and 5 heads were obtained are shown in the table below. Find the mean number of heads per toss

No. of heads per toss (x):	0	1	2	3	4	5
No. of tosses (f):	38	144	342	287	164	25

Sol:

Let the assumed mean $(A) = 2.$

No. of heads per toss (xi)	No. of intervals (f_i)	$u_i = A; -x$ $= A; -2$	$f_i 4;$
0	38	-2	-76
1	144	-1	+44
2	342	0	0
3	287	1	287
4	164	2	328
5	25	3	75
	$N = 1000$		$\Sigma f_i u_i = 470$

Mean number of per toss $= A + \frac{\Sigma f_i 4}{N}$

$= 2 + \frac{470}{1000}$

$= 2 + 0 \cdot 47$

$= 2 \cdot 47$

Moykitab
Same textbooks, Much away

3. The following table gives the number of branches and number of plants in the garden of a school.

No. of branches (x):	2	3	4	5	6
No. of plants (f):	49	43	57	38	13

Calculate the average number of branches per plant.

Sol:

Let the assumed mean $(A) = 4$.

No. of branches (xi)	No. of plants (f_i)	$u_i = x_i - A$ $= v_i - 4$	$f_i u_i$
2	49	-2	-98
3	43	-1	-43
4	57	0	0
5	28 + 10 = 38	1	28
6	13	2	85
	$N = 200$		$\Sigma f_i u_i = -77$

Average number of branches per plant $= A + \frac{\Sigma f_i u_i}{N}$

$= 4 + \frac{-77}{200}$

$= 4 - \frac{77}{200}$

$= \frac{800 - 77}{200}$

$= 3 \cdot 615$

$= 3 \cdot 62 (Approx)$.

4. The following table gives the number of children of 150 families in a village

No. of children (x):	0	1	2	3	4	5
No. of families (f):	10	21	55	42	15	7

Find the average number of children per family.

Sol:

Let the assumed mean $(A) = 2$

No. of children (x_i)	No of families (f_i)	$u_i = x_i - A$ $= x_i = 2$	$f_i u_i$
0	10	-2	-20
1	21	-1	-21
3	42	1	42
4	15	2	30
5	7	5	21

Kopykitab
Same textbooks, klick away

	$N = 20$		$\Sigma f_i u_i = 52$

$\therefore$ Average number of children for family $= A + \frac{\Sigma f_i u_i}{N}$

$= 2 + \frac{52}{150}$

$= \frac{300 + 52}{150}$

$= \frac{352}{150}$

$= 2 \cdot 35 (approx)$

5. The marks obtained out of 50, by 102 students in a Physics test are given in the frequency table below:

Marks(x):	15	20	22	24	25	30	33	38	45
Frequency (f):	5	8	11	20	23	18	13	3	1

Find the average number of marks.

Sol:

Let the assumed mean $(A) = 25$

Marks (x_i)	Frequency (f_i)	$u_i = x_i - A = x_i - 25$	$f_i u_i$
15	5	-10	-50
20	8	-5	-40
22	8	-3	-33
24	20	-1	-20
25	23	0	0
30	18	5	90
33	13	8	104
38	3	12	39
45	3	20	20
	$N = 122$		$\Sigma f_i u_i = 110$

Average number of marks $= A + \frac{\Sigma f_i u_i}{N}$

$= 25 + \frac{110}{102}$

$= \frac{2550 + 110}{102}$

$= \frac{2660}{102}$

$= 26 \cdot 08 (Approx)$

Kopykitab
Same textbooks, klick away

6. The number of students absent in a class were recorded every day for 120 days and the information is given in the following frequency table:

No. of students absent (x):	0	1	2	3	4	5	6	7
No. of days(f):	1	4	10	50	34	15	4	2

Find the mean number of students absent per day.

Sol:

Let the assumed mean $(A) = 3$

No. of students absent x_i	No. of days f_i	$u_i = x_i - A$ $= x_i = 3$	$f_i u_i$
3	1	-3	-3
1	4	-2	-8
2	10	-1	-10
3	50	0	-10
4	34	1	24
5	15	2	30
6	4	3	12
7	2	4	8
	$N = 120$		$\Sigma f_i u_i = 63$

Mean number of students absent per day $= A + \frac{\Sigma f_i u_i}{N}$

$$= 3 + \frac{63}{120}$$

$$= \frac{360 + 63}{120}$$

$$= \frac{423}{120}$$

$$= 2 \cdot 525$$

$$= 3 \cdot 53 (Approx)$$

7. In the first proof reading of a book containing 300 pages the following distribution of misprints was obtained:

No. of misprints per page (x):	0	1	2	3	4	5
No. of pages (f):	154	95	36	9	5	1

Find the average number of misprints per page.

Sol:

Let the assumed mean $(A) = 2$

No. of misprints per page (x_i)	No. of days (f_i)	$u_i = x_i - A$ $= x_i = 3$	$f_i u_i$

Kopykitab
Same textbooks, klick away

0	154	-2	-308
1	95	-1	-95
2	36	0	0
3	9	1	9
4	5	2	1
5	1	3	3
	$N = 300$		$\Sigma f_i u_i = -381$

Average number of mis prints per day $= A + \frac{f_i u_i}{N}$

$= 2 + \frac{381}{300}$

$= 2 - \frac{381}{300}$

$= \frac{600 - 381}{300}$

$= \frac{219}{300}$

$= 0 \cdot 73$

8. The following distribution gives the number of accidents met by 160 workers in a factory during a month.

No. of accidents (x):	0	1	2	3	4
No. of workers (f):	70	52	34	3	1

Find the average number of accidents per worker.

Sol:

Let the assumed mean $(A) = 2$

No. of Accidents	No. of workers (f_i)	$u_i = x_i - A$ $= x_i = 3$	$f_i u_i$
0	70	-2	-140
1	52	-1	-52
2	34	0	0
3	3	1	3
4	1	2	2
	$N = 100$		$\Sigma f_i u_i = -100$

Average no of accidents per day workers

Kopykitab
Same textbooks, klick away

$$= A = \frac{f_i u_i}{N}$$

$$= x + \frac{-187}{160}$$

$$= \frac{320 - 187}{160}$$

$$= \frac{133}{160}$$

$$= 0 \cdot 83$$

Kopykitab
Same textbooks, klick away

9. Find the mean from the following frequency distribution of marks at a test in statistics:

Marks(x):	5	10	15	20	25	30	35	40	45	50
No. of students (f):	15	50	80	76	72	45	39	9	8	6

Sol:

Let the assumed mean $(A) = 25$.

Marks (xi)	No. of students (f_i)	$u_i = x_i - A$ $= x_i - 25$	$f_1 u_i$
5	15	-20	-300
10	50	-15	-750
15	80	-10	-800
20	76	-5	-380
25	72	0	0
30	45	5	225
35	39	10	390
40	9	15	135
45	8	20	160
50	6	25	150
	$N = 400$		$\Sigma f_i u_i = -1170$

$$\text{Mean} = \frac{\Sigma f_i u_i}{N}$$

$$= 25 + \frac{-1170}{400}$$

$$= \frac{10000 - 1170}{490}$$

$$= 22 \cdot 075.$$

Exercise – 7.3

1. The following table gives the distribution of total household expenditure (in rupees) of manual workers in a city.

Expenditure (in rupees) (x)	Frequency (f_i)	Expenditure (in rupees) (x_1)	Frequency (f_i)
100 – 150	24	300 – 350	30
150 – 200	40	350 – 400	22
200 – 250	33	400 – 450	16
250 – 300	28	450 – 500	7

Find the average expenditure (in rupees) per household.

Sol:

Let the assumed mean $(A) = 275$.

Kopykitab
Same textbooks, klick away

Class interval	Mid value (x_i)	$d_i = x_i - 275$	$u_i = \frac{x_i - 275}{50}$	Frequency f_i	$f_i u_i$
100-150	125	-150	-3	24	-12
150-200	175	-100	-2	40	-80
200-250	225	-50	-1	33	-33
250-300	275	0	0	28	0
300-350	325	50	1	30	30
350-400	375	100	2	22	44
400-450	425	150	3	16	48
450-500	475	200	4	7	28
				$N = 200$	$\Sigma f_i u_i == -35$

We have

$A = 275, h = 50$

$$\text{Mean } = A + h \times \frac{\Sigma f_i u_i}{N}$$

$$= 275 + 50 \times \frac{-35}{200}$$

$$= 275 - 8 \cdot 75$$

$$= 266 \cdot 25$$

2. A survey was conducted by a group of students as a part of their environment awareness program, in which they collected the following data regarding the number of plants in 20 houses in a locality. Find the mean number of plants per house.

Number of plants:	0-2	2-4	4-6	6-8	8-10	10-12	12-14
Number of houses:	1	2	1	5	6	2	3

Which method did you use for finding the mean, and why?

Sol:

Let is find class marks (x_i) for each internal by using the relation

$$\text{Class mark } (x_i) = \frac{upper\ class\ \lim it + lower\ class\ \lim it}{2}$$

Now we may compute x_i *and* $f_i x_i$ as following

Number of plants	Number of house (f_i)	x_i	$f_i x_i$
$0-2$	1	1	$1 \times 1 = 1$
$2-4$	2	3	$2 \times 3 = 6$
$4-6$	1	5	$1 \times 5 = 5$
$6-8$	5	7	$5 \times 7 = 35$
$8-10$	6	9	$6 \times 9 = 54$
$10-12$	2	11	$2 \times 11 = 22$
$12-14$	3	13	$3 \times 13 = 39$
Total	20		162

Kopykitab
Same textbook, Black away

From the table we may observe that

$\Sigma f_i = 20$

$\Sigma f_i x_i = 162$

Mean $\bar{x} = \frac{\Sigma f_i x_i}{\Sigma f_i}$

$= \frac{162}{20} = 8 \cdot 1$

So mean number of plants per house is $8 \cdot 1$

We have used for the direct method values x_i *and* f_i are very small

3. Consider the following distribution of daily wages of 50 workers of a factory

Daily wages (in Rs). 100 - 120 120 - 140 140 - 160 160 - 180 180 - 200

Number of workers: 1 2 14 8 6 10

Find the mean daily wages of the workers of the factory by using an appropriate method.

Sol:

Let the assume mean $(A) = 150$

Class interval	Mid value x_i	$d_i = x_i - 150$	$u_i = \frac{x_i - 150}{20}$	Frequency f_i	$f_i u_i$
100-120	110	-40	-2	12	-24
120-140	130	-20	-1	14	-14
140-160	150	0	0	8	0
160-180	170	20	1	6	6
180-200	190	40	2	10	20
			$N = 50$	$\Sigma f_i u_i = -12$	

We have

$N = 50, h = 20$

Mean $= A + h \times \frac{\Sigma f_i u_i}{N}$

$= 150 + 2qr - \frac{12}{5d}$

$= 150 - \frac{24}{5}$

$= 150 - 4 \cdot 8$

$= 145 \cdot 2$

4. Thirty women were examined in a hospital by a doctor and the number of heart beats per minute recorded and summarized as follows. Find the mean heart beats per minute for these women, choosing a suitable method.

Number of heat 65 - 68 68 - 71 71 - 74 74 - 77 77 - 80 80 - 83 83 -86

Kopykitab Same textbooks, kitbook away

beats per minute:

Number of women: 2 4 3 8 7 4 2

Sol:

We may find class marks of each interval (x_i) by using the relation

$$x_i = \frac{Upper\ class\ \lim it + lower\ class\ \lim it}{2}$$

Class size of this data = 3

Now taking $75\cdot5$ as assumed mean (a) we

May calculate, $d_i, u_i, f_i u_i$ as following.

Number of heart beats per minute	Number of women (x_i)	x_i	$d_i = x_i - 75\cdot5$	$u_i = \frac{x_i - 755}{h}$	$f_i u_i$
$65-68$	2	$66\cdot5$	-9	-3	-6
$68-71$	9	$69\cdot5$	-6	-2	-8
$71-74$	3	$72\cdot5$	-3	-1	-3
$74-77$	8	$75\cdot5$	0	0	0
$75-80$	7	$78\cdot5$	3	1	7
$80-83$	4	$81\cdot5$	$2\times3\times6$	2	8
$83-86$	2	$84\cdot5$	9	3	6
	30				4

Now we may observe from table that $\Sigma f_i = 30; \Sigma f_i u_i = 4$

Mean $(\bar{x}) = 9r\left[\frac{\Sigma f_i u_i}{\Sigma f_i}\right]\times h = 75\cdot5 + \left(\frac{4}{30}\right)\times3$

$= 75\cdot5 + 0\cdot4 = 75\cdot9$

So mean hear beats per minute for those women are $75\cdot9$ beats per minute.

Find the mean of each of the following frequency distributions: (5 – 14)

5. Class interval: 0 - 6 6 - 12 12 - 18 18 - 24 24-30

Frequency: 6 8 10 9 7

Sol:

Let a assume mean be 15

Class interval	Mid-value x_i	$d_i = x_i - 15$	$u_i = \frac{x_i - 15}{6}$	f_i	$f_i u_i$
$0-6$	3	-12	-2	6	-12
$6-12$	9	-6	-1	2	-8
$12-18$	15	0	0	10	0
$18-24$	21	6	1	9	9
$24-30$	27	18	2	7	14
				$N = 40$	3

$A = 15, h = 5$

Mean $= A + h\frac{\Sigma f_i x_i}{N}$

$= 15 + 6 \times \frac{3}{40}$

$= 15 + 0 \cdot 45$

$= 15 + 0 \cdot 45$

$= 15 \cdot 45$

6. Class interval: 50 - 70 70 - 90 90 - 110 110 - 130 130 - 150 150 – 170

Frequency: 18 12 13 27 8 22

Sol:

Let the a assumed mean be 100

Class interval	Mid-value x_i	$d_i = x_i - 15$	$u_i = \frac{x_i - 15}{6}$	f_i	$f_i u_i$
$50-70$	60	-40	-2	18	-36
$70-90$	80	-20	-1	12	-12
$90-110$	100	0	0	10	0
$110-130$	120	20	1	27	27
$130-150$	140	65	3	22	66
					61

$A = 100, = 20$

Mean $= A + h\frac{\Sigma f_i u_i}{n}$

$= 100 + 20 \times \frac{61}{100}$

$= 100 + 12 \cdot 2$

$= 112 \cdot 2$

7. Class interval: 0-8 8- 16 16- 24 24-32 32-40

Frequency: 6 7 10 8 9

Sol:

Let the assumed mean $(A) = 20$

Class interval	Mid-value x_i	$d_i = x_i - 15$	$u_i = \frac{x_i - 15}{6}$	f_i	$f_i u_i$
$0-8$	4	-16	-2	6	-12
$8-16$	12	-8	-1	7	-17
$16-24$	20	0	0	10	0
$24-32$	28	8	8	8	8
$32-40$	36	16	2	9	18
				$N = 40$	$\Sigma f_i u_i = 7$

Kopykitab
Same textbooks, klick away

We have

$A = 20, N = 40$

Mean $A + hx\frac{\Sigma f_i u_i}{N}$

$= 20 + 8v\frac{7}{40}$

$= 20 + 1 \cdot 4$

$= 21 \cdot 4$

8. Class interval: 0-6 6- 12 12- 18 18-24 24-30

Frequency: 7 5 10 12 6

Sol:

Let the assume mean $(A) = 15$

Class interval	Mid-value x_i	$d_i = x_i - 15$	$u_i = \frac{x_i - 15}{6}$	Frequency f_i	$f_i u_i$
$0-6$	3	-12	-2	-1	-14
$6-12$	9	-6	-1	5	-5
$12-18$	15	0	0	10	0
$18-24$	21	6	1	12	12
$24-30$	27	12	2	6	12
				$N = 40$	$\Sigma f_i u_i = 5$

We have $A = 90$

$A = 15, h = 6$

Mean, $A + h \times \frac{\Sigma f_i u_i}{N}$

$= 15 + 6 \times \frac{5}{40}$

$= 15 + 0 \cdot 7$

$= 15 \cdot 75$

9. Class interval: 0- 10 10- 20 20-30 30-40 40-50

Frequency: 9 12 15 10 14

Sol:

Let the assumed mean $(A) = 25$

Class interval	Mid-value x_i	$d_i = x_i - 15$	$u_i = \frac{x_i - 15}{6}$	Frequency f_i	$f_i u_i$
$0-10$	5	-20	-2	9	-18
$10-20$	15	-10	-1	10	-12

Kopykitab Same textbooks, klick away

$20-30$	25	0	0	15	0
$30-40$	35	10	1	10	10
$40-50$	45	20	2	14	28
				$N=60$	$\Sigma f_i u_i = 8$

We have $A = 25, h = 10$

Mean $= A + h\dfrac{\Sigma f_i u_i}{N}$

$= 25 + 19 \times \dfrac{8}{60}$

$= 25 + \dfrac{8}{6}$

$= 25 + \dfrac{4}{3}$

$= 26 \cdot 333$

10. Class interval: 0-8 8- 16 16-24 24-32 32 -40

Frequency: 5 9 10 8 8

Sol:

Let the assumed mean $(A) = 20$

Class interval	Mid-value x_i	$d_i = x_i - 15$	$u_i = \dfrac{x_i - 15}{6}$	Frequency f_i	$f_i u_i$
$0-8$	4	-16	-2	5	-10
$8-6$	12	-8	-1	9	-9
$16-24$	20	0	0	10	0
$24-32$	28	8	1	8	8
$32-40$	36	16	2	8	16
				$N=40$	$\Sigma f_i u_i = 5$

We have

$A = 20, h - 18$

Mean $= A + h \times \dfrac{\Sigma f_i u_i}{N}$

$= 20 + 8 \times \dfrac{5}{40}$

$= 20 + 1$

$= 21$

11. Class interval: 0-8 8- 16 16- 24 24-32 32-40

Frequency: 5 6 4 3 2

Sol:

Kopykitab Same textbooks Wick away

Let the assumed $(A) = 20$.

Class interval	Mid-value x_i	$d_i = x_i - 15$	$u_i = \frac{x_i - 15}{6}$	Frequency f_i	$f_i u_i$
$0-8$	4	-16	5	-2	-10
$8-16$	12	-8	6	-1	-6
$16-24$	20	0	4	0	0
$24-32$	28	8	3	1	3
$32-40$	36	16	2	8	4
				$N = 20$	$\Sigma f_i u_i = -9$

We have

$A = 20, h - 18$

Mean $= A + h \times \frac{\Sigma f_i u_i}{N}$

$= 20 + 8 \times \frac{-9}{20}$

$= 20 - 3 \cdot 6$

$= 16 \cdot 4$

12. Class interval: 10-30 30-50 50-70 70-90 90-110 110- 130

Frequency: 5 8 12 20 3 2

Sol:

Let the assume mean $(A) = 60$

Class interval	Mid-value x_i	$d_i = x_i - 15$	$u_i = \frac{x_i - 15}{6}$	Frequency f_i	$f_i u_i$
$10-30$	20	-40	-2	5	-10
$30-50$	40	-20	-1	8	-8
$50-70$	60	0	0	12	0
$70-90$	80	20	1	20	20
$90-110$	100	40	2	3	6
$110-130$	120	60	3	2	6
				$N = 50$	$\Sigma f_i u_i = 14$

We have

$A = 60, h = 25$

Mean $= A + h \times \frac{\Sigma f_i u_i}{N}$

$= 60 + 20 \times \frac{14}{50}$

$= 60 + 5 \cdot 6$

$= 65 \cdot 6$

Kopykitab
Same textbooks, kitch away

13. Class interval: 25-35 35-45 45-55 55 - 65 65 – 75

Frequency: 6 10 8 12 4

Sol:

Let the assume mean $(A) = 50$

Class interval	Mid-value x_i	$d_i = x_i - 15$	$u_i = \frac{x_i - 15}{6}$	Frequency f_i	$f_i u_i$
$25-35$	30	-20	-2	6	-12
$35-45$	40	-10	-1	10	-10
$45-55$	50	0	0	8	0
$55-65$	60	10	0	12	12
$65-75$	70	20	0	4	8
				$N = 40$	$\Sigma f_i u_i = -2$

We have

$A = 50, h = 10$

Mean $= A + h\frac{\Sigma f_i u_i}{N}$

$= 50 + 14\left(\frac{-2}{4b}\right)$

$= 50 - 0 \cdot 5$

$= 49 \cdot 5$

14. Classes: 25 -29 30-34 35-39 40-44 45-49 50-54 55-59

Frequency: 14 22 16 6 5 3 4

Sol:

Let the assume mean $(A) = 42$

Class interval	Mid-value x_i	$d_i = x_i - 15$	$u_i = \frac{x_i - 15}{6}$	Frequency f_i	$f_i u_i$
$25-29$	27	-15	-3	14	-42
$30-34$	32	-10	-2	22	-44
$35-39$	37	-5	-1	16	-16
$40-44$	42	0	0	0	0
$45-49$	47	5	1	5	5
$50-54$	52	10	2	3	6
$55-59$	57	15	3	4	12
				$N = 10$	$\Sigma f_i u_i = -79$

We have

$A - 42, h = 5$

Mean $= A + h \times \frac{\Sigma f_i u_i}{N}$

Kopykitab
Same textbooks, klick away

$$= 42 + 5x\frac{-79}{70}$$

$$= 42 - \frac{5 \times 79}{70}$$

$$= 42 - \frac{79}{14}$$

$$= \frac{588 - 79}{14}$$

$$= 36 \cdot 357$$

15. For the following distribution, calculate mean using all suitable methods:

Size of item:	1 -4	4-9	9- 16	16-27
Frequency:	6	12	26	20

Sol:

By direct method

Class interval	Mid-value	Frequency f_i	$f_i u_i$
$1-4$	$2 \cdot 5$	6	15
$4-9$	$6 \cdot 5$	12	18
$9-16$	$12 \cdot 5$	26	325
$16-27$	$21 \cdot 5$	20	430
		$N = 64$	$\Sigma f_i u_i = 848$

$$\text{Mean} = \frac{\Sigma f_i x_i}{N} + A$$

$$= \frac{848}{64}$$

$$= 13 \cdot 25$$

By assuming mean method

Let the assumed mean $(A) = 65$

Class interval	Mid-value (x_i)	$l_5 = x; -A$ $= x_i - 65$	Frequency (f_i)	$f_i u_i$
$1-4$	$2 \cdot 5$	-4	6	-24
$4-9$	$6 \cdot 5$	0	12	0
$9-16$	$12 \cdot 5$	6	26	156
$16-27$	$21 \cdot 5$	15	20	300
			$N = 64$	$\Sigma f_i u_i = 432$

$$\text{Mean } = A + \frac{\Sigma f_i u_i}{N}$$

$$= 6 \cdot 5 + \frac{432}{64}$$

Kopykitab
Same textbooks, klick away

$= 6 \cdot 5 + \frac{432}{64}$

$= 13 \cdot 25$

16. The weekly observations on cost of living index in a certain city for the year 2004 - 2005 are given below. Compute the weekly cost of living index.

Cost of living Index	Number of Students	Cost of living Index	Number of Students
1400 – 1500	5	1700 – 1800	9
1500 – 1600	10	1800 – 1900	6
1600 – 1700	20	1900 – 2000	2

Sol:

Let the assume mean $(A) = 1650$

Class interval	Mid-value x_i	$d_i = x_i - A$ $= x_i - 1650$	$u_i = \frac{x_i - 15}{6}$	Frequency f_i	$f_i u_i$
1400-1500	1450	-200	-2	5	-10
1500-1600	1550	-100	-1	0	-10
1600-1700	1650	0	0	20	0
1700-1800	1750	100	1	9	9
1800-1900	1950	300	3	2	6
				$N = 52$	$\Sigma f_i u_i = 7$

We have

$A = 16, h = 100$

Mean $= A + h \times \frac{\Sigma f_i u_i}{N}$

$= 1650 + 100 \times \frac{175}{13}$

$= \frac{21450 + 175}{13}$

$= \frac{21625}{13}$

$= 1663 \cdot 46$

17. The following table shows the marks scored by 140 students in an examination of a certain paper:

Marks:	0- 10	10-20	20-30	30-40	40-50
Number of students:	20	24	40	36	20

Calculate the average marks by using all the three methods: direct method, assumed mean deviation and shortcut method.

Kopykitab
Same textbooks, klick away

Sol:

Direct method

Class interval	Mid-value	Frequency f_i	$f_i u_i$
0-10	5	20	100
10-20	15	20	350
20-30	25	40	1000
30-40	35	30	1260
40-50	45	20	900
		$N = 140$	8620

$$\text{Mean} = \frac{\Sigma f_i x_i}{N}$$

$$= \frac{3650}{140}$$

$$= 25 \cdot 857$$

Assume mean method : Let the assumed mean $= 25$

$$\text{Mean } = A + \frac{\Sigma f_i u_i}{N}$$

Class interval	Mid-value	$u; = x_i - A$	f	$f_i u_i$
0-10	5	-20	20	-400
10-20	15	-10	24	-240
20-30	25=A	0	40	0
30-40	35	10	36	360
40-50	45	20	20	400
			$N = 145$	120

$$\text{Mean } = A + \frac{\Sigma f_i u_i}{N}$$

$$= 25 + \frac{120}{145}$$

$$= 25 + 0 \cdot 867$$

$$= 25 \cdot 857$$

Step deviation method

Let the assumed mean $(A) = 25$

Class interval	Mid-value x_i	$d_i = x_i - A$ $= x_i - 25$	$u_i = \frac{x_i - 25}{10}$	Frequency f_i	$f_i u_i$
0-10	5	-20	-2	20	-40
10-20	15	-10	-1	24	-24
20-30	25	0	0	40	0
30-40	35	10	1	36	36
40-50	45	20	2	20	40

Kopykitab
Same textbooks, klick away

				$N=140$	$\Sigma f_i u_i = 12$

Mean $= A + \frac{\Sigma f_i u_i}{N} \times h$

$= 25 + \frac{120}{140} \times 10 = 25 + 0 \cdot 857$

$= 25 \cdot 857$

18. The mean of the following frequency distribution is 62.8 and the sum of all the frequencies is 50. Compute the missing frequency f_1 and f_2.

Class:	0 - 20	20 - 40	40 - 60	60 - 80	80 - 100	100 – 120
Frequency:	5	f_1	10	f_2	7	8

Sol:

Class interval	Mid-value	Frequency f_i	$f_i u_i$
0-20	10	5	50
20-40	30	f_1 20	30 f_1
40-60	50	10=10	500
60-80	70	f_2	70 f_2
80-100	90	7	630
100-120	110	8	880
		$N=50$	$\Sigma f_i u_i = 30 f_1 + 70 f_2 + 3060$

Given

Sum of frequency $= 50$

$\Rightarrow 5 + f_1 + 50 \cdot f_2 + 7 + 8 = 50$

$\Rightarrow f_1 + f_2 = 50 - 5 - 10 - 7 - 8$

$\Rightarrow f_1 + f_2 = 20$

$\Rightarrow 3f_1 + 3f_2 = 60$ .....(1) $[multiply\ it\ by\ '3']$

And mean $= 62 \cdot 8$

$\Rightarrow \frac{\Sigma f_i x_i}{N} = 628$

$\Rightarrow \frac{30 f_1 + 70 f_2 + 2060}{50} = 62 \cdot 8$

$\Rightarrow 30 f_1 + 70 f_2 = 3140 - 2060$

$\Rightarrow 30 f_1 + 70 f_2 = 1080$

$\Rightarrow 3f_1 + 7f_2 = 108$ .....(2) $(Divide\ it\ by\ 10)$

Subtract equation (1) from equation (2)

$\Rightarrow 3f_1 + 7f_2 - 3f_1 = 3f_2 = 108 - 60$

Kopykitab Same textbooks, book away

$\Rightarrow 4f_2 = 48$

$\Rightarrow f_2 = 12$

Put value of f_2 in equation (1)

$\Rightarrow 3f_1 + 3\times 12 = 60$

$\Rightarrow 3f_1 = 60 - 36 = 24$

$\Rightarrow f_1 = \frac{24}{3} = 8$

$f_1 = 8 \; and \; f_2 = 12$

19. The following distribution shows the daily pocket allowance given to the children of a multistorey building. The average pocket allowance is Rs 18.00. Find out the missing frequency.

Class interval:	11-13	13-15	15-17	17-19	19-21	21-23	23-25
Frequency:	7	6	9	13	-	5	4

Sol:

Given mean = 18, let missing frequency be v

Class interval	Mid-value	Frequency f_i	$f_i u_i$
11-13	12	7	84
13-15	14	6	88
15-17	16	9	144
17-19	18	13	234
19-21	20	x	$20x$
21-23	22	5	110
23-25	14	4	56
		$N = 44 + v$	$752+20x$

Mean $= \frac{\Sigma f_i x_i}{N}$

$1- = \frac{752 + 20x}{44 + x}$

$792 + 18x = 752 + 20x$

$2x = 40$

$x = 20$

20. If the mean of the following distribution is 27, find the value of p.

Class:	0 - 10	10 - 20	20 - 30	30 - 40	40-50
Frequency:	8	p	12	13	10

Sol:

Class interval	Mid-value	Frequency f_i	$f_i u_i$

Kopykitab Same textbooks, klick away

	(x_i)		
0-10	5	8	40
10-20	15	P	152
20-30	25	12	300
30-40	35	13	455
40-50	45	16	450
		$N = 43 + P$	$\Sigma f_i x_i = 1245 + 15P$

Given

Mean = 27

$$\Rightarrow \frac{\Sigma f_i x_i}{N} = 27$$

$$\Rightarrow \frac{1245 + 15P}{43 + P} = 27$$

$$\Rightarrow 1245 + 15P = 1245 - 161 + 27P$$

$$\Rightarrow 27P - 15P = 1245 - 1161$$

$$\Rightarrow 12P = 84$$

$$\Rightarrow P = \frac{84}{12} = 7$$

21. In a retail market, fruit vendors were selling mangoes kept in packing boxes. These boxes contained varying number of mangoes. The following was the distribution of mangoes according to the number of boxes.

Number of mangoes: 50 - 52 53 - 55 56 - 58 59 - 61 62 -64

Number of boxes: 15 110 135 115 25

Find the mean number of mangoes kept in a packing box. Which method of finding the mean did you choose?

Sol:

Number of mangoes	Number of boxes (f_i)
50-52	15
53-55	110
56-58	135
59-61	115
62-64	25

We may observe that class internals are not continuous

There is a gap between two class intervals. So we have to add $\frac{1}{2}$ from lower class limit of each interval and class mark (xi) may be obtained by using the relation

$$x_i \frac{Upper\ class\ \lim it + lower\ class\ \lim it}{2}$$

Class size (h) of this data = 3

Now, taking 57 as assumed mean (a) we may calculate

d_i, u_i, f_i, u_i as follows.

Class interval	f_i	x_i	$d_i = 4 - 57$	$u_i = \frac{x; -57}{h}$	$f_i u_i$
$49 \cdot 5 - 52 \cdot 5$	15	51	-6	-2	-30
$52 \cdot 5 - 56 \cdot 5$	110	54	-3	-1	-110
$55 \cdot 5 - 58 \cdot 5$	135	57	0	0	0
$58 \cdot 5 - 61 \cdot 5$	115	60	3	1	115
$61 \cdot 5 - 64 \cdot 5$	25	63	6	2	50
Total	400				-25

Now, we have

$\Sigma f_i = 400$

$\Sigma f_i u_i = 25$

Mean $= 4 + + = \left(\frac{\Sigma f_i u_i}{\Sigma f_i} \right) \times h$

$= 57 + \left(\frac{45}{400} \right) \times 3$

$= 57 + \frac{3}{16}$

$= 57 + 0 \cdot 1875$

$= 57 - 1875$

$= 57 \cdot 19$

Clearly mean number of mangoes kept in packing box is $57 \cdot 19$

22. The table below shows the daily expenditure on food of 25 households in a locality

Daily expenditure (in Rs):	100 - 150	150 - 200	200 - 250	250 - 300	300 -350
Number of households:	4	5	12	2	2

Find the mean daily expenditure on food by a suitable method.

Sol:

We may calculate class mark (x_i) for each interval by using the relation

$$x_1 = \frac{Upper\ class\ \lim it + lower\ class\ \lim it}{2}$$

Class size $= 50$

Now, taking 225 as assumed mean can we may calculated d_i, u_i, f_i, u_i as follows

Daily expenditure (in Rs)	f_i	x_i	$d_i = x_i - 225$	$u_i = \frac{x_i - 225}{h}.$	$f_i u_i$
100-150	4	125	-100	-2	-8
150-200	5	175	-50	-1	-5
200-250	12	225	0	0	0
250-300	2	275	50	1	2

Kopykitab
Same textbooks, klick away

300-350	2	325	100	2	4
					-7

Now we may observe that

$\Sigma f_i = 25$

$\Sigma f_i x_i == -7$

Mean $(\bar{x}) = a + \left(\frac{\Sigma f_i u_i}{\Sigma f}\right) \times h$

$= 225 + \left(\frac{-7}{25}\right) \times 50$

$= 225 - 14 = 211$

So, mean daily expenditure on food is RS 211

23. To find out the concentration of SO2 in the air (in parts per million, i.e., ppm), the data was collected for 30 localities in a certain city and is presented below:

Concentration of SO_2 (in ppm)	Frequency
0.00-0.04	4
0.04-0.08	9
0.08-0.12	9
0.12-0.16	2
0.16-0.20	4
0.20-0.24	2

Find the mean concentration of SO2 in the air.

Sol:

We may find a class marks for each interval by using the relation

$x = \frac{Upper\ class\ \lim it + Lower\ class\ \lim it}{2}$

Class size of this data $= 0 \cdot 04$

Now, taking $0 \cdot 14$ assumed mean can we use may calculated d,u,fu as following

Concentration SO_2 (in ppm)	Frequency	Class interval (x_i)	$u_i = x_i == -044$	v_i	$f_i u_i$
$0 \cdot 00 - 0 \cdot 04$	4	$0 \cdot 02$	$-0 \cdot 12$	-3	-112
$0 \cdot 04 - 0 \cdot 08$	9	$0 \cdot 06$	$-0 \cdot 08$	-2	-8
$0 \cdot 08 - 0 \cdot 12$	1	$0 \cdot 10$	$-0 \cdot 04$	-1	-9
$0 \cdot 12 - 0 \cdot 12$	2	$0 \cdot 14$	0	0	0
$0 \cdot 16 - 0 \cdot 20$	4	$0 \cdot 18$	$0 \cdot 04$	1	7
$0 \cdot 20 - 0 \cdot 24$	2	$0 \cdot 22$	$0 \cdot 08$	2	4
Total	30				-31

From the table we may observe that

$\Sigma f_i = 30$

Kitab Same textbooks, klick away

$\Sigma f_i u_i = -31$

Mean $\bar{x} = 9 + \left(\frac{\Sigma f_i u_i}{\Sigma f_i}\right) \times h$

$= 0 \cdot 14 + \left(\frac{+31}{30}\right)(0 \cdot 04)$

$= 0 \cdot 14 - 0 \cdot 04133$

$= 0 \cdot 099 PPm$

So, mean concentration of SO_2 in the air is $0 \cdot 099 PPm$

24. A class teacher has the following absentee record of 40 students of a class for the whole term. Find the mean number of days a student was absent.

Number of days:	0 - 6	6 - 10	10 - 14	14 - 20	20 -28	28 - 38	38 - 40
Number of students:	11	10	7	4	4	3	1

Sol:

We may find class mark of each interval by using the relation

$$x_i = \frac{Upper\ class\ \lim it + Lower\ class\ \lim it}{2}$$

Now, taking 16 as assumed mean (a) we may

Calculate d and $f_i d_i$ as follows

Number of days	Number of students f_i	x_i	$a = x_i + f_i$	$f_i d_i$
$0-6$	11	3	-13	-143
6-10	10	8	-8	-280
10-14	7	12	-4	-28
14-20	7	16	0	0
20-28	8	24	8	32
28-36	3	33	17	51
30-40	1	39	23	23
Total	70			-145

Now we may observe that

$\Sigma f_i = 40$

$\Sigma f_i d_i = -145$

Mean $(\bar{x}) = a + \left(\frac{\Sigma f_i d_i}{\Sigma f_i}\right)$

$= 16 + \left(\frac{-145}{40}\right) = 16 - 3 \cdot 623$

$= 12 \cdot 38$

So, mean number of days is 12, 38 days for which student was absent

Kopykitab
Same textbooks, klick away

25. The following table gives the literacy rate (in percentage) of 35 cities. Find the mean literacy rate.

Literacy rate (in %):	45 - 55	55 - 65	65 - 75	75 - 85	85 -95
Number of cities:	3	10	11	8	3

Sol:

We may find class marks by using the relation

$$x_i = \frac{Upper\ class\ \lim it + Lower\ class\ \lim it}{2}$$

Class size (h) for this data = 10

Now taking 70 as assumed mean (a) wrong

Calculate d_i, u_i and f_i, u_i as follows

Library rate $(in\ r_i)$	Number of cities (f_i)	x_i	$d_i = x_i 30$	$x_i = \frac{d_i}{10}$	$f_i u_i$
45-55	3	10	-20	-2	-6
55-65	10	60	-10	-1	-10
65-75	11	70	0	0	0
75-85	8	80	10	1	8
85-95	3	90	20	2	6
Total	35				-2

Now we may observe that

$\Sigma f_i = 35$

$\Sigma f_i u_i = -2$

Mean $(\bar{x}) = a + \left(\frac{\Sigma f_i u_i}{\Sigma u_i}\right) \times h$

$= 70 + \left(\frac{-2}{35}\right) 10$

$= 70 \frac{-4}{7}$

$= 70 - 0 \cdot 57 = 69 \cdot 43$

So, mean literacy rate is $69 \cdot 437$.

Kopykitab
Same textbooks, klick away

Exercise – 7.4

1. Following are the lives in hours of 15 pieces of the components of aircraft engine. Find the median:

715, 724, 725, 710, 729, 745, 694, 699, 696, 712, 734, 728, 716, 705, 719.

Sol:

Lives in hours of is pieces are

= 715, 724, 725, 710, 729, 745, 694, 699, 696, 712, 734, 728, 719, 705, 705, 719.

Arrange the above data in a sending order

694, 696, 699, 705, 710, 712, 715, 716, 719, 721, 725, 728, 729, 734, 745

$N = 15(odd)$

Median $= \left(\frac{N+1}{2}\right)^{th} term$

$= \left(\frac{15+1}{2}\right)^{th} term$

$= 8^{th} term$

$= 716$

2. The following is the distribution of height of students of a certain class in a certain city:

Height (in cm):	160 - 162	163 - 165	166 - 168	169 - 171	172 -174
No. of students:	15	118	142	127	18

Find the median height.

Sol:

Class interval (inclusive)	Class interval (inclusive)	Class interval Frequency	Cumulative frequency
160-162	$159.2 - 162 \cdot 5$	15	15
163-164	$162 \cdot 5 - 165 \cdot 5$	118	133 (F)
166-168	$165 \cdot 5 - 168 \cdot 5$	142(f)	275
169-171	$168 \cdot 5 - 168 \cdot 5$	127	402
$172 - 174$	$171 \cdot 5 - 174 \cdot 5$	18	420
		$N = 420$	

We have

$N = 420$

$\frac{N}{2} = \frac{420}{2} = 210$

The cumulative frequency just greater than $\frac{N}{2}$ is 275 then $165 \cdot 5 - 168 \cdot 5$ is the median class such, that

Kopykitab
Same textbooks, klick away

$l = 165\cdot5, f = 142, F = 133 \; and \; h = 168\cdot5 - 105\cdot5 = 3$

$$\text{Mean } = l + \frac{\frac{N}{2} - F}{f} \times h$$

$$= 165\cdot5 + \frac{10\times2}{142} = 10$$

$$= 165\cdot7 + \frac{17\times4}{142}$$

$$= 65\cdot5 + 1\cdot63$$

$$= 168\cdot13$$

3. Following is the distribution of I.Q. of loo students. Find the median I.Q.

I.Q.:	55-64	65-74	75-84	85-94	95-104	105-114	115-124	125-134	135-144
No of Students:	1	2	9	22	33	22	8	2	1

Sol:

Class interval (inclusive)	Class interval (exclusive)	Frequency	Cumulative frequency
55-64	$54\cdot5 - 64\cdot5$	1	1
65-74	$64\cdot5 - 74\cdot5$	2	3
75-84	$74\cdot5 - 84\cdot5$	9	12
85-94	$84\cdot5 - 94\cdot5$	22	34(f)
95-104	$94\cdot5 - 104\cdot5$	33(f)	37
105-114	$104\cdot5 - 114\cdot5$	22	89
115-124	$114\cdot5 - 124\cdot5$	8	97
125-134	$124\cdot5 - 134\cdot5$	2	99
135-144	$134\cdot5 - 1343$	1	100
		$N = 100$	

We have

$N = 100$

$$\frac{N}{2} = \frac{100}{2} = 50$$

The cumulative frequency just greater than $\frac{N}{2}$ is 67 then the median class is

$94\cdot5 - 104\cdot5 - 94\cdot5 = 10$

$$\text{Mean } = l + \frac{\frac{N}{2} - F}{f} \times h$$

$$= 94\cdot5 + \frac{50-34}{33} \times 10$$

Kopykitab
Same textbooks, klick away

$= 94 \cdot 5 + \frac{16 \times 10}{33} = 94 \cdot 5 + 4 \cdot 88 = 99 \cdot 35$

4. Calculate the median from the following data:

Rent (in Rs.):	15-25	25-35	35-45	45-55	55-65	65-75	75-85	85-95
No. of Houses:	8	10	15	25	40	20	15	7

Sol:

Class interval	Frequency	Cumulative frequency
15-25	8	8
25-35	10	18
35-45	15	33(f)
45-55	25	58(f)
55-65	40(f)	28
65-75	20	38
75-85	15	183
85-95	9	140
	$N = 110$	

We have $N = 140$

$\frac{N}{2} = \frac{140}{2} = 3$

The cumulative frequency just greater than Σ is 98 then media class is 55-65 such that $l = 55, f = 40, f = 58, h = 65 - 55 = 10$

Median $= l + \frac{\frac{N}{2} - f}{f} \times h$

$= 55 + \frac{\frac{70-78}{40}}{1} \times 10$

$= 55 + \frac{12 \times 10}{40}$

$= 55 + 3$

$= 58$

$\therefore$ Median = 58

5. Calculate the median from the following data:

Marks below:	10	20	30	40	50	60	70	80
No. of students:	15	35	60	84	96	127	198	250

Sol:

Marks below	No of students	Class interval	Frequency	Cumulative frequency

Kopykitab
Same textbooks, Klick away

10	15	0-10	15	15
20	35	10-20	20	35
30	60	20-30	25	60
40	84	30-40	24	84
50	96	40-50	12	96(f)
60	127	50-60	37(f)	127
70	198	60-70	71	198
80	250	70-8	52	250
			$N = 250$	

We have $N = 250$

$$\frac{N}{2} = \frac{250}{2} = 12$$

The cumulative frequency just greater than $\frac{N}{2}$ is 127 then median class is 50-60 such that

$l = 50, f = 31, F = 96, h = 60 - 50 - 10$

$$\text{Median } = L + \frac{\frac{N}{2} - F}{f} \times h$$

$$= 50 + \frac{125 - 96}{31} \times 10$$

$$= 50 + \frac{29 \times 10}{31}$$

$$= \frac{155 + 290}{31}$$

$$= \frac{445}{31}$$

$$= 59 \cdot 35$$

6. An incomplete distribution is given as follows:

Variable:	0 - 10	10 - 20	20 - 30	30 - 40	40 – 50	50 - 60	60 - 70
Frequency:	10	20	?	40	?	25	15

You are given that the median value is 35 and the sum of all the frequencies is 170. Using the median formula, fill up the missing frequencies.

Sol:

Class interval	Frequency	Cumulative frequency
0-10	10	10
10-20	20	30
20-30	f_1	$30 + f_i(F)$

Kopykitab
Same textbooks, klick away

30-40	40(F)	$70+f_1$
40-50	f_2	$70+f_1+f_2$
50-60	25	$95+f_1+f_2$
60-70	15	$40+f_1+f_2$
	$N=170$	

Given median $=35$

The median class $=30-40$

$l=30, h=40-30=10, f=40, F=30+f_1$

Median $l+\dfrac{\frac{N}{2}-F}{F}\times h$

$35=30+\dfrac{85-(30+f_1)}{40}\times 10$

$\Rightarrow 5=\dfrac{55-f_1}{4}$

$\Rightarrow F_1=55-20=25$

Given

Sum of frequencies = 170

$\Rightarrow 10+20+f_1+40+f_2+25+15=170$

$\Rightarrow 10+20+35+40+f_2+25+15=170$

$\Rightarrow f_2=170-145$

$\Rightarrow f_2=25$

$\therefore f_1=35$ *and* $f_2=25$

7. Calculate the missing frequency from the following distribution, it being given that the median of the distribution is 24.

Age in years:	0 - 10	10 - 20	20 - 30	30 - 40	40-50
No. of persons:	5	25	?	18	7

Sol:

Class interval	Frequency	Cumulative frequency
0-10	5	5
10-20	25	30(F)
20-30	x(f)	$30+x$
30-40	18	$48+x$
40-50	7	$55+x$
	$N=170$	

Given

Median = 24

Then median class $=20-30$

Kopykitab
Same textbooks, klick away

$l = 20, h = 30 - 20, F = 30$

$$\text{Median } = l + \frac{\frac{N}{2} - f}{f} h$$

$$\Rightarrow 24 \cdot 20 + \frac{\frac{55+x}{2} - 30}{x} \times 30$$

$$\Rightarrow 4x = 20\left(\frac{55+x}{2} - 30\right) \times 10$$

$\Rightarrow 4x = 275 + 5v - 300$

$\Rightarrow 4x - 5x = -25$

$\Rightarrow -x = -25$

$\Rightarrow x - 25$

$\therefore$ Missing frequency $= 25$

8. Find the missing frequencies and the median for the following distribution if the mean is 1.46.

No. of accidents:	0	1	2	3	4	5	Total
Frequency (No. of days):	46	?	?	25	10	5	200

Sol:

No. of accidents (x)	No. of days (f)	fx
0	46	0
1	x	x
2	y	$2y$
3	2s	75
4	10	40
5	5	25
	$N = 200$	$\Sigma f_i x_i = x + 2y + 140$

Given, $N = 200$

$\Rightarrow 46 + x + y + 25 + 10 + 5 + 5 = 2n$

$\Rightarrow x + y = 200 - 46 - 25 - 10 - 0$

$\Rightarrow x + y = 114 \qquad ....(i)$

And mean $= 1 \cdot 46$

Kopykitab Same textbooks, klick away!

$\Rightarrow \frac{\Sigma fx}{N} = 1.46$

$\Rightarrow \frac{x+2y+140}{200} = 1 \cdot 46$

$\Rightarrow x+2y+140 = 292$

$\Rightarrow x+2y = 292+40$

$\Rightarrow x+2y = 152 \qquad .....(2)$

Subtract equation (1) from equation (2)

$\Rightarrow x+2y-x-y = 152--114$

$\Rightarrow y = 38$

Put the value of y in (1), we have $x = 114-38 = 76$

No. of accidents	No. of days	Cumulative frequency
0	46	46
1	76	122
2	38	160
3	25	185
4	10	195
5	5	200
	$N = 200$	

We have

$N = 200$

$\frac{N}{2} = \frac{200}{2} = 100$

The cumulative frequency just more than $\frac{N}{2}$ is 122 then the median is 1.

9. An incomplete distribution is given below:

Variable:	10-20	20-30	30-40	40-50	50-60	60-70	70-80
Frequency:	12	30	-	65	-	25	18

You are given that the median value is 46 and the total number of items is 230.

(i) Using the median formula fill up missing frequencies.

(ii) Calculate the AM of the completed distribution.

Sol:

(i)

Class interval	Frequency	Cumulative frequency
10-20	12	12
20-30	30	42

Kopykitab
Same textbooks, klick away

30-40	x	$42+x(F)$
40-50	65(f)	$1107+x$
50-60	y	$107+x+y$
60-70	25	$132x+x+y$
70-80	18	$150+x+y$
	$N=200$	

Given median $=46$

Then, median as $=40-50$

$\therefore l=40, h=50-40=10, f=65, F=42+x$

$$\therefore \text{median } = l+\frac{\frac{N}{2}-F}{f}\times h$$

$$\Rightarrow 46=40+\frac{115-(42+x)}{65}\times 10$$

$$\Rightarrow \frac{6\times 65}{10}=73-x$$

$\Rightarrow 39=73-x$

$\Rightarrow x=73-39$

$\Rightarrow x=34$

Given $N=230$

$=12+30+34+65+y+25+18=230$

$\Rightarrow 184+y=230$

$\Rightarrow y=230-184=46$

(ii)

Class interval	Mid value	Frequency	fx
10-20	15	12	180
20-30	25	30	750
30-40	*35*	*34*	1190
40-50	45	65	2925
50-60	*55*	*46*	2530
60-70	65	25	1625
70-80	75	18	1650
		$N=270$	$\Sigma fx=10550$

$$\text{Mean } = \frac{\Sigma fx}{N}$$

$$=\frac{10550}{250}$$

$\therefore 4=87$

10. The following table gives the frequency distribution of married women by age at marriage:

Kopykitab
Same textbooks, klick away

Age (in years)	Frequency	Age (in years)	Frequency
15-19	53	40-44	9
20-24	140	45-49	5
25-29	98	50-54	3
30-34	32	55-59	3
35-39	12	60 and above	2

Calculate the median and interpret the results

Sol:

Class interval (exclusive)	Class interval (inclusive)	Frequency	Cumulative frequency
15-19	$14\cdot5-19\cdot5$	53	53(F)
20-24	$19\cdot5-24\cdot5$	140(f)	193
25-29	$24\cdot5-29\cdot5$	98	291
30-34	$29\cdot5-34\cdot5$	32	393
35-39	$34\cdot5-39\cdot5$	12	335
40-44	$39\cdot5-44\cdot5$	9	344
45-49	$44\cdot5-49\cdot5$	5	349
50-54	$49\cdot5-54\cdot5$	3	352
54-59	$554\cdot5-59\cdot5$	3	355
60 and above	$59\cdot5$ and above	2	357
		$N=357$	

$N=357$

$$\frac{N}{2}=\frac{35}{2}=178\cdot5$$

The cumulative frequency just greater than $\frac{N}{2}$ is 193, then the median class is 19.5-24.5 such that

$l=19\cdot5,\ f=140.f=53, h=24\cdot5-19\cdot5=5$

$$\text{Median } =l+\frac{\frac{N}{2}-F}{f}\times h$$

$$\text{Median } =19\cdot5+\frac{178\cdot5-53}{140}\times5=23\cdot98$$

Nearly half the a women were married between ages 15 and 25.

11. If the median of the following frequency distribution is 28.5 find the missing frequencies:

Class interval:	0-10	10-20	20-30	30-40	40-50	50-60	Total
Frequency:	5	f_1	20	15	f_2	5	60

Sol:

Kopykitab Same textbooks, kitbit away

Class interval	Frequency	Cumulative frequency
0-10	5	5
10-20	f_1	$5+f_1(F)$
20-30	$20(F)$	$25+F_1$
30-40	15	$40+f_1$
40-50	f_2	$40+f_1+f_2$
50-60	5	$45+f_1+f_2$
	$N=60$	

Given

Median $=28\cdot5$

Then, median class $=20+30$

$l=20, f=20, F=5+fx, h=30-20=10$

$$\text{Median } = l+\frac{\frac{N}{2}-F}{f}\times h$$

$$\Rightarrow 28\cdot5-201+\frac{30-(5+f_1)}{20}\times10$$

$$\Rightarrow 28\cdot5-20=\frac{30-5-f_1}{20}\times10$$

$$\Rightarrow 8\cdot5=\frac{25-f_1}{2}$$

$$\Rightarrow f_1=25-17$$

$$\Rightarrow f_1=8$$

Given sum of frequency = 60

$$\Rightarrow 5+f_1+20+15+f_2+5=60$$

$$\Rightarrow 5+8+20+15+f_2+5=60$$

$$\Rightarrow f_2=7$$

$$f_1=8; f_2=7$$

12. The median of the following data is 525. Find the missing frequency, if it is given that there are 100 observations in the data:

Class interval	Frequency	Class interval	Frequency
0-100	2	500-600	20
100-200	5	600-700	f_2
200-300	f_1	700-800	9
300-400	12	800-900	7

Kopykitab
Game textbooks, klick away

400-500	*17*	900-1000	*4*

Sol:

Class interval	Frequency	Cumulative frequency
0-100	2	2
100-200	5	7
200-300	f_1	$7+f_1$
300-400	12	$19+f_1$
400-500	17	$36+f_1(F)$
500-600	20(f)	$56+f_1$
600-700	f_2	$56+f_1+f_2$
700-800	9	$65+f_1+f_2$
800-900	7	$75+f_1+f_2$
900-1000	4	$76+f_1+f_2$
	$N=100$	

Given media $=525$

Then media class $=500-600$

$l=500, f=20, f=36+f_1, h=600-500=100$

$$\text{Median } = l+\frac{\frac{N}{2}-F}{f}\times h$$

$$\Rightarrow 525=500+\frac{50-(36+f_1)}{20}\times 100$$

$$\Rightarrow 525-500=\frac{50-36-f_1}{20}\times 100$$

$$\Rightarrow 25=(14-f_1)5$$

$$\Rightarrow 5f_1=45 \Rightarrow f_1=9$$

Given sum of frequencies $=100$

$$\Rightarrow 2+5+f_1+12+17+20+f_2+9+7+4=100$$

$$\Rightarrow 2+5+9+12+17+20+f_2+9+17+4=100$$

$$\Rightarrow 86+f_2=100 \Rightarrow f_2=15$$

$$\therefore f_1=9; f_2=15$$

13. If the median of the following data is 32.5, find the missing frequencies.

Class interval:	0- 10	10-20	20-30	30-40	40-50	50-60	60-70	Total
Frequency:	f_1	5	9	12	f_2	3	2	40

Sol:

Kopykitab
Same textbooks, klick away

Class interval	Frequency	Cumulative frequency
0-10	f_1	f_1
10-20	5	$5+f_1$
20-30	9	$14+f_1(f)$
30-40	12(f)	$26+f_1$
40-50	f_2	$26+f_1+f_2$
50-60	3	$29+f_1+f_2$
60-70	2	$31+f_1+f_2$
	$N=40$	

Given

Median $=32\cdot5$

The median class $=90-40$

$l=30\therefore 40-30=10, f=12, F=14+f_1$

Median $=1+\dfrac{\frac{N}{2}-F}{f}\times h$

$\Rightarrow 32\cdot5=30+\dfrac{20-(14+f_1)}{12}\times10$

$\Rightarrow 2\cdot5=\dfrac{6-f_1}{6}\times5 \qquad \Rightarrow 15=(6-8_1)5$

$\Rightarrow 3=6-f_1 \qquad \Rightarrow \dfrac{15}{5}=6-f_1$

$\Rightarrow f_1=3$

Given sum of frequencies = 40

$\Rightarrow 3+5+9+12+f_2+3+2=40$

$\Rightarrow 34+f_2=40$

$\Rightarrow f_2=6$

$\therefore f_1=3; f_2=6$

14. A survey regarding the height (in cm) of 51 girls of X of a school was conducted and the following data was obtained:

(i) Marks	No. of students	(ii) Marks	No. of students
Less than 10	0	More than 150	0
Less than 30	10	More than 140	12
Less than 50	25	More than 130	27
Less than 70	43	More than 120	60
Less than 90	65	More than 110	105

Kopykitab
Same textbooks, klick away

Less than 110	87	More than 100	124
Less than 130	96	Morethan90	141
Less than 150	100	More than 80	150

Sol:

(i)

Marks	No. of students	Class internal	Frequency	Cumulative frequency
Less than 10	0	0-10	0	0
Less than 30	10	10-30	10	10
Less than 50	25	30-50	15	25
Less than 70	43	50-70	18	43(F)
Less than 90	65	70-090	22(f)	65
Less than 110	87	90-110	22	87
Less than 130	96	110-130	9	96
Less than 150	100	130-150	8	100
			$N=100$	

We have $N=100$

$$\frac{N}{2}=\frac{100}{2}=60$$

The commutative frequencies just greater than $\frac{N}{2}$ is 65 then median class is 70-90 such that $l=90, f=22, f=43, h=90-70=20$

$$\text{Median } = l+\frac{\frac{N}{2}-F}{f}\times h$$

$$=70+\frac{50-43}{22}\times 20$$

$$=70+\frac{7\times 20}{22}$$

$$=70+\frac{50-43}{22}\times 20$$

$$=70+\frac{7\times 20}{22}$$

$$=70+6\cdot 36$$

$$=76\cdot 36$$

(ii)

Marks	No. of students	Class internal	Frequency	Cumulative frequency
Less than 80	150	80-90	9	9
Less than 90	141	90-100	17	26
Less than 100	124	100-110	19	45(F)
Less than 110	105	110-120	45(f)	90
Less than 120	60	120-130	33	123

Kopykitab
Same textbooks, klick away

Less than 130	27	130-140	45	138
Less than 140	12	150-160	0	150
Less than 150	0	150-160	0	150
			$N=150$	

We have $N=150$

$\frac{N}{2}=\frac{150}{2}=7$

The commutative frequencies just greater than $\frac{N}{2}$ is 90 then median class is 110-120 such that $l=110, f=45, F=45, h=120-110-10$

Median $=l+\frac{\frac{N}{2}-F}{f}\times h$

$=110+\frac{75-45}{45}\times 10$

$=110+\frac{30\times 10}{45}$

$=110+6+67$

$=116\cdot 67.$

15. A survey regarding the height (in cm) of 51 girls of class X of a school was conducted and the following data was obtained:

Height in cm	Number of Girls
Less than 140	4
Less than 145	11
Less than 150	29
Less than 155	40
Less than 160	46
Less than l65	51

Find the median height.

Sol:

To calculate the median height, we need to find the class intervals and their corresponding frequencies

The given distribution being of thee less than type 140, 145, 150,…..,165 give the upper limits of the corresponding class intervals. So, the classes should be below 140, 145, 150,….., 160, 165 observe that from the given distribution, we find that there are 4-girls with height less than 140 is 4. Now there are 4 girls with heights less than 140. Therefore, the number of girls with height in the interval 140, 145 is 11- 4=7, similarly. The frequencies of 145 150 is 29-11=18, for 150-155 it is 40-29=11, and so on so our frequencies distribution becomes.

Kopykitab
Same textbooks, click away

Class interval	Frequency	Cumulative frequency
below 140	4	4
140-145	7	11
145-150	18	29
150-155	11	40
155-160	6	46
160-165	5	51

Now $n = 51$, So, $\frac{n}{2} = \frac{51}{2} = 25 \cdot 5$. This observation lies in the class $145 - 150$.

Then,

The lower limit = 145

CFC The cumulative frequency of the class

Preceding $145 - 150 = 11$

F (The frequency of the median as 145+800=18,

h(class limit) = 5

Median $= 145 + \left(\frac{25 \cdot 5 - 11}{18}\right) \times 5$

$= 145 + \frac{725}{18}$

$= 145 \cdot 03$

So, the median height of the girls is $149 \cdot 03 cm$. This means what the height of be about 50% of the girls in less than this height, and 50% are taller than this height,

16. A life insurance agent found the following data for distribution of ages of 100 policy holders. Calculate the median age, if policies are only given to persons having age 18 years onwards but less than 60 years.

Age in years	Number of policy holders
Below 20	2
Below 25	6
Below 30	24
Below 35	45
Below 40	78
Below 45	89
Below 50	92
Below 55	98
Below 60	100

Sol:

Here class width is not same. There is no need to adjust the frequencies according to class intervals. Now given frequencies table is of less than type represented with upper class

Kopykitab Same textbooks Klick away

limits. As policies were given only to persons having age 18 years onwards but less than 60 years we can definite class intervals with their respective cumulative frequencies as below

Age (in years)	No of policy planers	Cumulative frequency (cr)
18-20	2	2
20-25	6-2=4	5
25-30	24-6=18	24
30-35	45-24=21	45
35-40	78-45=33	78
40-45	89-78=11	89
45-50	92-89=3	92
50-55	98-92=6	92
55-60	100-98=2	100

Total (n)

Now from the table we may observe that n=100 cumulative frequencies (F) just greater than $\frac{n}{2}\left(i.e., \frac{100}{2}=50\right)$ is 78 belonging to interval 35-40

So median class = 35-40

Lower limit (1) o median class = 35

Class size (h) = 5

Frequencies (f) of median class = 33

Cumulative frequency (f) off class preceding median class = 45

$$\text{Median } = \frac{\left(\frac{n}{2}-cf\right)}{f}\times h$$

$$=35+\left(\frac{50-15}{33}\right)x$$

$$=35+\frac{2}{33}$$

$$=35\cdot 76$$

So, median age is $35\cdot 76$ years

17. The lengths of 40 leaves of a plant are measured correct to the nearest millimeter, and the data obtained is represented in the following table:

Length (in mm):	118-126	127-135	136-144	145-153	154-162	163-171	172-180
No. of leaves:	3	5	9	12	5	4	2

Find the mean length of life.

Sol:

The given data is not having continuous class intervals is 1. So, we have to add and subtract $\frac{1}{2}=0\cdot 5$ o upper class limits and lower class limits

Kopykitab Same textbooks, klick away

Now continuous class intervals with respective cumulative frequencies can be presented as below

Length (in mm)	Number of leaves f_i	Cumulative frequencies
$117\cdot5-126\cdot5$	3	3
$126\cdot5-135\cdot5$	5	$8=3+5$
$13\cdot5\cdot5-144\cdot5$	9	$17=8+9$
$14\cdot5-53\cdot5$	12	$29=17+12$
$153\cdot5-162\cdot5$	5	$37=29+5$
$162\cdot5-171\cdot5$	4	$34+4=38$
$171\cdot5-180\cdot5$	2	$38+2=40$

From the table we may observe that cumulative frequencies just greater than

$\frac{n}{2}\left(i.e., \frac{40}{2}=20\right)$ is 29 belonging class interval $144\cdot5-153\cdot5$

Median class $=144\cdot5-153\cdot5$

Lower limit (L) of median class $=144\cdot5$

Class size $(h)=9$

Frequencies (f) of median class = 12

Cumulative frequencies (f) of class preceding median class = 17

$$\text{Median } = l+\frac{\left(\frac{n}{2}-cf\right)}{f}\times h$$

$$=144\cdot5+\left(\frac{20-27}{112}\right)\times h$$

$$=144\cdot5+\frac{9}{4}$$

$$=146\cdot75$$

So, median length is $146\cdot75\ mm$

18. The following table gives the distribution of the life time of 400 neon lamps:

Lite time: (in hours)	Number of lamps1500-2000 14
2000-2500	56
2500-3000	60
3000-3500	86
3500-4000	74
4000-4500	62
4500-5000	48

Find the median life.

Sol:

We can find cumulative frequencies with their respective class intervals as below

Kopykitab
Same textbooks, klick away

Life time	Number of lams (f_i)	Cumulative frequencies
1500-2000	14	14
2000-2500	56	14+56=70
2500-3000	60	70+50=130
3000-3500	86	130+86=216
3500-4000	74	216+74=290
4000-4500	62	290+62=352
4500-5000	48	352+48=400
Total	420	

Now we may observe that cumulative frequencies just greater $430x\frac{n}{2}\left(i.e., \frac{400}{2}=200\right)$ is

216 belonging to class interval $3000-3500$

Median class $3000-3500$

Lower limit (1) of median class = 3000

Frequencies (f) of median class = 86

Cumulative frequencies (cf) of class preceding

Median class $=130$

Class size = 500

$$\text{Median } = l+\left(\frac{\frac{N}{2}-c.f}{f}\right)\times h = 3000+\left(\frac{200-130}{86}\right)\times 500$$

$$=3000+\frac{70\times 500}{86}=3406\cdot 98\ hours$$

So, median life time is $3406\cdot 98\ hours$

19. The distribution below gives the weight of 30 students in a class. Find the median weight of students:

Weight (in kg):	40-45	45-50	50-55	55-60	60-65	65-70	70-75
No. of students:	2	3	8	6	6	3	2

Sol:

We may find cumulative frequencies with their respective class internals as below

Weight in (kg)	40-45	45-50	50-55	55-60	60-65	65-70	70-75
Number of students (f)	2	3	8	6	6	3	2
cf	2	5	13	19	25	28	30

Cumulative frequencies just great class interval er than $\frac{n}{2}\left(i.e., \frac{30}{2}=15\right)$ is 19, belonging to class interval 55-60

Kopykitab Same textbooks, klick away

Median class $= 55 - 60$
Lower limit (1) of media class = 55
Frequency of median class = 6
Cumulative frequencies y(f) of median class = 13
Class $55(h) = 5$

$$\text{Median } = 1 + \left(\frac{n}{2} - \frac{cf}{f}\right) \times h$$

$$= 55 + \left(\frac{15-13}{6}\right) \times 5$$

$$= 55 + \frac{10}{6}$$

$$= 56 \cdot 666$$

So, median weight is $56 \cdot 67 kg$

Exercise – 7.5

1. Find the mode of the following data:

(i) 3,5,7,4,5,3,5,6,8,9,5,3,5,3,6,9,7,4

(ii) 3, 3, 7, 4, 5, 3, 5, 6, 8, 9, 5, 3, 5, 3, 6, 9, 7,4

(iii) 15, 8, 26, 25, 24, 15, 18, 20, 24, 15, 19, 15

Sol:

(i)

Value (x)	3	4	5	6	7	8	9
Frequency (f)	4	2	5	2	2	1	2

Mode = 5 because it occurs maximum number of times

(ii)

Value (x)	3	4	5	6	7	8	9
Frequency (f)	5	2	4	2	2	1	2

Mode = 3 because it occurs maximum number of times

(iii)

Value (x)	3	4	5	6	7	8	9
Frequency (f)	1	4	1	1	2	1	1

Mode = 15 because it occurs maximum number of times

2. The shirt sizes worn by a group of 200 persons, who bought the shirt from a store, are as follows:

Shirt size:	37	38	39	40	41	42	43	44
Number of persons:	15	25	39	41	36	17	15	12

Find the model shirt size worn by the group.

Kopykitab Same textbooks, klick away

Sol:

Shirt size	37	38	39	40	41	42	43	44
Frequency (f)	15	25	39	41	36	17	15	12

Model shirt size = 40 because it occurs maximum number of times

3. Find the mode of the following distribution.

(i) Class-interval: 0-10 10-20 20-30 30-40 40-50 50-60 60-70 70-80

Frequency: 5 8 7 12 28 20 10 10

(ii) Class-interval: 10-15 15-20 20-25 25-30 30-35 35-40

Frequency: 30 45 75 35 25 15

(iii) Class-interval: 25-30 30-35 35-40 40-45 45-50 50-60

Frequency: 25 34 50 42 38 14

Sol:

(i)

Class interval	0-10	10-20	20-30	30-40	40-50	50-60	60-70	70-80
No. of persons	5	8	7	12	18	20	10	10

Here the maximum frequency is 28 then the corresponding class 40 – 50 is the model class

L = 40, h = 50 – 40 = 10, f = 28, f_1 = 12, f_2 = 20

Mode = $L + \frac{f-f_1}{2f-f_1-f_2} \times h$

= $40 + \frac{28-12}{2\times28-12} \times 10$

= $40 + \frac{16\times10}{24}$

= 40 + 160 = 46.67

(ii)

Class interval	10-15	15-20	20-25	25-30	30-35	35-40
No. of persons	30	45	75	35	25	15

Here the maximum frequency is 75 then the corresponding class 20 – 25 is the model class

L = 25, h = 25 – 20 = 5, f = 75, f_1 = 45, f_2 = 35

Mode = $L + \frac{f-f_1}{2f-f_1-f_2} \times h$

= $20 + \frac{75-45}{2\times75-45-35} \times 5$

= $20 + \frac{30\times5}{70}$

= $20 + 2.14$

Kopykitab Same textbooks, Kick away

= 22.14

(iii)

Class interval	25-30	30-35	35-40	40-45	45-50	50-55
No. of persons	25	34	50	42	38	14

Here the maximum frequency is 28 then the corresponding class 40 – 50 is the model class

L = 35, h = 40 – 35 = 5, f = 50, f_1 = 34, f_2 = 42

Mode = $L + \frac{f-f_1}{2f-f_1-f_2} \times h$

= $35 + \frac{50-34}{2(50)-34-42} \times 5$

= $35 + \frac{16\times5}{24}$

= 35 + 3.33

= 38.33

4. Compare the modal ages of two groups of students appearing for an entrance test:

Age (in years):	16-18	18-20	20-22	22-24	24-26
Group A:	50	78	46	28	23
Group B:	54	89	40	25	17

Sol:

Age in years	16 – 18	18 – 20	20 – 22	22 – 24	24 – 26
Group A	50	78	46	28	23
Group B	54	89	40	25	17

For Group A

Here the maximum frequency is 78, then the corresponding class 18 – 20 is model class

L = 18, h = 20 – 18 = 2, f = 78, f_1 = 50, f_2 = 46

Mode = $L + \frac{f-f_1}{2f-f_1-f_2} \times h$

= $18 + \frac{78-54}{156-50-46} \times 2$

= $18 + \frac{56}{60} = 18 + 0.93$

= 18.93 years

For group B

Here the maximum frequency is 89, then the corresponding class 18 – 20 is model class

L = 18, h = 18 +20 = 2, f = 89, f_1 = 54, f_2 = 40

Mode = $L + \frac{f-f_1}{2f-f_1-f_2} \times h$

= $18 + \frac{78-54}{156-54-40} \times 5$

= $18 + \frac{70}{84}$

= 18 + 0.83

Kopykitab Same textbooks, klick away

= 18.83

Hence the mode of age for the group A is higher than group B

5. The marks in science of 80 students of class X are given below: Find the mode of the marks obtained by the students in science.

Marks: 0-10 10-20 20-30 30-40 40-50 50-60 60-70 70-80 80-90 90-100

Frequency: 3 5 16 12 13 20 5 4 1 1

Sol:

Marks	0-10	10-20	20-30	30-40	40-50	50-60	60-70	70-80	80-90	90-100
Frequency	3	5	16	12	13	20	5	4	1	1

Here the maximum frequency is 20, then the corresponding class 50 – 60 is model class

L = 50, h = 60 – 50 = 10, f = 20, f_1 = 13, f_2 = 5

Mode = $L + \frac{f-f_1}{2f-f_1-f_2} \times h$

= $50 + \frac{20-13}{40-13-5} \times 10$

= $50 + \frac{7\times10}{22}$

= 50 +3.18

= 53.18

6. The following is the distribution of height of students of a certain class in a certain city:

Height (in cm): 160-162 163-165 166-168 169-171 172-174

No. of students: 15 118 142 127 18

Find the average height of maximum number of students.

Sol:

Height(exclusive)	160-162	163-165	166-168	169-171	172-174
Height(inclusive)	159.5-162.5	162.5-165.5	165.5-168.5	168.5-171-.5	171.5-174.5
No. of students	15	118	142	127	18

Here the maximum frequency is 142, then the corresponding class 165.5 – 168.5 is modal class

L = 165.5, h = 168.5 – 165.5 = 3, f = 142, f_1 = 118, f_2 = 127

Mode = $L + \frac{f-f_1}{2f-f_1-f_2} \times h$

= $165.5 + \frac{142-118}{2\times142-118-127} \times 3$

= $165.5 + \frac{24\times3}{39}$

= $165.5 + 1.85$

= $167.35cm$

7. The following table shows the ages of the patients admitted in a hospital during a year:

Age (in years): 5-15 15-25 25-35 35-45 45-55 55-65

Kopykitab Sample textbooks, click away

No. of students: 6 11 21 23 14 5

Find the mode and the mean of the data given above. Compare and interpret the two measures of central tendency.

Sol:

We may observe compute class marks (xi) as per the relation

$x_i = \frac{upper\ class\ limit + lower\ class\ limit}{2}$

$Now\ taking\ 30\ as\ assumed\ mean\ (a) we\ may\ calculated\ and\ f_1 d_1 as\ follows$

Age (in yrs)	No. of patients (f_i)	Class Mark x_i	$d_i = x_i - 30$	$f_i d_i$
5-15	6	10	-20	-120
15-25	11	20	-10	-110
25-35	21	30	0	0
35-45	23	40	10	230
45-55	14	50	20	280
55-65	5	60	60	150
Total	80			430

From the table we may observe that $\sum f_i = 80$

$\sum f_i\, d_i = 430$

Mean = $a + \frac{\sum f_i d_i}{\sum f_i}$

= $30 + \left(\frac{30}{80}\right)$

= $30 + 5.375$

= 35.38

Clearly mean of this data is 35.38. It represents that on an average the age of patient admitted to hospital was 35.58 years. As we may observe that maximum class frequency 23 belonging to class interval 35 – 45

So, modal class = 35 – 45

Lower limit (L) of modal class = 35

Frequency (f_1) of modal class = 23

Class size (h) = 10

Frequency (f_0) of class preceding the modal = 21

Frequency (f_2) of class succeeding the modal = 14

Now mode = L + $\left(\frac{f - f_0}{2f - f_0 - f_2}\right) h$

= $35 + \left[\frac{23-21}{2(23)-21-14}\right] \times 6$

= $35 + \frac{20}{11}$

= 35.81

= 36.8

Kopykitab
Same textbooks, klick away

8. The following data gives the information on the observed lifetimes (in hours) of 225 electrical components:

Lifetimes (in hours):	0-20	20-40	40-60	60-80	80-100	100-120
No. of components:	10	35	52	61	38	29

Determine the modal lifetimes of the components.

Sol:

From data as given above we may observe that maximum class frequency 61 belonging to class interval 60 – 80.

So, modal class 60 – 80

L = 60, h = 20, $f_0 = 52$, $f_1 = 61$, $f_2 = 38$

Mode = $L + \left(\frac{f_1 - f_0}{2f - f_0 - f_2}\right) h$

$= 60 + \left(\frac{61-52}{2(61)-52-37}\right) 20$

$= 60 + \frac{9\times 20}{32} = 60 + \frac{90}{16} = 60 + 5.625$

= 65.625

9. The following data gives the distribution of total monthly houshold expenditure of 200 families of a village. Find the modal monthly expenditure of the families. Also, find the mean monthly expenditure:

Expenditure (in Rs.)	Frequency	Expenditure (in Rs.)	Frequency
1000-1500	24	3000-3500	30
1500-2000	40	3500-4000	22
2000-2500	33	4000-4500	16
2500-3000	28	4500-5000	7

Sol:

We may observe that the given data the maximum class frequency is 40 belonging to 1500 – 2000 interval. So modal class = 1500 – 2000

L.L (L) = 1500, f. of M.C (f_1) = 40

Frequency of class preceeding modal class $f_0 = 24$

Frequency of class succeeding modal class $f_2 = 33$

Class size (h) = 50

Mode = L $+\left(\frac{f_1 - f_0}{2f - f_0 - f_2}\right) h$

$= 1500 + \left[\frac{40-24}{2(40)-24-33}\right] \times 500$

$= 1500 + \left[\frac{16}{80-67} \times 500\right]$

$= 1500 + \frac{8000}{23}$

$= 1500 + 347.826$

1847.826 = 1847.83

Kopykitab Same textbook, Quick Delivery

So modal class monthly expenditure was Rs. 1847.83

Now we may find class mark as

Class mark = $\frac{upper\ class\ limit + lower\ class\ limit}{2}$

Class size (h) of given data = 500

Now taking 2750 as assumed mean(a) we may calculate d, 4 and f, 4 as follows.

Expenditure In Rs.	No. of families f_i	x_i	$d_i = x_i - 2\pi 0$	4i	$f_i 4i$
1000-1500	24	1250	-1500	-3	-72
1500-2000	40	1750	-1000	-2	-80
2000-2500	33	2250	-500	-1	-33
2500-3000	28	2750	0	0	0
3000-3500	30	3250	500	1	30
3500-4000	22	3750	1000	2	44
4000-4500	16	4250	1500	3	48
4500-5000	7	4750	2000	4	28
Total	200				-35

Now from table we may observe that

$\sum f_i 4_i = 200$

$\sum f_i 4_i = -35$

$(\bar{x})\ mean = a + \left(\frac{\sum f_i 4_i}{\sum f_i}\right) \times h$

$(\bar{x}) = 2750 + \left(\frac{-35}{200}\right) \times 500$

= 2750 – 87.5

= 2662.5

So mean, monthly expenditure was Rs. 2662.50 ps.

We may observe them the given data the maximum class frequency is 10 belonging to class interval 30 – 35

So modal class 30 – 35

Class size (h) = 5

Lower limit (L) of modal class = 30

Frequency (f_1) of modal class 10

Frequency (f_0) of class preceeding modal class = 9

Frequency (f_0) of class succeeding modal class = 3

Mode = L +$\left(\frac{f_1 - f_0}{2f - f_0 - f_2}\right) h$

= 30 + $\left(\frac{10-9}{30-9-3}\right) 5$

= 30 + $\frac{5}{8}$

= 30.625

Kopykitab
Same textbooks, klick away

Mode = 30.6

It represents that most of states 1 UT have a teacher – student ratio as 30.6
Now we may find class marks by using the relation
Class mark = $\frac{upper\ class\ limit\ lower\ class\ limit}{2}$
Now taking 325 as assumed mean (a) we may calculated $d_i 4_i$ and $f_i 4_i$ as following.

10. The following distribution gives the state-wise teacher-student ratio in higher secondary schools of India. Find the mode and mean of this data. Interpret, the two measures:

Number of students per teacher	Number of states / U.T.	Number of students per teacher	Number of states / U.T.
15-20	3	35-40	3
20-25	8	40-45	0
25-30	9	45-50	0
30-35	10	50-55	2

Sol:

No. of Students / teacher	No. of states / U.T. (f_i)	x_i	$d_i = x_i - 328$	4i	$f_i 4i$
15 – 20	3	17.5	-15	-3	-9
20 – 25	8	22.5	-10	-2	-16
25 – 30	9	27.5	-5	-1	-9
30 – 35	10	32.5	0	0	0
35 – 40	3	37.5	5	1	3
40 – 45	0	42.5	10	2	0
45 – 50	0	47.5	15	3	0
50 – 55	2	52.5	25	4	8
Total	35				-23

Now mean ($\bar{x}$) = a + $\left(\frac{\sum f_i 4_i}{\sum f_i}\right) h$
= $32.5 + \left(\frac{-23}{35} \times 5\right)$
= $32.5 - \frac{23}{7}$
= 32.5 – 3.28
= 29.22
So mean of data is 29.2
It represents that on an average teacher.
Student ratio was 29.2

Scan textbooks, click away

11. The given distribution shows the number of runs scored by some top batsmen of the world in one-day international cricket matches.

Runs scored	No. of batsman	Runs scored	No. of batsman
3000-4000	4	7000-8000	6
4000-5000	18	8000-9000	3
5000-6000	9	9000-10000	1
6000-7000	7	10000-11000	1

Find the mode of the data.

Sol:

From the given data we may observe that maximum class frequently is 18 belonging to class interval 4000 – 5000

So modal class 4000 – 5000

Lower limit (1) of model class = 4000

Frequently (f_1) of class preceding modal class= 4

Frequently (f_2) of class succeeding modal class = 9

Frequently of modal case $(f_i) = 18$

Class size = 1000

Now mode $= 1 + \left(\frac{1 - fn}{2 - f_0 - f_2}\right) \times h$

$= 4000\left(\frac{18-4}{2(18)-4-9}\right) \times 1000$

$4000 + \frac{14000}{23} = 4608 \cdot 695$

So, mode of given data is $4608 \cdot 7$ *Runs*

12. A student noted the number of cars passing through a spot on a road for loo periods each of 3 minutes and summarized it in the table given below. Find the mode of the data:

Sol:

From the given data we may observe that maximum class internal frequency is 200 belonging to modal class $40 - 50$

$l = 40, f_1 = 20, f_0 = 12, f_2 = 11, h = 10$

Mode $= 1 + \left(\frac{f - f_0}{2f - f_0 - f_2}\right) h$

$= 40 + \left[\frac{20-12}{40-12-11}\right] \times 10$

Kopykitab
Same textbooks, klick away

$$= 40 + \frac{180}{17} = 40 + 4 \cdot 7 = 44 \cdot 7$$

13. The following frequency distribution gives the monthly consumption of electricity of 68 consumers of a locality. Find the median, mean and mode of the data and compare them.

Monthly consumption (in units)	65-85	85-105	105-125	125-145	145-165	165-185	185-205
No. of consumers:	4	5	13	20	14	8	4

Sol:

Class interval	Mid value x	Frequency f	fx	Cumulative frequency
65-75	75	4	300	4
85-105	95	5	475	9
105-125	115	13	1495	22
125-145	135	20	2700	42
145-165	155	17	2170	56
165-185	175	8	1400	64
185-205	195	4	78	68
Total		$N = 68$	$\Sigma fx = 9320$	

Mean $= \frac{\Sigma fx}{N} = \frac{9320}{68} = 137 \cdot 08$

We have $N = 68$

$\frac{N}{2} = \frac{68}{2} = 34$

Thee cumulative frequency just $> \frac{N}{2}$ is 42 then the median mass $125 - 145$ such that

$l = 125, f = 20\ F = 22, h = 20$

Median $= l + \frac{\frac{N}{2} - f}{f} \times h = 125 + \frac{34 - 22}{20} \times 20 = 137$

Here the maximum frequently is 20, then the corresponding class 125-1145 is the modal class $l = 125, h = 20 f = 20, f_1 = 13, f_2 = 14$

Mode $= l + \frac{f - f_1}{2f - f_1 f_2} \times h = 125 + \frac{20 - 13}{40 - 13 - 14} \times 20$

$= 125 + \frac{7 \times 20}{13} = 135 \cdot 77$

14. 100 surnames were randomly picked up from a local telephone directly and the frequency distribution of the number of letters in the English alphabets in the surnames was obtained as follows:

Kopykitab same textbooks, klick away

Number of letters:	1-4	4-7	7-10	10-13	13-16	16-19
Number surnames:	6	30	40	16	4	4

Determine the median number of letters in the surnames. Find the mean number of letters in the surnames. Also, find the modal size of the surnames.

Sol:

Class interval	Mid value x	Frequency f	fx	Cumulative frequency
1-4	$2\cdot5$	6	15	6
4-7	$5\cdot5$	30	165	36
7-10	$8\cdot5$	40	340	76
10-13	$11\cdot5$	16	185	92
13-16	$14\cdot5$	4	58	96
16-19	$17\cdot5$	4	70	100
		$N=100$	$\Sigma fx=832$	

Mean $=\dfrac{\Sigma fx}{N}=\dfrac{832}{100}=8-32$

$N=100\Rightarrow N=50$

The cumulative frequency $>\dfrac{N}{2}$ is 76, median class $7-10$

$l=7, h=3, f=40, f=36.$

Median $=1+\dfrac{\frac{N}{2}-F}{f}\times h=7+\dfrac{50-36}{40}\times3$

$=7+\dfrac{14\times3}{40}=8\cdot05$

Here the maximum frequency is 40, then the corresponding class 7-10 is thee modal class

$l=7, h=10-7=3, f=40, f_1=30, f_2=36$

Mode $=1+\dfrac{f-f_1}{28-f_1-f_2}\times h=7+\dfrac{40-30}{2\times40-30+6}\times3$

$=7+\dfrac{10\times3}{34}=7\cdot88$

15. Find the mean, median and mode of the following data:

Classes:	0-20	20-40	40-60	60-80	80-100	100-120	120-140
Frequency:	6	8	10	12	6	5	3

Sol:

Class interval	Mid value x	Frequency f	fx	Cumulative frequency
0-20	10	6	60	6
20-30	30	8	240	17

Kopykitab
Same textbooks, klick away

40-60	50	10	500	24
60-080	70	12	840	36
80-100	90	6	540	42
100-120	110	5	550	47
120-140	130	3	390	50
		$N = 60$	$\Sigma fx = 3120$	

Mean $= \frac{\Sigma fx}{N} = \frac{320}{50} = 62 \cdot 4$

We have $N = 60$

Then, $\frac{1}{2} = \frac{50}{2} = 25$

$c, > \frac{N}{2}$ is 36 then median class 60-80 such that

$l = 60, h = 20, f = 12, F = 24$

Median $= l + \frac{\frac{N}{2} - F}{f} \times h = 60 + \frac{25 \cdot 24}{12} \times 20 = 60 + 1 \cdot 67$

Modal class $l = 60, h = 20, f = 12, f = 10, f_2 = 6$

Mode $= l + \left[\frac{f - f_1}{2f - f_1 - f_2}\right] h = 60 + \left[\frac{12 - 10}{24 - 10 - 6}\right] 20$

$= 60 + \frac{40}{8} = 65$

Mode $= 65$

16. Find the mean, median and mode of the following data:

Classes:	0-50	50-100	100-150	150-200	200-250	250-300	300-350
Frequency:	2	3	5	6	5	3	1

Sol:

Class interval	Mid value x	Frequency f	fx	Cumulative frequency
0-50	25	2	50	2
50-100	75	3	225	5
100-150	125	5	625	10
150-200	175	6	1050	16
200-250	225	5	1127	21
250-300	275	3	825	24
300-350	325	1	325	25
		$N = 25$	$\Sigma fx = 4225$	

Mean $= \frac{\Sigma fx}{25} = \frac{4225}{25} = 169$

Zoopykitab
Same textbooks, klick away

We have $N = 25$ then $\frac{N}{2} = 12 \cdot 5$

$c.f > \frac{N}{2} 15 \quad 16$, median class $150 - 200$ such that

$l = 150, h = 4200 - 150 = 50, f = 6, F = 10$

Median $= l + \frac{\frac{N}{2} - F}{f} \times h = 150 + \frac{12 \cdot 5 - 10}{6} \times 50$

$= 150 + 20 \cdot 83 = 170 \cdot 83$

Here the maximum frequency is 6 then the corresponding class 150-200 is the modal class

$l = 150, h = 200 - 150 = 50, f = 6, f_1 = 5, f_2 = 5$

Mode $= t + \frac{F - t_1}{2f - f_1 - f_2} \times h = 150 + \frac{6 - 5}{12 - 5 - 5} \times 50$

$= 150 + \frac{50}{2} = 175.$

17. The following table gives the daily income of 50 workers of a factory:

Daily income (in Rs)	100 - 120	120 - 140	140 - 160	160 -180	180 – 200
Number of workers:	12	14	8	6	10

Find the mean, mode and median of the above data.

Sol:

Class interval	Mid value x	Frequency f	fx	Cumulative frequency
100-200	110	12	1320	12
120-140	130	14	1820	26
140-160	150	8	1200	34
160-180	170	6	1000	40
180-200	190	10	1900	50
		$N = 50$	$\Sigma fx = 7260$	

Mean $= \frac{\Sigma fx}{N} = \frac{7250}{50}$

$= 145 \cdot 2$

We have

$N = 50$

Then $\frac{N}{2} = \frac{50}{2} = 25$

The cumulative frequency is $> \frac{N}{2}$ is 26 corresponding class median class 120-140 such that

$l = 120, h = 140 - 120 = 20, f = 14, F = 12$

Kopykitab
Same textbooks, klick away

$$\text{Median } = l + \frac{\frac{N}{2} - F}{f} \times h$$

$$= 120 + \frac{25-12}{14} \times 20$$

$$= 120 + 18 \cdot 57$$

$$= 138 \cdot 57$$

Here the maximum frequency is 14, then the corresponding class 120-140 is thee modal class

$l = 120, h = 140 - 120 = 20, f = 14, f_1 = 12, f_2 = 8$

$$\text{Mode } = 1 + \frac{f - f_1}{2f - f_1 - f_2} \times h$$

$$= 120 + \frac{14-12}{2 \times 4 - 12 - 8} \times 25$$

$$= 120 + \frac{2 \times 25}{5}$$

$$\Rightarrow 120 + 5$$

$$= 125$$

$$\text{Mode} = 125$$

Exercise – 7.6

1. Draw an given by less than method for the following data:

No.of rooms: 1 2 3 4 5 6 7 8 9 10

No. of houses: 4 9 22 28 24 12 8 6 5 2

Sol:

We first prepare the cumulative frequency distribution table by less than method as given be

No. of Rooms	No. of houses	Cumulative frequency
Less than or equal to 1	4	4
Less than or equal to 2	9	13
Less than or equal to 3	22	35
Less than or equal to 4	28	63
Less than or equal to 5	24	87
Less than or equal to 6	12	99
Less than or equal to 7	8	107
Less than or equal to 8	6	113
Less than or equal to 9	8	118
Less than or equal to 10	5	120

Kopykitab
Same textbooks, klick away

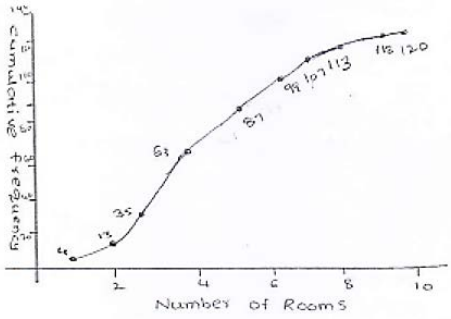

Now, we mark the upper class limits along x-axis and cumulative frequency along y-axis. Thus we plot the point (1, 4), (2, 3) (3, 35), (4, 63), (5, 87), (6, 99), (7, 107), (8, 113), (9, 118), (10, 120).

Cumulative frequency

2. The marks scored by 750 students in an examination are given in the form of a frequency distribution table:

Marks	No. of students	Marks	No. of students
600 – 640	16	760 – 800	172
640 – 680	45	800 – 840	59
680 – 720	156	840 – 800	18
720 – 760	284		

Prepare a cumulative frequency table by less than method and draw an ogive.

Sol:

We first prepare the cumulative frequency table by less than method as given below

Marks	No. of students	Marks less than	Cumulative frequency
600 – 640	16	640	16
640 – 680	45	680	61
680 – 720	156	720	217
720 – 760	284	760	501
760 – 800	172	800	693
800 – 840	59	840	732
840 – 880	18	880	750

Kopykitab
Same textbooks, klick away

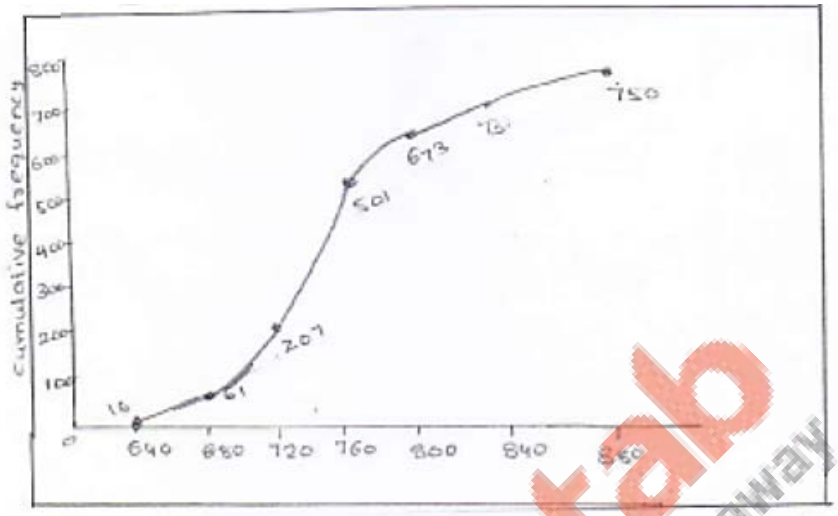

Now, we mark the upper class limits along x-axis and cumulative frequency along y-axis on a suitable gear.
Thus, we plot the points (640, 16) (680, 61), (720, 217), (760, 501), (600, 673), (840, 732) and (880, 750)

Cumulative frequency

3. Draw an ogive to represent the following frequency distribution:

Class-interval:	0 - 4	5 - 9	10 - 14	15 - 19	20-24
No. of students:	2	6	10	5	3

Sol:
The given frequency of distribution is not continuous so we first make it continuous and prepare the cumulative frequency distribution as under

Class Interval	No. of Students	Less than	Cumulative frequency
0.5 – 4.5	2	4.5	2
4.5 – 9.5	6	9.5	8
9.5 – 14.5	10	14.5	18
14.5 – 19.5	5	19.5	23
19.5 – 24.5	3	24.5	26

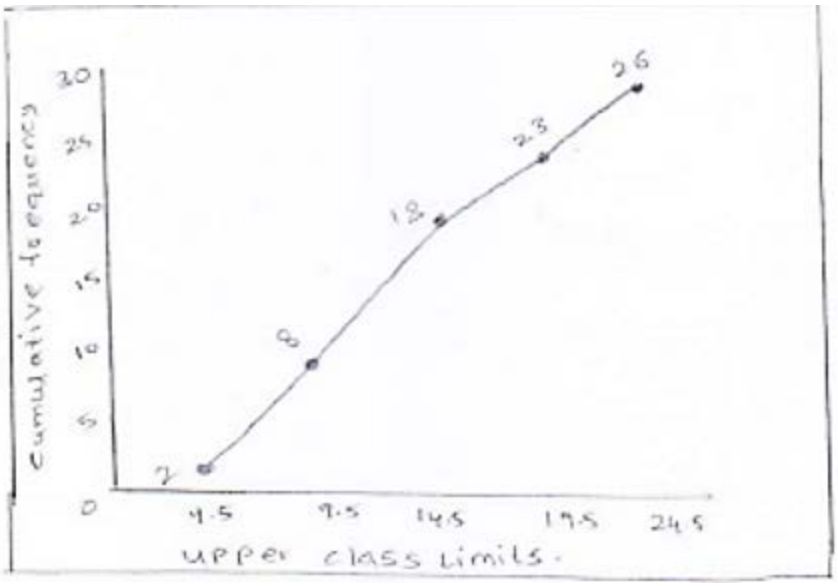

Now, we mark the upper class limits along x-axis and cumulative frequency along y-axis.
Thus we plot the points (4, 5, 2), (9, 5, 8), (14, 5, 08), (19, 5, 23) and (24, 5, 26)

Cumulative frequency

Kopykitab
Same textbooks, klick away

Kopykitab
Same textbooks, klick away

4.

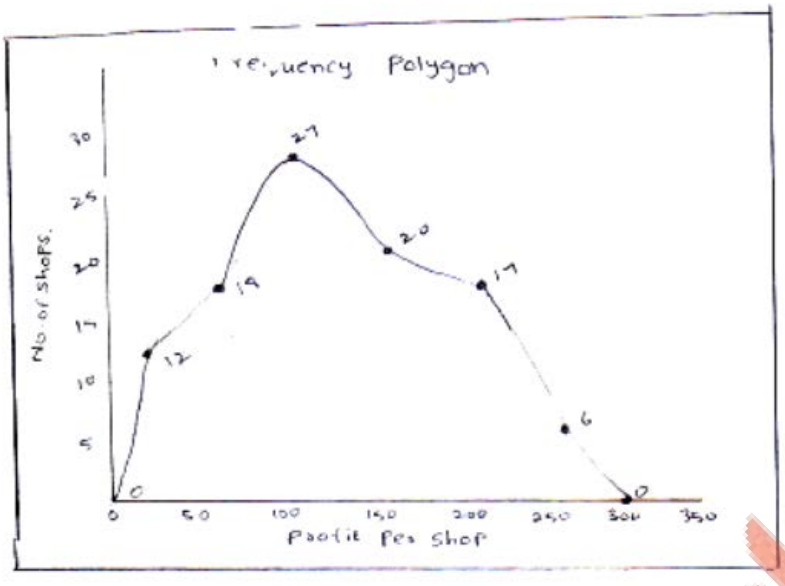

The monthly profits (in Rs.) of 100 shops are distributed as follows:

Profits per shop:	0 - 50	50 - 100	100 - 150	150 - 200	200 - 250	250 – 300
No. of shops:	12	18	27	20	17	6

Draw the frequency polygon for it.

Sol:

We have,

Profit per shop	Mid value	No. of shops
Less than 0	0	0
0 – 50	25	12
50 – 100	75	18
100 – 150	125	27
150 – 200	175	20
200 – 250	225	17
250 – 300	275	6

Above 300	300	0

5. The following table gives the height of trees:

Height	No. of trees
Less than 7	26
Less than 14	57
Less than 21	92
Less than 28	134
Less than 35	216
Less than 42	287
Less than 49	341
Less than 56	360

Draw 'less than' ogive and 'more than' ogive.

Sol:

Less than method,

It is given that,

Height	No of trees
Less than 7	26
Less than 14	57
Less than 21	92
Less than 28	134
Less than 35	216
Less than 42	287
Less than 49	341
Less than 56	360

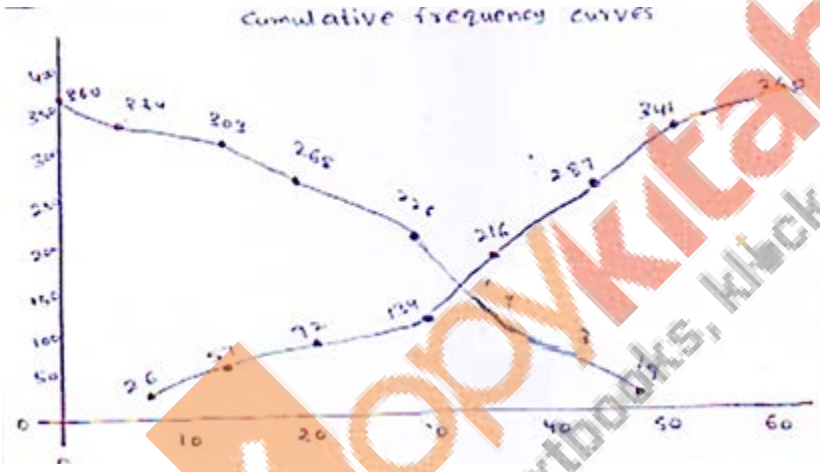

Now, we mark the upper class limits along x-axis and cumulative frequency along y-axis.

Kopykitab
Same textbooks, Klick away

Thus we plot the points (7, 26) (14, 57) (21, 92) (28, 134) (35, 216) (42, 287) (49, 341) (56, 360)

More than method: we prepare the cf table by more than method as given below:

Height	Frequency	Height more than	Cumulative frequency
0 – 7	26	0	360
7 – 14	31	7	334
14 – 21	42	21	268
21 – 28	82	28	226
28 – 35	71	35	144
35 – 42	54	42	73
49 – 56	19	49	19

Now, we mark on x –axis lower class limits, y-axis cumulative frequency

Thus, we plot graph at (0, 360) (7, 334) (14, 303) (21, 268) (28, 226) (35, 144) (42, 73) (49, 19)

6. The annual profits earned by 30 shops of a shopping complex in a locality give rise to the following distribution:

Profit (in lakhs in Rs)	Number of shops (frequency)
More than or equal to 5	30
More than or equal to 10	28
More than or equal to 15	16
More than or equal to 20	14
More than or equal to 25	10
More than or equal to 30	7
More than or equal to 35	3

Draw both ogives for the above data and hence obtain the median.

Sol:

More than method

Profit (in lakhs in Rs)	No. of shops (frequency)
≥ 5	30

Kopykitab
Same textbooks, klick away

≥ 10	28
≥ 15	16
≥ 20	14
≥ 25	10
≥ 30	7
≥ 35	3

Now, we mark on x- axis lower class limits, y- axis cumulative frequency
Thus, we plot the points (5, 30) (10, 28) (15, 16) (20, 14) (25, 10) (30, 7) and (35, 3)
Less than method

Profit (in lakhs in Rs)	No. of shops (frequency)	Profit less than	Cumulative frequency
0 – 10	2	10	2
10 – 15	12	15	14
15 – 20	2	20	16
20 – 25	4	25	20
25 – 30	3	30	23
30 – 35	4	35	27
35 – 40	3	40	30

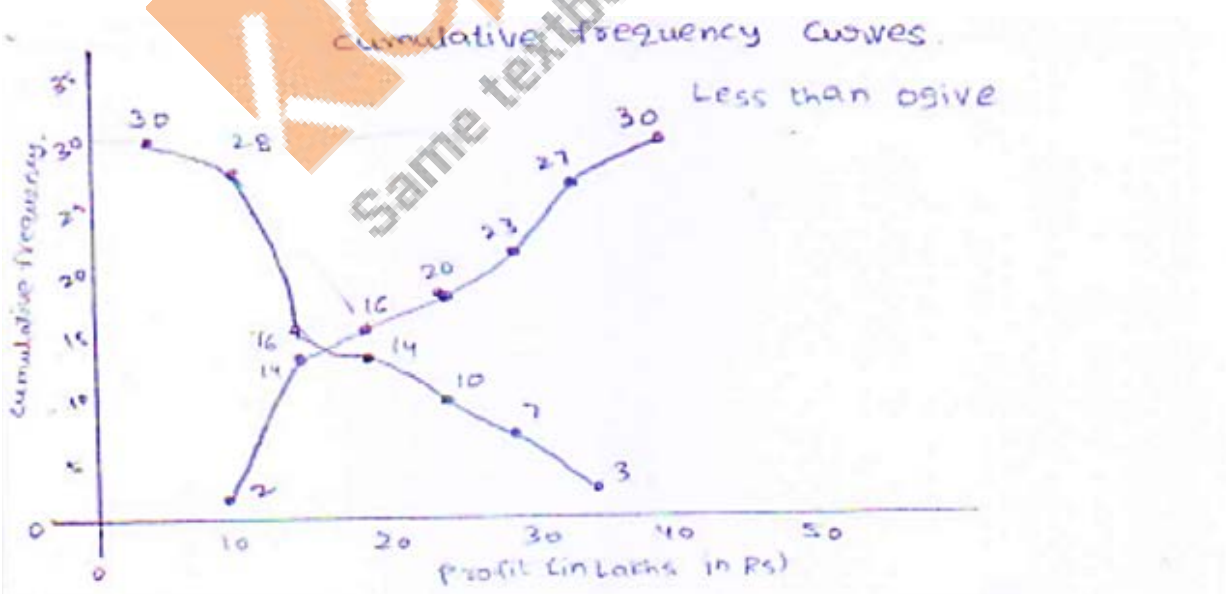

Now, we mark the upper class limits along x-axis and cumulative frequency along y-axis.
Thus we plot the points. (10, 2) (15, 14) (20, 16) (25, 20) (30, 23) (35, 27) (40, 30)
We find that the two types of curves intersect of point P from point L it is drawn on x-axis.
The value of a profit corresponding to M is 17.5 lakh, Hence median is 17.5 Lakh

7. The following distribution gives the daily income of 50 workers of a factory:

Daily income (in Rs): 100 - 120 120 - 140 140 - 160 160 - 180 180 – 200
Number of workers: 12 14 8 6 10
Convert the above distribution to a less than type cumula five frequency distribution and draw its ogive.

Sol:

We first prepare the cumulative frequency table by less than method as given below.

Daily income (in Rs.)	Cumulative frequency
< 120	12
< 140	26
< 160	34
< 180	40
< 200	50

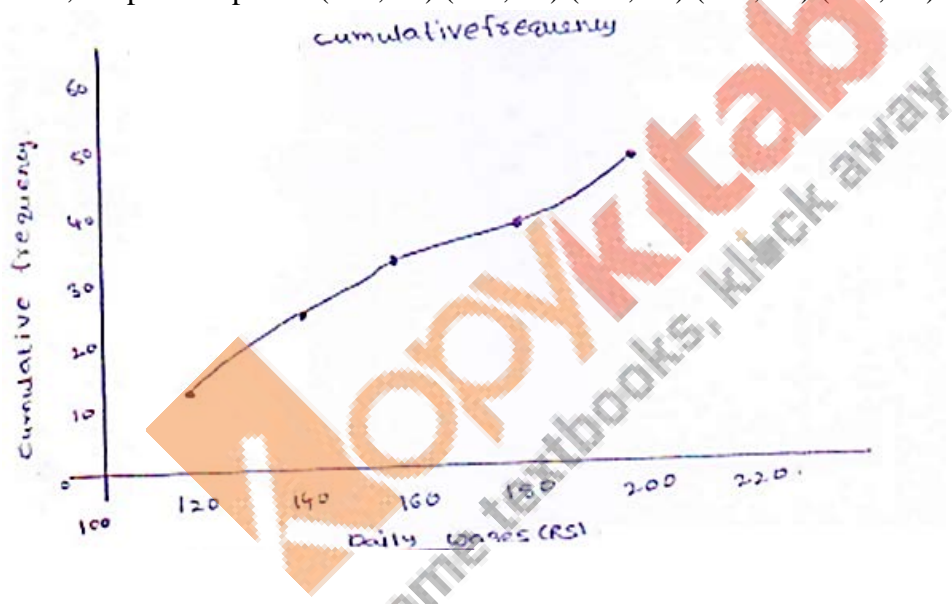

Now, we mark on x – axis upper class limit, y – axis cumulative frequencies.
Thus, we plot the points (120, 12) (140, 26) (160, 34) (180, 40) (200, 50)

8. The following table gives production yield per hectare of wheat of 100 farms of a village:
Production yield 50 - 55 55 - 60 60 -65 65 - 70 70 - 75 75 - 80 in kg per hectare:
Number of farms: 2 8 12 24 38 16
Draw 'less than' ogive and 'more than' ogive.

Sol:

Less than method:
Cumulative frequency table by less than method.

Production yield (integer)	Number of farms	Production yield more than	Cumulative frequency
50 – 55	2	50	100
55 – 60	8	55	98
60 – 65	12	60	90

65 – 70	24	65	78
70 – 75	38	70	54
75 – 80	16	75	16

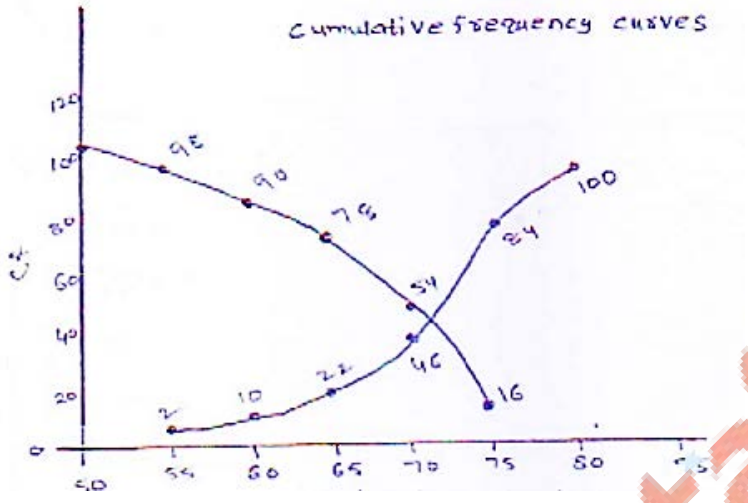

Now, we mark on x – axis upper class limit, y – axis cumulative frequencies.
We plot the points (50, 100) (55, 98) (60, 90) (65, 78) (70, 54) (75, 16)

9. During the medical check-up of 35 students of a class, their weights were recorded as follows:

Weight (in kg)	No. of students
Less than 38	0
Less than 40	3
Less than 42	5
Less than 44	9
Less than 46	14
Less than 48	28
Less than 50	32
Less than 52	35

Draw a less than type ogive for the given data. Hence, obtain the median weight from the graph and verify the result by using the formula

Sol:

Less than method

It is given that

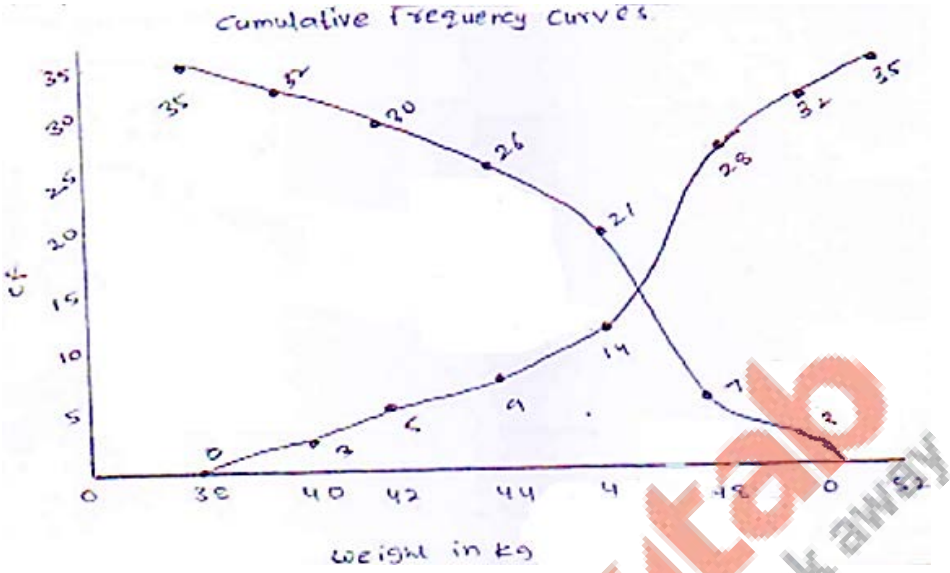

On x- axis upper class limits. Y- axis cf.

We plot the points (38, 0) (40, 3) (42, 5) (44, 9) (46, 4) (48, 28) (50, 32) (52, 35)

More than method: Cf table

Weight (in kg)	No. of students	Weight more than	Cumulative frequency
38 – 40	3	38	34
40 – 42	2	40	32
42 – 44	4	42	30

Kopykitab
Same textbooks, Wick away

44 – 46	5	44	26
46 – 48	14	46	21
48 – 50	4	48	7
50 – 52	3	50	3

x- axis lower class limits on y-axis – cf

We plot the points (38, 35) (40, 32) (42, 30) (44, 26) (46, 21) (48, 7) (50, 3)

We find the two types of curves intersect at a point P. From point P. from P perpendicular PM is draw on x-axis.

The verification,

We have

Weight (in kg)	No. of students	Cumulative frequency
36 – 38	0	0
38 – 40	3	3
40 – 42	2	5
42 – 44	4	9
44 – 46	5	28
46 – 48	14	32
48 – 50	4	32
50 – 0	3	35

Now, N = 35

$\Rightarrow \frac{N}{2} = \frac{35}{2} = 17.5$

The cumulative frequency just greater than $\frac{N}{2}$ is 28 and the corresponding class is 46 – 48

Thus 46 – 48 is the median class such that

L = 46, f = 14, c_1 = 14 and h = 2

$\therefore$ Median = L + $\frac{\frac{N}{2}-c_1}{f} \times h$

$= 46 + \frac{17.5-14}{14} \times 2$

$= 46 + \frac{7}{14}$

$= 46.5$

∴ Median = 46.5 kg

∴ Hence verify.

Kopykitab
Same textbooks, klick away