NCERT Solutions for Class 12 Computer Science (C++) – Boolean Algebra

Kopykitab
Same textbooks, klick away

TOPIC-1
Basics of Boolean Algebra

Very Short Answer Type Questions [1 mark each]

Question 1:

Which gates are known as universal gates ? Why?

Answer:

Universal gates are the ones which can be used for implementing any gate like AND, OR and NOT or any combination of these basic gates. NAND and NOR gates are universal gates.

Question 2:

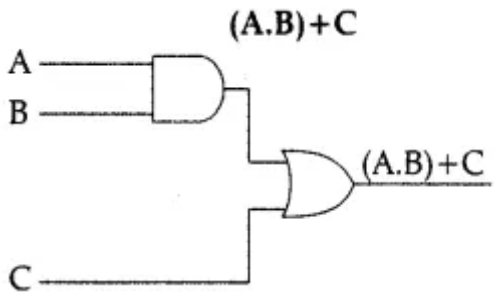

Draw the equivalent logic circuit for the following Boolean expression :

Answer:

Question 3:

Express the OR operator in terms of AND and NOT operator.

Answer:

(A . B)' = $\overline{A} + \overline{B}$

($\overline{A} + \overline{B}$)' = A + B

Question 4:

Specify which axioms/theorems are being used in the following Boolean reductions :

(a) (be)' + be = 1

Kopykitab
Same textbooks, klick away

(b) xyz + zx = xz

Answer:

(a) x + x' = 1 & Complementary law

(b) y + x = x & Absorption law.

Question 5:

State and verify Associative law using Truth Table.

Answer:

Associative Law: This law states that:

(A + B) + C = A + (B + C)

(A.B).C = A. (B.C)

Proof:

A	B	C	A + B	(A + B) + C	B + C	A + (B + C)
0	0	0	0	0	0	0
0	0	1	0	1	1	1
0	1	0	1	1	1	1
0	1	1	1	1	1	1
1	0	0	1	1	0	1
1	0	1	1	1	1	1
1	1	0	1	1	1	1
1	1	1	1	1	1	1

∴ From above truth table,

(A + B) + C = A + (B + C)

Similarly, we can prove,

Kopykitab
Same textbooks, Klick away

A. (B.C) = (A. B).C

A	B	C	B.C	A. (B. C)	A.B	(A.B).C
0	0	0	0	0	0	0
0	0	1	0	0	0	0
0	1	0	0	0	0	0
0	1	1	1	0	0	0
1	0	0	0	0	0	0
1	0	1	0	0	0	0
1	1	0	0	0	1	0
1	1	1	1	1	1	1

Short Answer Type Questions-I [2 mark each]

Question 1:

Correct the following boolean statements :

1. X+1 = X
2. (A')' = A'
3. A+A' = 0
4. (A+B)' = A.B

Answer:

1. X+I=I or X+0=X
2. ((A')') = A
3. A + A' = 1 or A. A' = 0
4. (A 4- B)' = A'.B1

Kopykitab
Same textbooks, klick away

Question 2:

Write the POS form of a Boolean Function F, which is represented in a truth table as follows :

P	Q	R	F
0	0	0	0
0	0	1	1
0	1	0	1
0	1	1	1
1	0	0	1
1	0	1	0
1	1	0	0
1	1	1	1

Answer:

(P+Q+R).(P'+Q+R).(P'+Q'+R)

Kopykitab
Same textbooks, klick away

Short Answer Type Questions-II [3 mark each]

Laws and Theorems

Question 1:

State and Verify Absorption law algebraically.

Answer:

Absorption law states that :

A + AB = A and A. (A + B) = A

Algebraic method :

Taking LHS

A + AB = (A.I) + (A.B) by Identity

= A. (1 + B) by Distribution

= A.I by Null Element

= A

Question 2:

State and define principle of duality. Why is it so important in Boolean Algebra ?

Answer:

Principle of duality : Duality principle states that from every boolean relation another boolean relation can be derived by :

(i) Changing each OR sign (+) to an AND sign (-).

(ii) Changing each AND sign (-) to an OR sign (+)

ex : Dual of A + A'B = A. (A' + B)

Importance in Boolean Algebra : The principle of duality is an important concept in Boolean algebra, particularly in proving various theorems. The principle of duality is used extensively in proving Boolean algebra theorem. Once we prove that an expression is valid, by the principle of duality, its dual is also valid. Hence, our effort in proving various theorems is reduced to half.

Question 3:

Name the law shown below & verify it using a . truth table.

$X + \overline{X}.Y = X + Y$.

Answer:

Kopykitab
Same textbooks, kitchen away

This law is called "Absorption Law" also referred as redundance law.

Prove by Truth table

X	Y	X'	X+X'.Y	X+Y
0	0	1	0	0
0	1	1	1	1
1	0	0	1	1
1	1	0	1	1

Question 4:

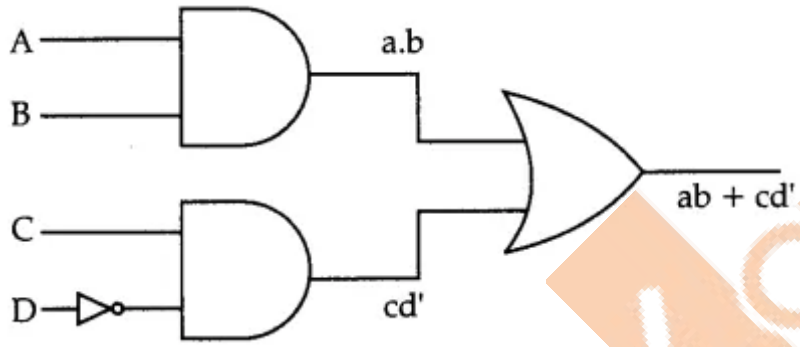

Draw a logic circuit for the following Boolean expression : ab + c.d'.

Answer:

Question 5:

Write the SOP form of a Boolean function F, which is represented in a truth table as follows :

Kopykitab
Same textbooks, klick away

A	B	C	F
0	0	0	0
0	0	1	1
0	1	0	1
0	1	1	0
1	0	0	1
1	0	1	1
1	1	0	0
1	1	1	0

Answer:

A'B'C + A'BC + AB'C + AB'C

Question 6:

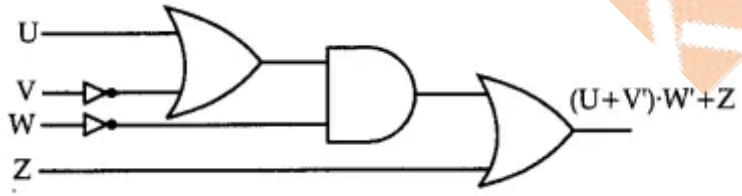

Draw the Logic Circuit for the following Boolean Expression :

(U + V). w + z

Answer:

Question 7:

Verify the following using Boolean Laws :

Kopykitab
Same textbooks, klick away

LT + V = LTV + LP.V + U.V

Answer:

L.H.S.

= U' + V

= U' . (V + V) + V (LP + U)

= U' . V + LP . V + U . V + U. V

= U'. V + LP. V + U. V

= R.H.S.

OR

R.H.S.

= U'V' + U'. V + U. V

= LP . (V + V) + U. V

= U' 1 + U.V

= U' + U.V

= U' +V

= L.H.S.

Question 8:

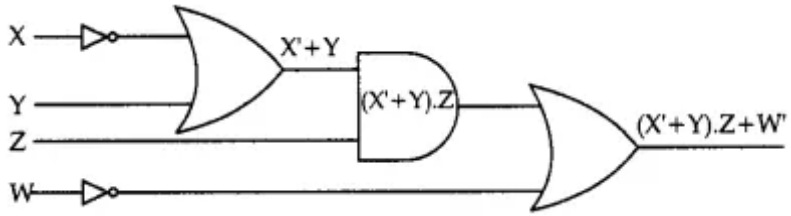

Draw the Logic Circuit for the following Boolean Expression :

(X' + Y). Z + W'

Kopykitab
Same textbooks, klick away

Answer:

Question 9:

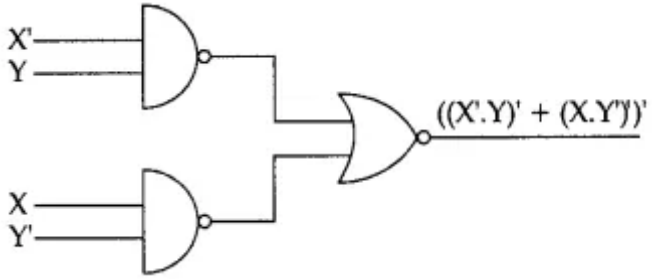

Write the equivalent boolean expression for the following logic circuit.

Answer:

((X'.Y)' + (X.Y')')'

Question 10:

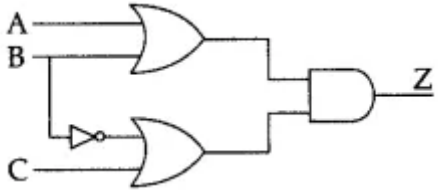

Write the equivalent Boolean Expression for the. following Logic Circuit :

Answer:

Z = (A+B)(B' +C)

Kopykitab
Same textbooks, klick away

= A.B' + AC + B.B' + BC

= A.B' + AC + BC

Question 11:

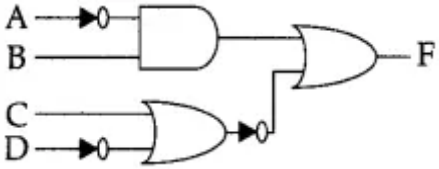

Obtain the Boolean Expression for the logic circuit shown below :

Answer:

F = $(\overline{A}.B) + \left(\overline{C + \overline{D}}\right)$

= $(\overline{A}.B) + \overline{C}.D$

Question 12:

Name the law shown below & verify it using a truth table.

A + B . C = (A + B). (A + C).

Answer:

This law is called "Distributive Law".

Prove by Truth table

ncert-solutions-class-12-computer-science-c-boolean-algebra-(181-2)

Question 13:

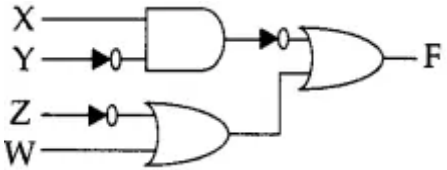

Obtain the Boolean Expression for the logic circuit shown below :

Kopykitab
Same textbooks, klick away

Answer:

F = (X.$\overline{Y}$) + ($\overline{Z}$ + W).

F = $\overline{X}$ + Y + $\overline{Z}$ + W.

Question 14:

State Demorgan's law. Verify one of them using truth table.

Answer:

There are two Demorgan's law :

(i) $\overline{A.B} = \overline{A} + \overline{B}$

(ii) $\overline{A + B} = \overline{XA} . \overline{B}$

Proof :

(i) $\overline{A.B} = \overline{A} + \overline{B}$

A	B	$\overline{A}$	$\overline{B}$	$\overline{A.B}$	$\overline{A} + \overline{B}$
0	0	1	1	1	1
0	1	1	0	1	1
1	0	0	1	1	1
1	1	0	0	0	0

Kopykitab
Same textbooks, klick away

Question 15:

Draw a logic Circuit for the boolean expression:

A . $\overline{B}$ + (C + $\overline{B}$). $\overline{A}$

Answer:

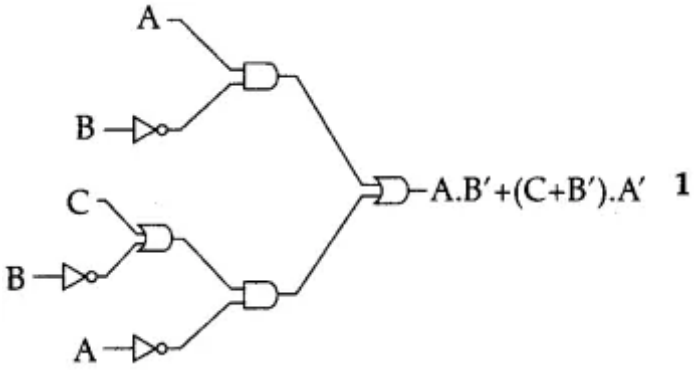

Question 16:

Obtain the Boolean Expression for the logic circuit shown below :

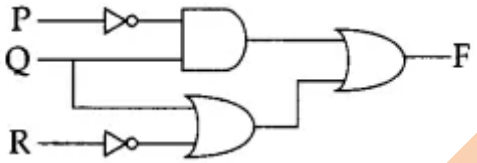

Ans.

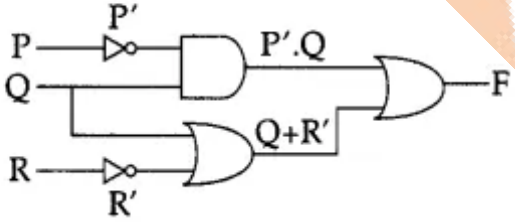

F = P′ Q + (Q + R′)

= Q. (P′ + R′)

Kopykitab
Same textbooks, klick away

Question 17:

Verify the following using Boolean Laws X + Z = X + X'. Z + Y. Z

Answer:

Taking RHS

X + X'Z + YZ

= (X + X'). (X + Z) + YZ (Distribution Law)

= 1. (X + Z) + YZ (A + A' = 1)

= X + Z + YZ

= X + Z (1 + Y)

= X + Z (1 + A = 1; 1. A = A)

= Hence verified

Question 18:

Verify the following using Boolean Laws : A + C = A + A. C + B.C

Answer:

A + C = A + A'.C + BC

Solve RHS

A + A'C + BC

(A + A). (A + C) + BC [Using distributive law]

1. (A + C) + BC

= A + C + BC

= A + C(1 + B)

= A + C.1

= A + C

= LHS (Hence, verified)

Kopykitab
Same textbooks, klick away

Question 19:

Obtain the Boolean Expression for the logic circuit shown below :

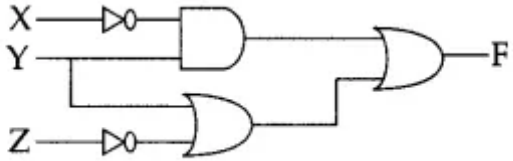

Ans.

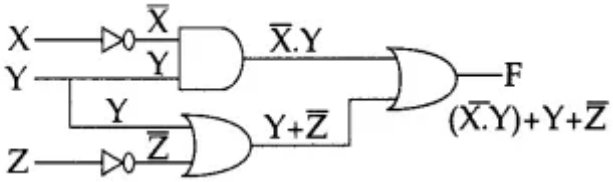

Expression at F :

$(\overline{X}\,.\,Y) + (Y + \overline{Z})$

$(\overline{X} + 1)\,Y + \overline{Z}$ [Distributive law]

$Y + \overline{Z}$ [$\therefore 1 + Z = 1$]

Question 20:

Verify the following using truth table :

(i) X . X' = 0

(ii) X + 1 = 1

Kopykitab
Same textbooks, klick away

Answer:

(i)

X	X′	Y=X.X′
0	1	0
1	0	0

(ii)

X	1	Y=X + 1
0	1	1
1	1	1

Question 21:

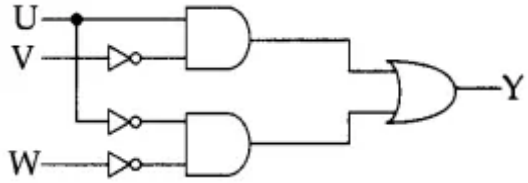

Write the equivalent boolean expression for the following logic circuit :

Answer:

Y = U $\overline{V}$ + $\overline{U}$ $\overline{W}$

Question 22:

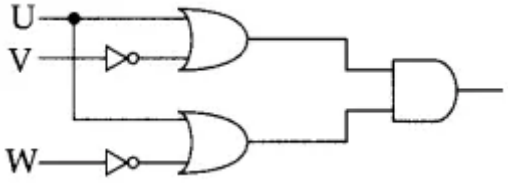

Write the equivalent boolean expression for the following logic circuit :

Kopykitab
Same textbooks, klick away

Answer:

Y = (U + $\overline{V}$). (U + $\overline{W}$)

Question 23:

Verify the following using truth table :

(i) X + 0 = X

(ii) X + X' = 1

Answer:

(i)

X	0	Y = X + 0
0	0	0
1	0	1

Hence, X + 0 = X

(ii)

X	X1	Y = X + X'
0	1	1
1	0	1

Hence, X + X' = 1

Kopykitab
Same textbooks, klick away

Question 24:

Derive a Canonical SOP expression for a Boolean function F, represented by the following truth table :

A	B	C	F(A,B,C)
0	0	0	1
0	0	1	0
0	1	0	0
0	1	1	1
1	0	0	1
1	0	1	0
1	1	0	0
1	1	1	1

Answer:

F(A, B, C) = A'B'C + A'BC + AB'C + ABC

OR

F(A,B,C) =∑(0, 3,4,7)

Question 25:

Derive a Canonical POS expression for a Boolean function F, represented by the following truth table :

ncert-solutions-class-12-computer-science-c-boolean-algebra-(182-8)

Answer:

F(RQ,R) = (P+Q+R')(P+Q,+R)(P'+Q,+R') (P'+Q'+R)

OR

F(RQ,R)=II(1,2,5,6)

Kopykitab
Same textbooks, klick away

Question 26:

Obtain a simplified form for a Boolean expression :

F(U, V, W, Z) = II (0,1,3,5, 6, 7,15)

Answer:

	w+z	w+z'	w'+z'	w'+z
u+v	0 0	0 1	0 3	2
u+v'	4	0 5	0 7	0 6
u'+v'	12	13	0 15	0 4
u'+v	8	9	11	0 0

(u + v + w).(u+z').(v'+w').(u'+w'+z)

Question 27:

Reduce the following Boolean Expression to its simplest form using K-Map :

F (X, X Z, W) = X (0,1, 6, 8, 9,10,11,12,15)

Answer:

Kopykitab
Same textbooks, klick away

	X' Y'	X' Y	X Y	X Y'
Z' W'	1		1	1
Z' W	1			1
Z W				1
Z W'		1		1

Kopykitab
Same textbooks, klick away

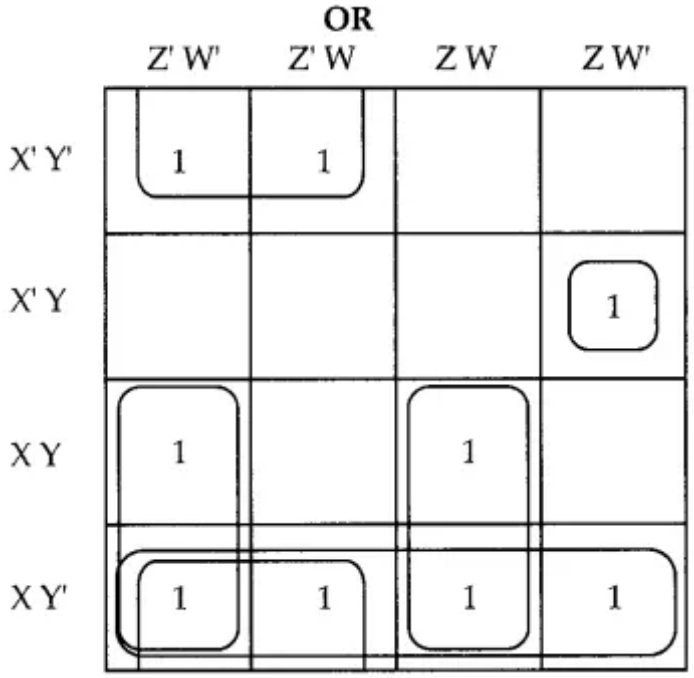

Simplified Expression : XY + Y'Z' + XZ'W' + XZW + X'YZW'

Question 28:

Reduce the following Boolean Expression to its simplest form using K-Map :

F(X, Y, Z, W) = X (0,1,4, 5,6, 7,8, 9,11,15)

Answer:

Kopykitab
Same textbooks, klick away

	X' Y'	X' Y	X Y	X Y'
Z' W'	1	1		1
Z' W	1	1		1
Z W		1	1	1
Z W'		1		

Kopykitab
Same textbooks, klick away

	Z' W'	OR Z' W	Z W	Z W'
X' Y'	1	1		
X' Y	1	1	1	1
X Y			1	
X Y'	1	1	1	

Simplified Expression : Y'Z' + XY + XZW

Question 29:

Verify the following using Boolean Laws.

X + Y' = X. Y + X. Y + X'. Y

Answer:

L. H. S.

= X + Y'

= X. (Y+Y') + (X + X'). Y'

= X. Y + X. Y' + X. Y' + X'. Y'

= X. Y + X. Y' + X'. Y'

= R. H. S

Kopykitab
Same textbooks, klick away

OR

= X. Y + X. Y' + X'. Y'

= X. (Y + Y') + X'. Y'

= X. 1 + X'. Y'

= X + X'. Y'

= X + Y

= L. H. S

Question 30:

State Distributive law and verify it using truth table.

Answer:

Distributive law : This law states that

(i) x(y + z) = xy + x.z.

Kopykitab
Same textbooks, klick away

(ii) x + yz = (x + y)(x + z)

New let us prove using truth table.

(i)

x	y	z	$y + z$	$x(y + z)$	xy	$x.z$	$x.y + x.z$
0	0	0	0	0	0	0	0
0	0	1	1	0	0	0	0
0	1	0	1	0	0	0	0
0	1	1	1	0	0	0	0
1	0	0	0	0	0	0	0
1	0	1	1	1	0	1	1
1	1	0	1	1	1	0	1
1	1	1	1	1	1	1	1

Hence x(y + z) = x.y + x.z

(ii)

x	y	z	$y.z$	$x+y.z$	$x+y$	x+z	$(x+y)\ (x+z)$
0	0	0	0	0	0	0	0
0	0	1	0	0	0	1	0
0	1	0	0	1	1	0	0
0	1	1	1	1	1	1	1
1	0	0	0	1	1	1	1
1	0	1	0	1	1	1	1
1	1	0	0	1	1	1	1
1	1	1	1	1	1	1	1

Hence x + y.z = (x + y).(x + z) **[2]**

Kopykitab
Same textbooks, klick away

Question 31:

Reduce the following Boolean Expression using KMap :

F(A, B, C, D) = ∑{0,1,3, 5, 6, 7,9,11,13,14,15}

Answer:

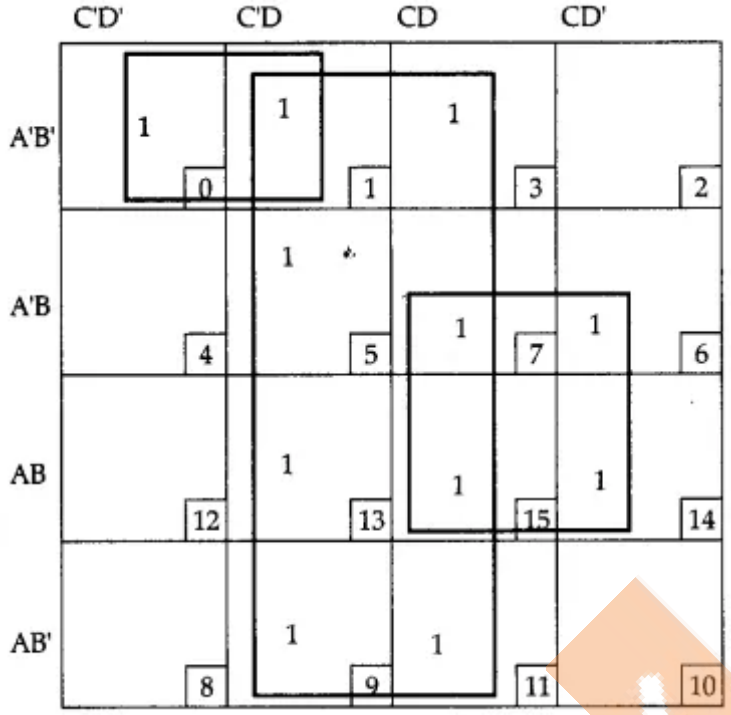

A'B'C'+D+BC

Kopykitab
Same textbooks, klick away

TOPIC-2

Karnaugh Map Minimization and Applications of Boolean Algebra

Very Short Answer Type Questions [1 mark each]

Question 1:

Write Product of Sum expression of the function F (a, b, c, d) from the given truth table

a	b	c	d	f
0	0	0	0	0
0	0	0	1	0
0	0	1	0	1
0	0	1	1	1
0	1	0	0	0
0	1	0	1	1
0	1	1	0	1
0	1	1	1	0
1	0	0	0	0
1	0	0	1	0
1	0	1	0	1
1	0	1	1	1
1	1	0	0	0
1	1	0	1	0
1	1	1	0	0
1	1	1	1	1

Answer:

F (a, b, c, d) =

(a + b + c + d).(a + b + c + d'). (a + b' + c + d) . (a + b' + c' + d'). (a' + b + c + d).

(a' + b + c + d'). (a' + b' + c + d). (a' + b' + c + d') . (a' + b' + c' + d)

Question 2:

Convert the following boolean expression inti! its equivalent Canonical Sum of Products form (SOP) :

(U + V + W) (U + V + W') (U' + V + W) (U' + V' + W')

Kopykitab
Same textbooks, klick away

Answer:

π (0,1, 4, 7)

∑(2, 3, 5, 6)

010 011 101 110

= U'VW' + U'VW + UV'W + UVW'

Question 3:

Write the Sum of Product form of the function F(R Q, R) for the following truth table representation of F :

P	Q	R	F
0	0	0	1
0	0	1	0
0	1	0	0
0	1	1	1
1	0	0	0
1	0	1	0
1	1	0	1
1	1	1	1

[Delhi, 2014]

Ans. $\overline{P}\,\overline{Q}\,\overline{R} + \overline{P}QR + PQ\overline{R} + PQR.$ **[1]**

Kopykitab
Same textbooks, klick away

Question 4:

Write the Product of Sum form of the function F(X, Y, Z) for the following truth table representation of F :

X	Y	Z	F
0	0	0	1
0	0	1	0
0	1	0	0
0	1	1	1
1	0	0	0
1	0	1	0
1	1	0	1
1	1	1	1

[O.D, 2014]

Ans. $(X+Y+\overline{Z}).(X+\overline{Y}+Z).(\overline{X}+Y+Z).(\overline{X}+Y+\overline{Z})$.

Question 5:

Write the Product of Sum form of the function G(U, V W) for the following truth table representation of G :

Kopykitab
Same textbooks, Klick away

U	V	W	G(U, V, W)
0	0	0	0
0	0	1	1
0	1	0	0
0	1	1	1
1	0	0	1
1	0	1	0
1	1	0	1
1	1	1	0

[CBSE Comptt., 2013]

Ans. $(U + V + W) \cdot (U + \overline{V} + W) \cdot (\overline{U} + V + \overline{W}) \cdot (\overline{U} + \overline{V} + \overline{W})$. **[1]**

Question 6:

Write the Product of Sum form of function G(U, V, W) for the following truth table representation of G :

Kopykitab
Same textbooks, klick away

Maxterm

U	V	W	G
0	0	0	1
0	0	1	0
0	1	0	1
0	1	1	0
1	0	0	1
1	0	1	0
1	1	0	0
1	1	1	1

Kopykitab
Same textbooks, klick away

Ans.

U	V	W	G	POS
0	0	0	1	
0	0	1	0	$U + V + \overline{W}$
0	1	0	1	
0	1	1	0	$U + \overline{V} + \overline{W}$
1	0	0	1	
1	0	1	0	$U + V + \overline{W}$
1	1	0	0	$U + V + \overline{W}$
1	1	1	1	

$POS = (U + V + \overline{W}).(U + \overline{V} + \overline{W}).(\overline{U} + V + \overline{W}).$
$(\overline{U} + \overline{V} + W)$ **[1]**

Question 7:

Write the Sum of Product form of the function F(A, B, C) for the following truth table reprsentation of

Kopykitab
Same textbooks, klick away

Minterm

A	B	C	F
0	0	0	0
0	0	1	0
0	1	0	1
0	1	1	1
1	0	0	1
1	0	1	0
1	1	0	0
1	1	1	1

Ans.

A	B	C	F	SOP
0	0	0	0	
0	0	1	0	
0	1	0	1	A'BC'
0	1	1	1	A'BC
1	0	0	1	AB'C'
1	0	1	0	
1	1	0	0	
1	1	1	1	ABC

SOP = A'BC' + A'BC + AB'C' + ABC

Kopykitab
Same textbooks, klick away

Question 8:

Write the SOP form of a boolean function F, which is represented in a truth table as follows:

X	Y	Z	F
0	0	0	1
0	0	1	0
0	1	0	1
0	1	1	0
1	0	0	1
1	0	1	0
1	1	0	0
1	1	1	1

Answer:

F(X, Y, Z) = X'.Y'. Z' + X'. Y. Z' + X. Y'. Z'+ X.Y.Z

Question 9:

Write the POS form of boolean function G, which is represented in a truth table as follows :

A	B	C	G
0	0	0	0
0	0	1	1
0	1	0	1
0	1	1	0
1	0	0	0
1	0	1	0
1	1	0	1
1	1	1	1

Answer:

G (A, B, C) = (A + B + C). (A + B' + C'). (A' + B + C). (A' + B + C')

Kopykitab
Same textbooks, klick away

Short Answer Type Questions-II

Question 1:

Obtain the minimal SOP form for the following Boolean expression using K-Map.

F(A,B,C,D) = ∑ (0,2,3,5,7,8,10,1143,15)

Answer:

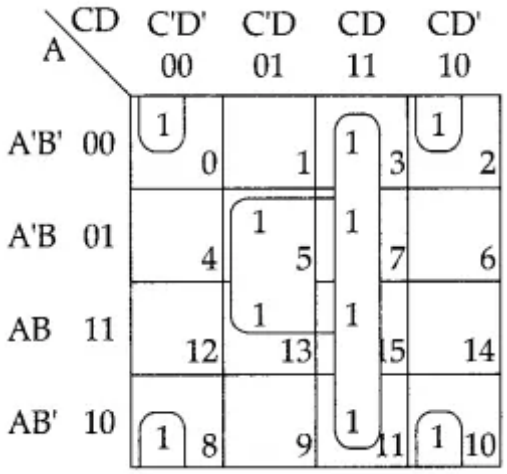

Quad 1 = m0 + m2 + m8 + m10 = B'D'

Quad 2 = m3 + m7 + m15 + m11 = CD

Quad 3 = m5 + m7 + m15 + m13 = BD

Minimal SOP = B'D' + CD + BD

Question 2:

Reduce the following Boolean expression using K-Map :

F(A,B,C,D) = 7r (0,1,2,4,5,6,8,10)

Answer:

Kopykitab
Same textbooks, klick away

	C+D	C+D	C'+D'	C'+D
A+B	0	0		0
A+B'	0	0		0
A'+B'				
A+B	0			0

F(A, B, C, D) = π(0,1,2,4, 5, 6,8,10) F = (A + C).(A + D).(B + D)

Question 3:

Reduce the following using K-Map :

F (A, B,C,D) = ∑(1,3,4,5,6,7,12,13)

Answer:

$\bar{A}B + \bar{A}D + B\bar{C}$.

AB \ CD	$\bar{C}\bar{D}$	$\bar{C}D$	CD	$C\bar{D}$
$\bar{A}\bar{B}$	0	1 1	1 3	2
$\bar{A}B$	1 4	1 5	7	1 6
1 AB	1 12	1 13	15	14
$A\bar{B}$	8	9	11	10

Kopykitab
Same textbooks, klick away

Question 4:

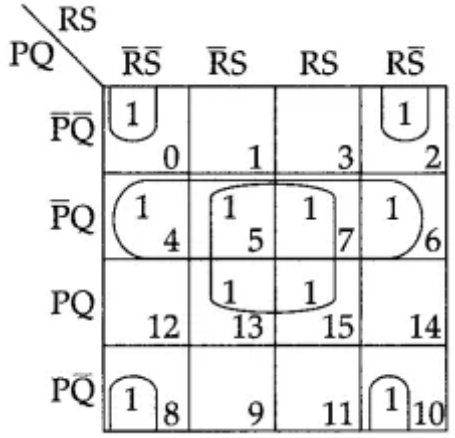

Reduce the following boolean expression using K-map.

F(EQ,R,S) = 2(0,2,4,5,6,7,8,10,13,15).

Answer:

$\overline{P}$ Q + $\overline{Q}\overline{S}$ + QS.

Question 5:

Reduce the following Boolean Expression using K-Map :

F(P, Q, R, S) = ∑(1,2, 3,4,5, 6, 7, 8,10)

Answer:

Kopykitab
Same textbooks, klick away

	R'S'	R'S	RS	RS'
P'Q'	0 (0)	1 (1)	1 (3)	1 (2)
P'Q	1 (4)	1 (5)	1 (7)	1 (6)
PQ	0 (12)	0 (13)	0 (15)	0 (14)
PQ'	1 (8)	0 (9)	0 (11)	1 (10)

F(P, Q, R, S) = P'Q + P'S + P'R'S' + PQ'S'

Question 6:

Reduce the following Boolean Expression using K-Map :

F (A, B, C, D) = ∑(2, 3,4,5, 6, 7,8,10,11)

Kopykitab
Same textbooks, klick away

	A'B'	A'B	AB	AB'
C'D'		1		1
C'D		1		
CD	1	1		1
CD'	1	1		1

Or

	C'D'	C'D	CD	CD'
A'B'			1	1
A'B	1	1	1	1
AB				
AB'	1		1	1

F (A, B, C, D) = A'B + A'C + B'C + ABD'

Kopykitab
Same textbooks, klick away

Long Answer Type Questions [4 marks each]

Question 1:

Verify the following using Boolean Laws :

[Delhi, 2016]

A ' + B' . C=A' . B ' . C ' + A' . B . C ' + A' .B.C + A' .B' .C+ A.B' .C

Answer:

A'+ B'C = A'B'C' + A,BCI + A'BC' + A'BC + A'B'C + ABC

=A'C'(B'+B)+A'C (Grouping)

(B+B')+AB'C

=> A'C'+ A'C + AB'C

(x+x'y=x+y)

=> A' (C+C') +AB' C

=> A'+AB'C

(x+x'=1)

=> A'+B'C

X=A' y=B'C

= LHS

Hence Proved.

Question 2:

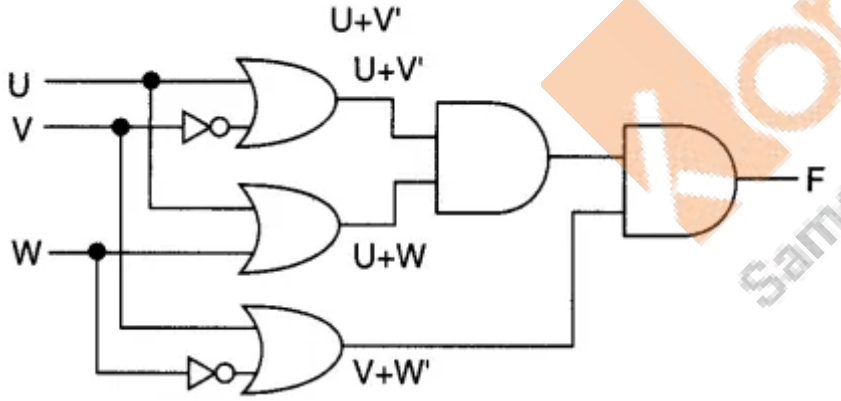

Write the Boolean Expression for the result of the Logic Circuit as shown below :

Answer:

F = (u+v').(u+w).(v+w')

Question 3:

Derive a Canonical POS expression for a Boolen function F, represented by the following truth table :

P	Q	R	F(P,Q,R)
0	0	0	0
0	0	1	1
0	1	0	1
0	1	1	0
1	0	0	0
1	0	1	0
1	1	0	1
1	1	1	1

Answer:

F = ∑(0, 3,4,5)

= (P + Q + R) (P + Q' + R') (P' + Q + R) (P' + Q + R')

Question 4:

Reduce the following Boolean Expression to its simplest form using K-Map :

F (X, Y, Z, W)

∑(2,6,7,8,9,10,11,13,14,15)

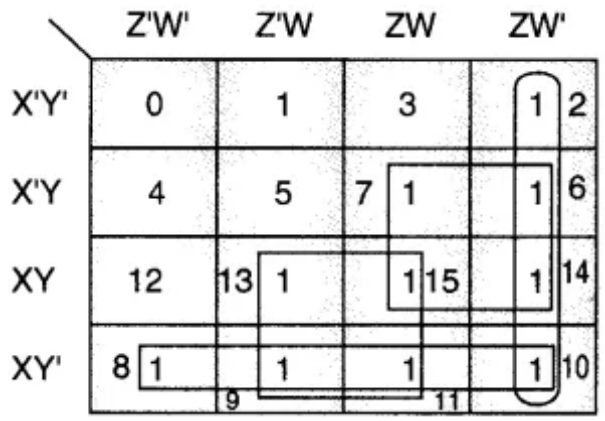

Answer:

∑(2,6,7,8,9,10,11,13,14,15)

Kopykitab
Same textbooks, klick away

F = XY' + ZW'+ XW + YZ

Question 5:

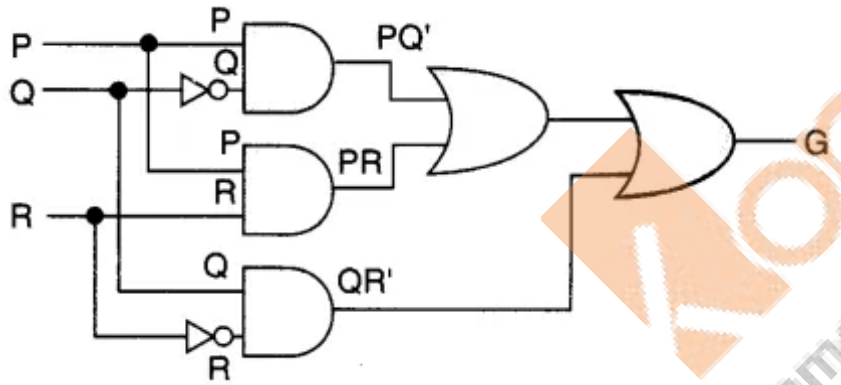

Write the Boolean Expression for the result of the Logic Circuit as shown below :

Answer:

G = PQ' + PR + QR'

Question 6:

Derive a Canonical SOP expression for a Boolean function G, represented by the following truth table :

A	B	C	G(A,B,C)
0	0	0	1
0	0	1	0
0	1	0	1
0	1	1	0
1	0	0	0
1	0	1	0
1	1	0	1
1	1	1	1

Answer:

G = ∑{(0,2,6,7)

= A'B'C' + A'BC' + ABC' + ABC

Question 7:

Verify the following using Boolean Laws :

X'+ Y'Z = X' .Y' .Z'+X' .Y.Z'+X' .Y.Z+X' .Y' .Z + X.Y'.Z.

Answer:

X '+Y' Z=X ' Y ' Z ' +X ' YZ ' +X ' YZ+X ' Y ' Z+XY ' Z

Taking RHS

Grouping terms

=> x'Z' (Y'+Y)+X' Z(Y+Y')+XY'Z

=> X'Z'+X'Z+XY'Z

(Y+Y'=1)

=> X'(Z'+Z)+XY'Z

(Grouping)

Kopykitab
Same textbooks, klick away

=> X'+XY'Z (Z+Z'=I)

=> X'+Y'Z (Substitute X=X' Y=Y'Z X+X' Y = X+Y)

= LHS

Question 8:

Reduce the following Boolean Expression to its simplest form using K-Map :

F(P,Q,R,S) = ∑(0,4,5,8,9,10,11,12,13,15)

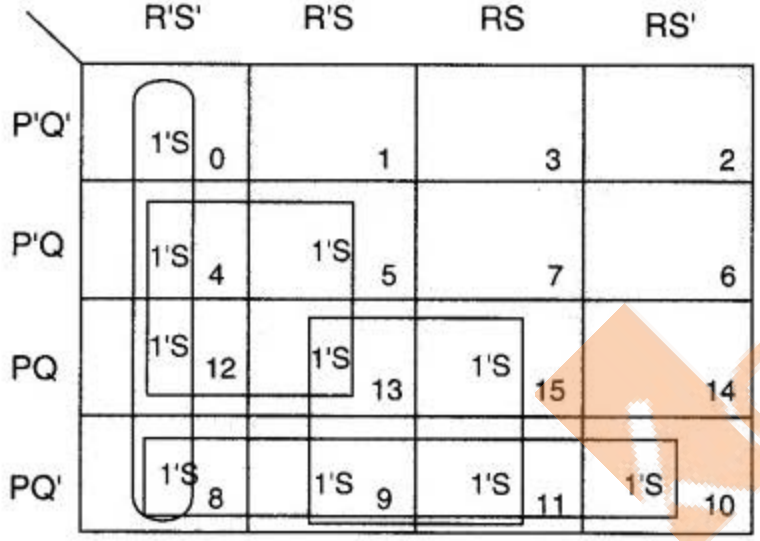

Answer:

F(P,Q,R,S) = ∑(0,4,5,8,9,10,11,12,13,15)

F = R' S ' + PQ ' + QR' + PS

Kopykitab
Same textbooks, klick away